Reading Pictographs Name:

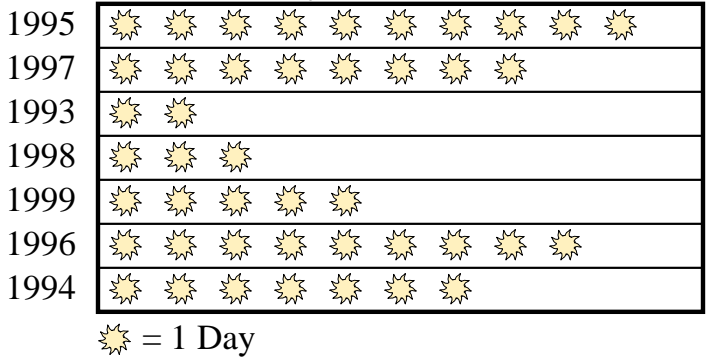

A weatherman was recording the number of days where the temperature was over 90°. He recorded the information in the pictograph below.

Days over 90°(f)

1) Which year had exactly 3 days over 90°?

2) Which year had more days over 90°, 1995 or 1997?

3) Which year had the fewest days where the temperature was over 90°?

4) Which year had the most days where the temperature was over 90°?

5) How many days was the temperature over 90° in 1993?

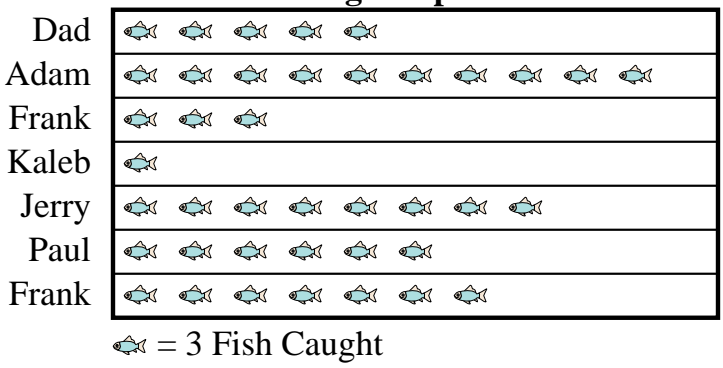

Adam's father took Adam and 5 friends on a fishing trip. They recorded the number of fish they caught using the pictograph below.

Fishing Trip Results

6) Who caught exactly 3 fish?

7) Who caught the fewest fish?

8) Who caught more fish, Dad or Adam?

9) How many fish did Frank catch?

10) Who caught the most fish?

Answers

1. _____
2. _____
3. _____
4. _____
5. _____
6. _____
7. _____
8. _____
9. _____
10. _____

Reading Pictographs

Name: **Answer Key**

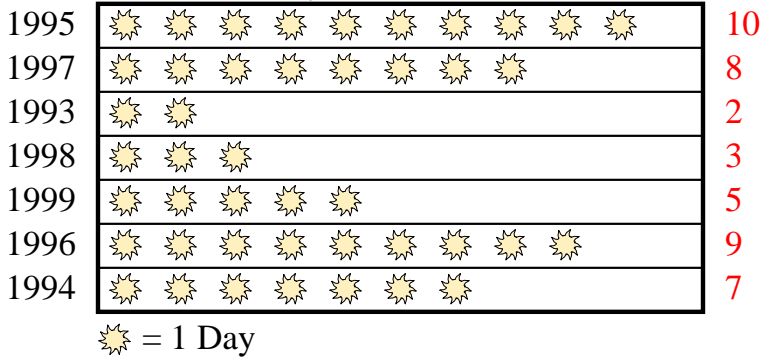

A weatherman was recording the number of days where the temperature was over 90°. He recorded the information in the pictograph below.

Days over 90°(f)

1) Which year had exactly 3 days over 90°?

2) Which year had more days over 90°, 1995 or 1997?

3) Which year had the fewest days where the temperature was over 90°?

4) Which year had the most days where the temperature was over 90°?

5) How many days was the temperature over 90° in 1993?

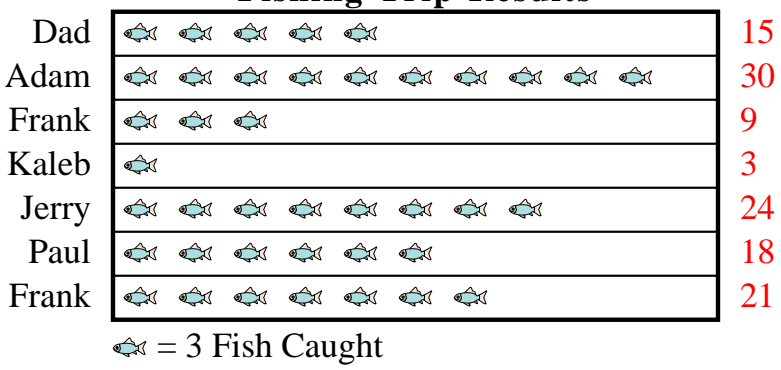

Adam's father took Adam and 5 friends on a fishing trip. They recorded the number of fish they caught using the pictograph below.

Fishing Trip Results

6) Who caught exactly 3 fish?

7) Who caught the fewest fish?

8) Who caught more fish, Dad or Adam?

9) How many fish did Frank catch?

10) Who caught the most fish?

Answers

1. **1998**
2. **1995**
3. **1993**
4. **1995**
5. **2**
6. **Kaleb**
7. **Kaleb**
8. **Adam**
9. **21**
10. **Adam**