Reading a Bar Graph

Name:

Solve each problem.

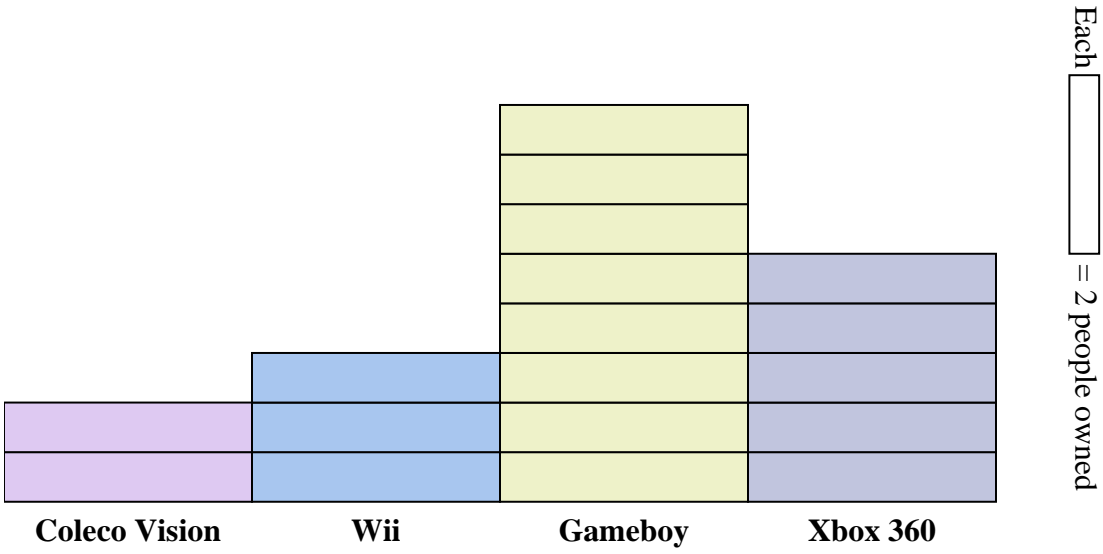

1) How many more people owned a Gameboy than owned a Xbox 360?

2) Which console did the largest number of people own?

3) Which console did the fewest number of people own?

4) How many consoles total did the people own?

5) Did fewer people own a Wiis or a Gameboys?

6) Did more people own a Xbox 360s or a Wiis?

7) Which console did exactly 6 people own?

8) How many people owned a Gameboy?

9) What is the combined number of Gameboys and Coleco Visions owned?

10) What is the difference in the number of people who owned a Coleco Vision and the number who owned a Wii?

Answers

1. _____
2. _____
3. _____
4. _____
5. _____
6. _____
7. _____
8. _____
9. _____
10. _____

1-10	90	80	70	60	50	40	30	20	10	0

Reading a Bar Graph

Name: **Answer Key**

Solve each problem.

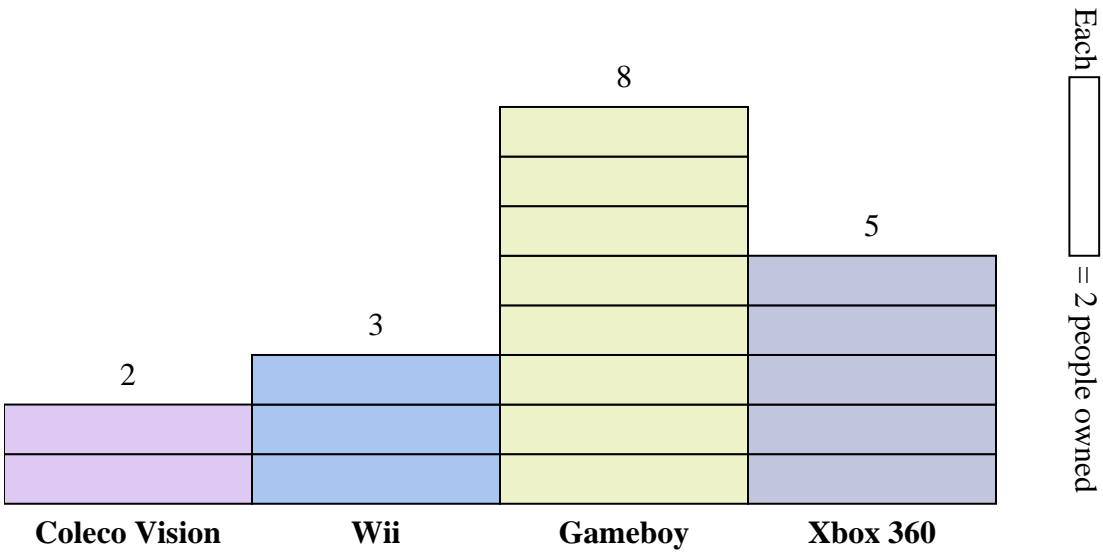

1) How many more people owned a Gameboy than owned a Xbox 360?

2) Which console did the largest number of people own?

3) Which console did the fewest number of people own?

4) How many consoles total did the people own?

5) Did fewer people own a Wiis or a Gameboys?

6) Did more people own a Xbox 360s or a Wiis?

7) Which console did exactly 6 people own?

8) How many people owned a Gameboy?

9) What is the combined number of Gameboys and Coleco Visions owned?

10) What is the difference in the number of people who owned a Coleco Vision and the number who owned a Wii?

Answers

1. **6**
2. **Gameboy**
3. **Coleco Vision**
4. **36**
5. **Wii**
6. **Xbox 360**
7. **Wii**
8. **16**
9. **20**
10. **2**

1-10	90	80	70	60	50	40	30	20	10	0