Determining Decimal Value with Blocks

Name:

Use the block on the left to find the value of the set of blocks on the right.

1) 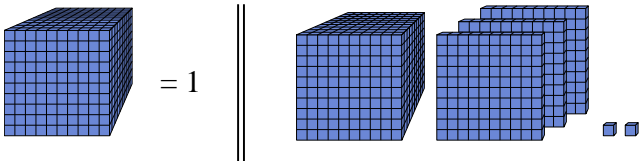

2) 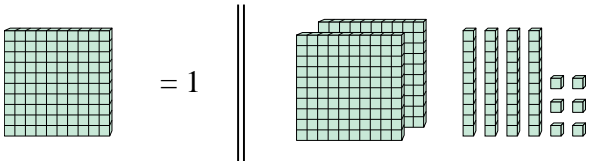

3) 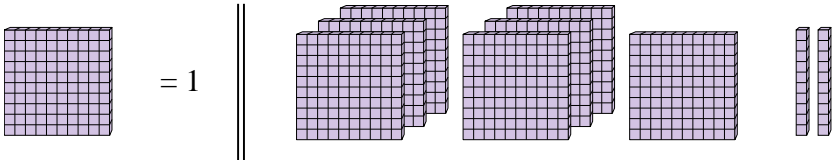

4) 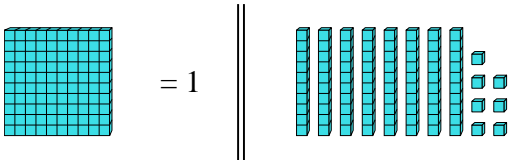

5) 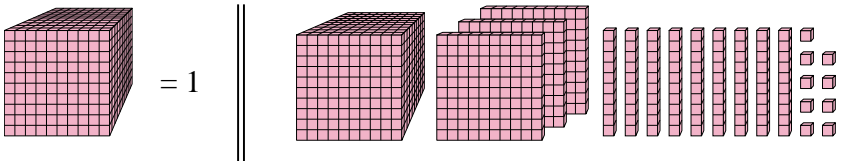

6) 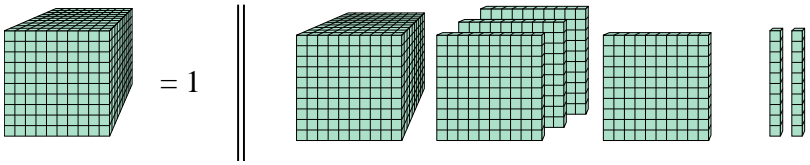

7) 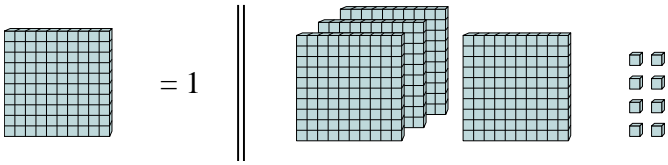

8) 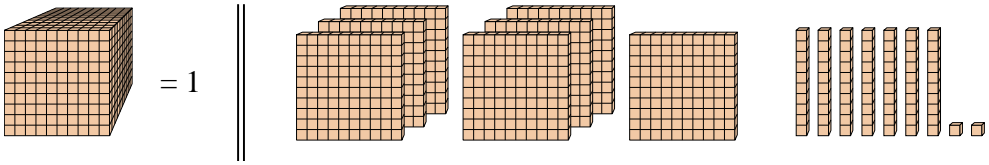

9) 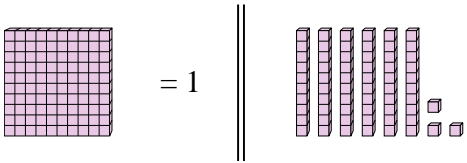

10) 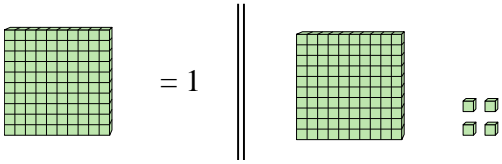

Answers

1. _____
2. _____
3. _____
4. _____
5. _____
6. _____
7. _____
8. _____
9. _____
10. _____

1-10	90	80	70	60	50	40	30	20	10	0

Determining Decimal Value with Blocks Name: **Answer Key**

Use the block on the left to find the value of the set of blocks on the right.

1) 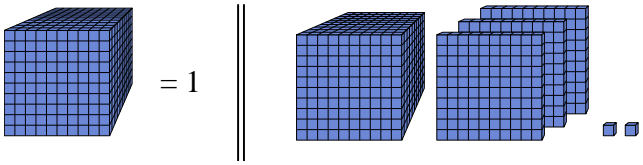

2) 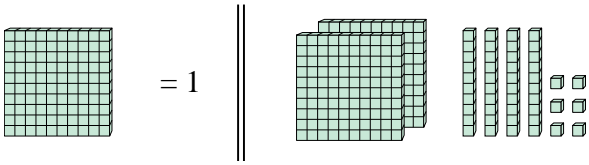

3) 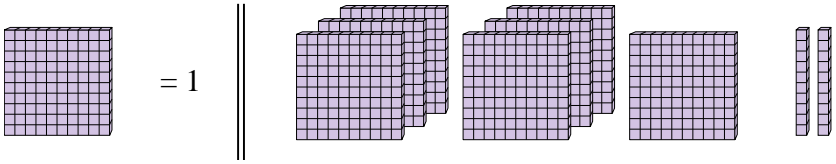

4) 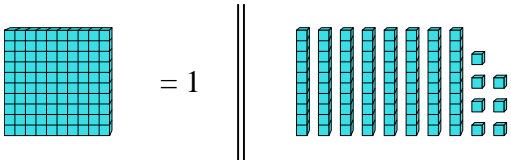

5) 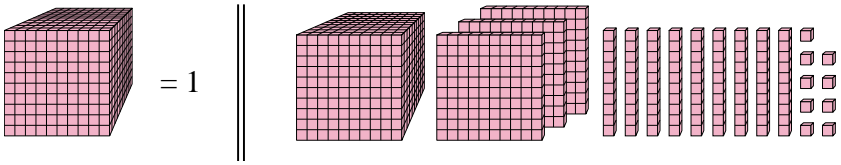

6) 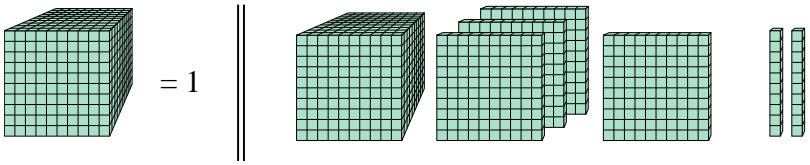

7) 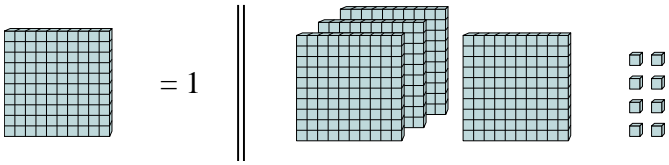

8) 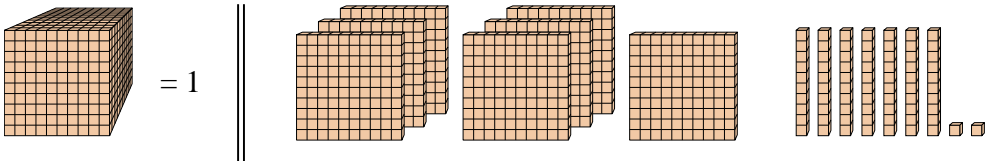

9) 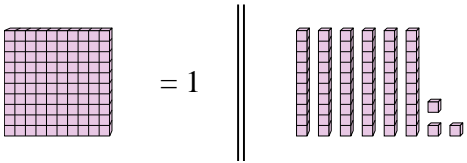

10) 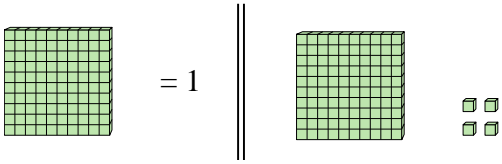

Answers

1. **1.302**
2. **2.46**
3. **7.2**
4. **0.87**
5. **1.399**
6. **1.42**
7. **4.08**
8. **0.772**
9. **0.63**
10. **1.04**

1-10	90	80	70	60	50	40	30	20	10	0