Subtracting Decimals with a Number Line Name:

Use the number line to solve each problem.

1)

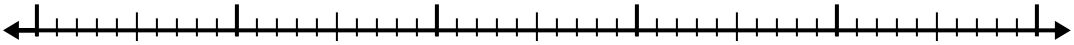

6.2 - 3.6 =

2)

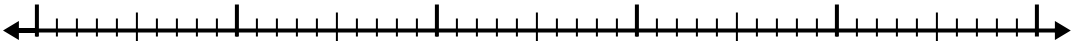

5.2 - 2.2 =

3)

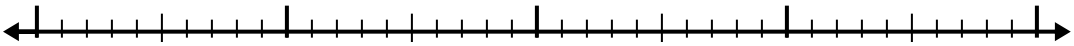

3.3 - 2.2 =

4)

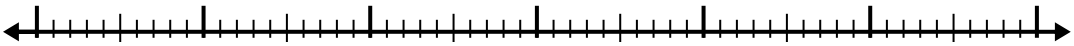

7.6 - 3.9 =

5)

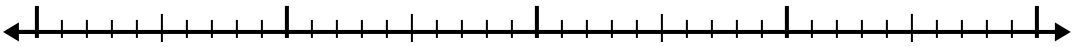

10.4 - 2.2 =

6)

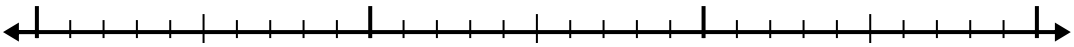

7.2 - 1.8 =

7)

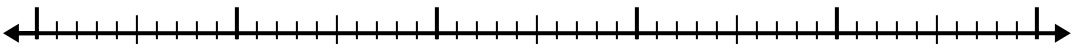

5.8 - 3.6 =

8)

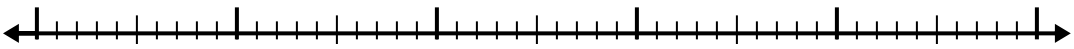

8.2 - 2.8 =

9)

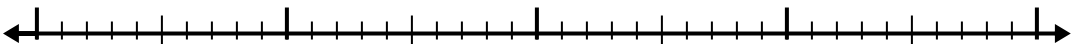

5.7 - 2.2 =

10)

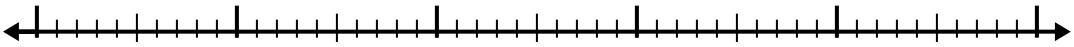

4.1 - 2.2 =

Answers

1. _____
2. _____
3. _____
4. _____
5. _____
6. _____
7. _____
8. _____
9. _____
10. _____

1-10	90	80	70	60	50	40	30	20	10	0

Subtracting Decimals with a Number Line Name: **Answer Key**

Use the number line to solve each problem.

1)

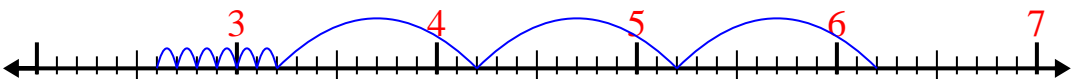

6.2 - 3.6 =

2)

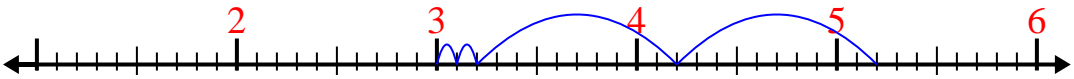

5.2 - 2.2 =

3)

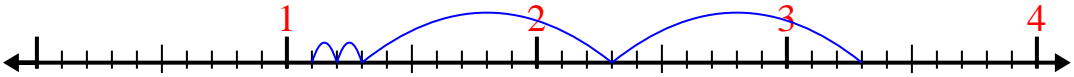

3.3 - 2.2 =

4)

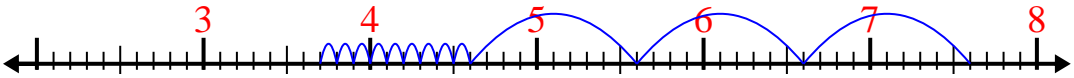

7.6 - 3.9 =

5)

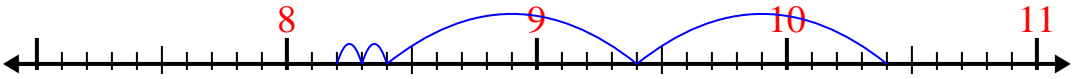

10.4 - 2.2 =

6)

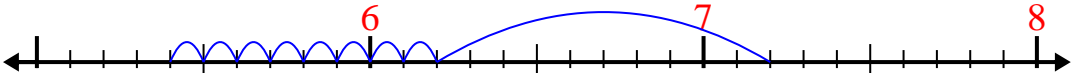

7.2 - 1.8 =

7)

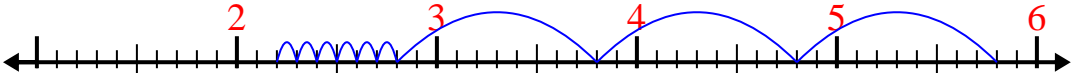

5.8 - 3.6 =

8)

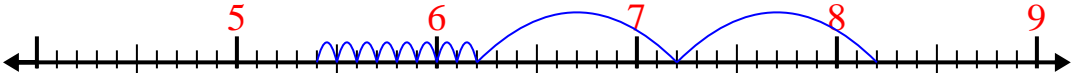

8.2 - 2.8 =

9)

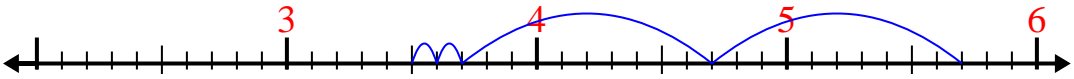

5.7 - 2.2 =

10)

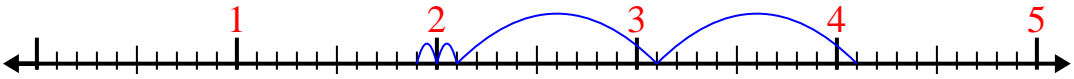

4.1 - 2.2 =

Answers

1. **2.6**
2. **3**
3. **1.1**
4. **3.7**
5. **8.2**
6. **5.4**
7. **2.2**
8. **5.4**
9. **3.5**
10. **1.9**

1-10	90	80	70	60	50	40	30	20	10	0