Matching Addition

Name:

Express the visual problem as an equation with answer.

1) 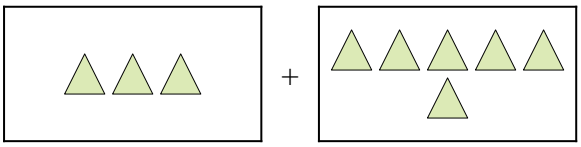

2) 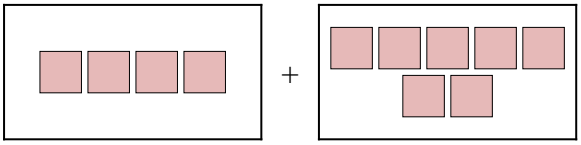

3) 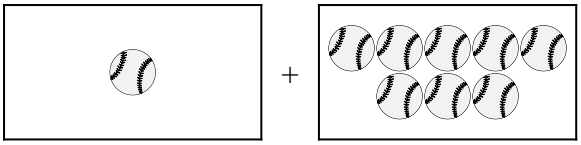

4) 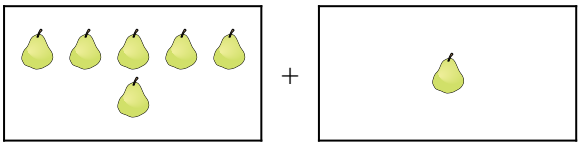

5) 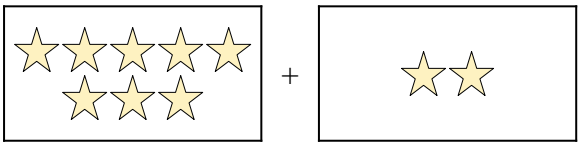

6) 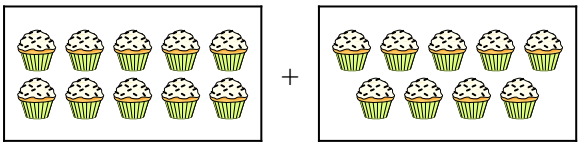

7) 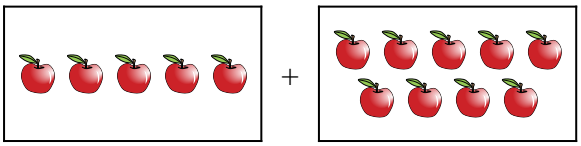

8) 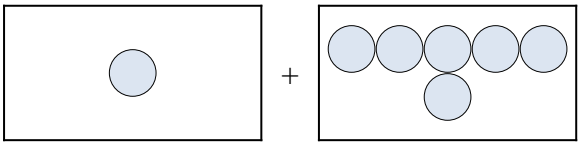

9) 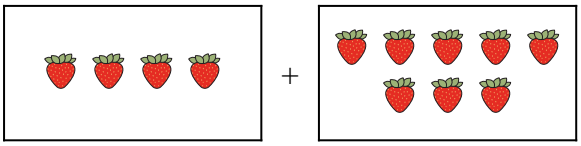

10) 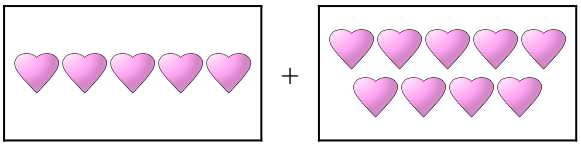

Answers

1. _____
2. _____
3. _____
4. _____
5. _____
6. _____
7. _____
8. _____
9. _____
10. _____

1-10	90	80	70	60	50	40	30	20	10	0

Matching Addition

Name: **Answer Key**

Express the visual problem as an equation with answer.

1) 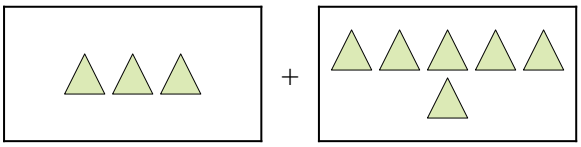

2) 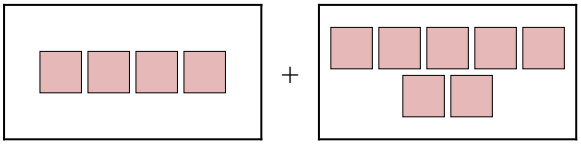

3) 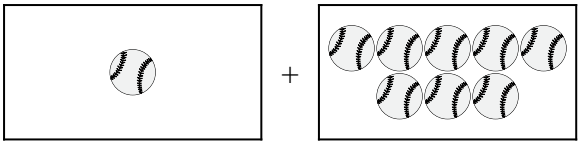

4) 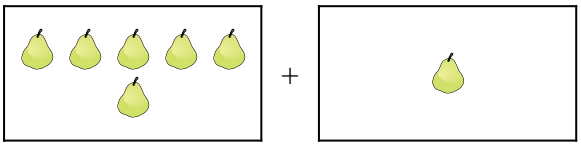

5) 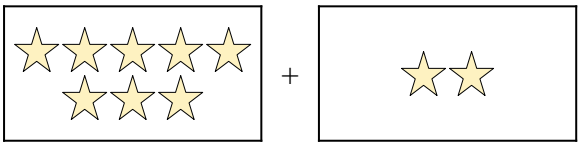

6) 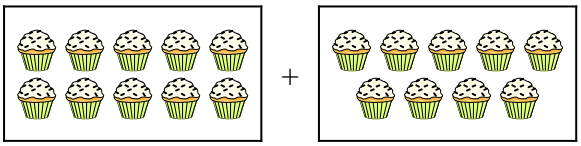

7) 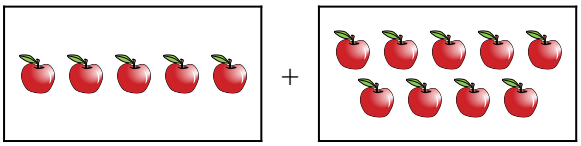

8) 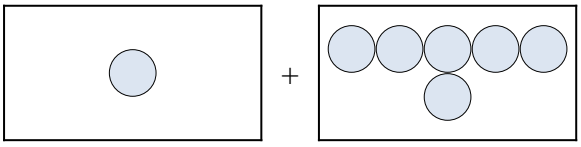

9) 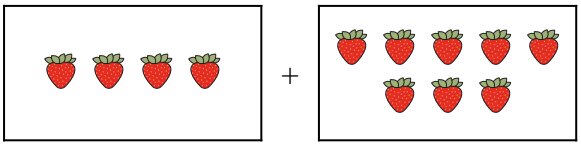

10) 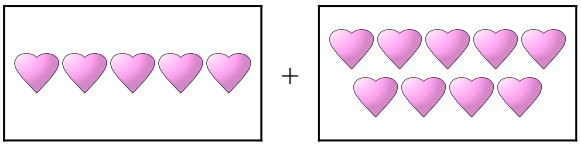

Answers

1. **3 + 6 = 9**
2. **4 + 7 = 11**
3. **1 + 8 = 9**
4. **6 + 1 = 7**
5. **8 + 2 = 10**
6. **10 + 9 = 19**
7. **5 + 9 = 14**
8. **1 + 6 = 7**
9. **4 + 8 = 12**
10. **5 + 9 = 14**

1-10	90	80	70	60	50	40	30	20	10	0

Matching Addition

Name:

Express the visual problem as an equation with answer.

1) 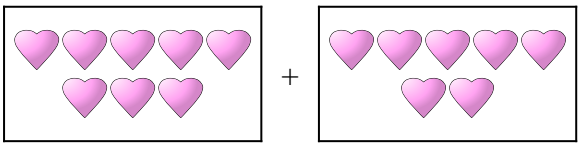

2) 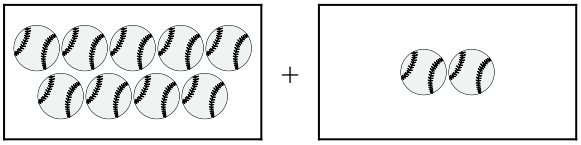

3) 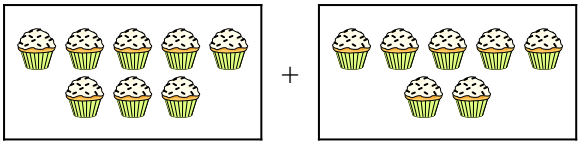

4) 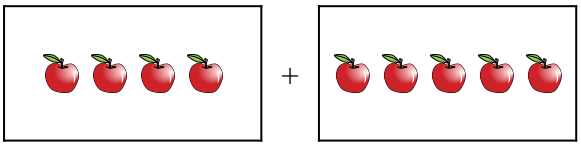

5) 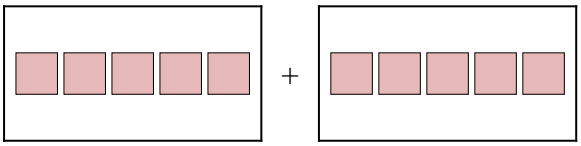

6) 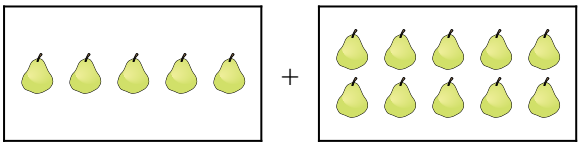

7) 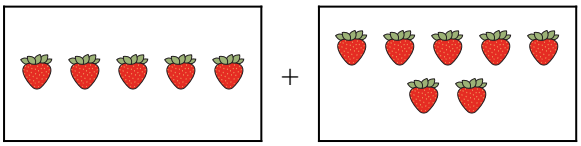

8) 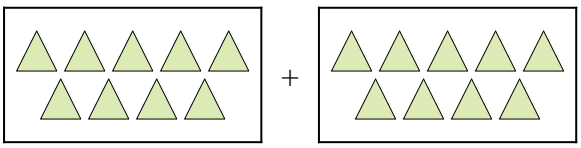

9) 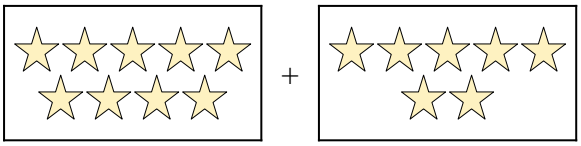

10) 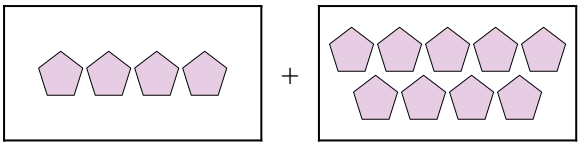

Answers

1. _____
2. _____
3. _____
4. _____
5. _____
6. _____
7. _____
8. _____
9. _____
10. _____

1-10	90	80	70	60	50	40	30	20	10	0

Matching Addition

Name: **Answer Key**

Express the visual problem as an equation with answer.

1) 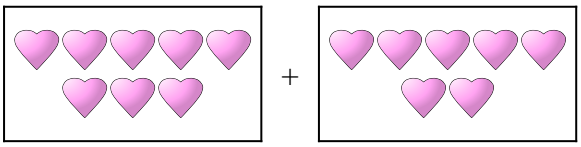

2) 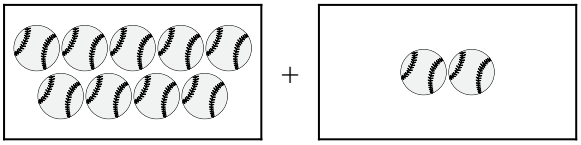

3) 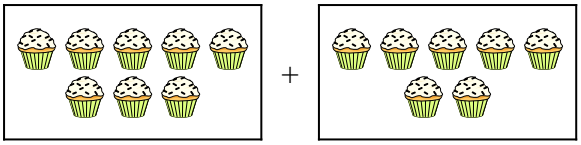

4) 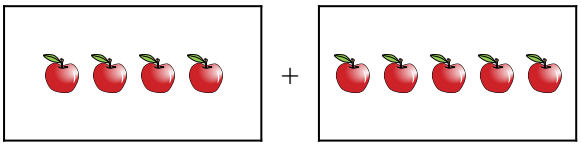

5) 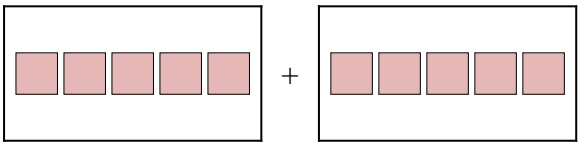

6) 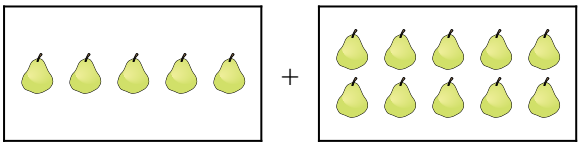

7) 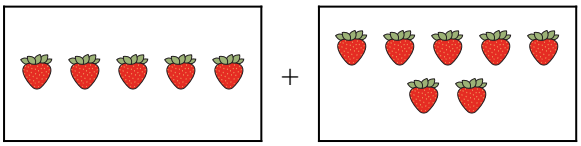

8) 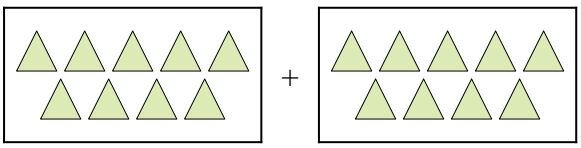

9) 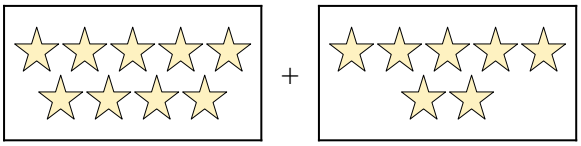

10) 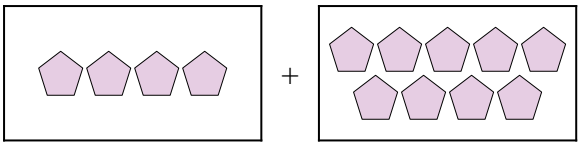

Answers

1. 8 + 7 = 15
2. 9 + 2 = 11
3. 8 + 7 = 15
4. 4 + 5 = 9
5. 5 + 5 = 10
6. 5 + 10 = 15
7. 5 + 7 = 12
8. 9 + 9 = 18
9. 9 + 7 = 16
10. 4 + 9 = 13

1-10	90	80	70	60	50	40	30	20	10	0

Matching Addition

Name:

Express the visual problem as an equation with answer.

1) 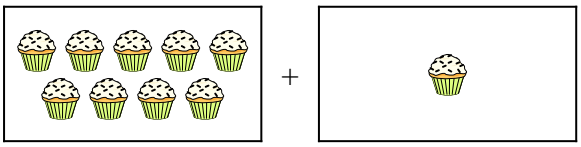

2) 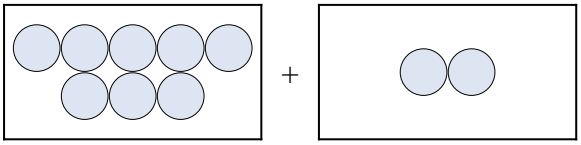

3) 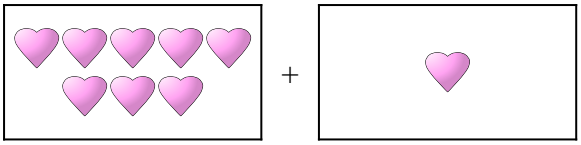

4) 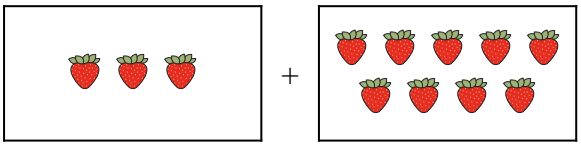

5) 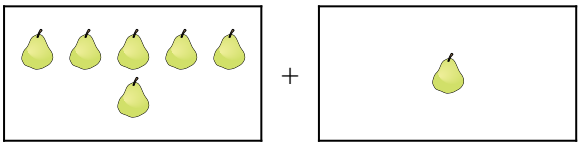

6) 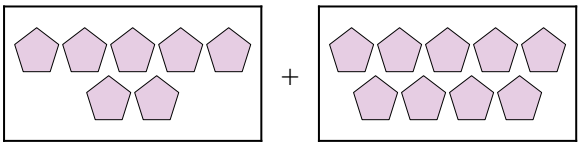

7) 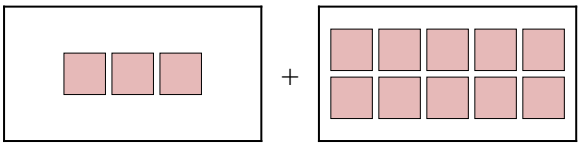

8) 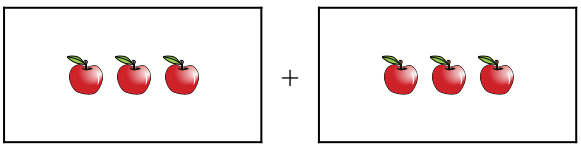

9) 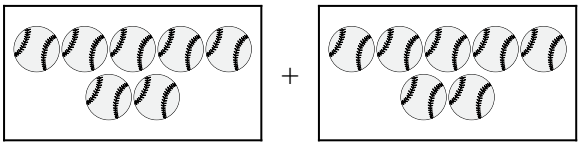

10) 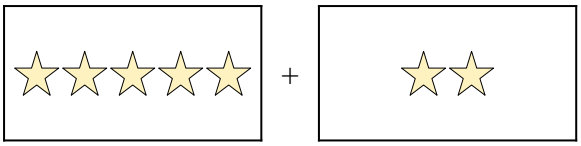

Answers

1. _____
2. _____
3. _____
4. _____
5. _____
6. _____
7. _____
8. _____
9. _____
10. _____

1-10	90	80	70	60	50	40	30	20	10	0

Matching Addition

Name: **Answer Key**

Express the visual problem as an equation with answer.

1) 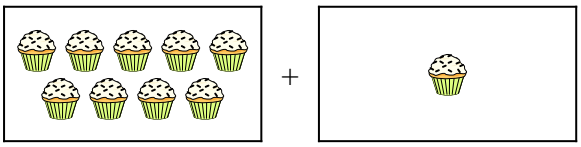

2) 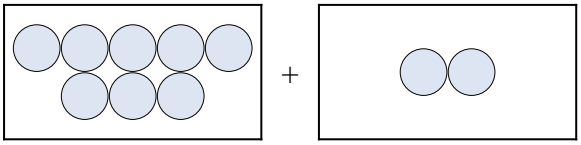

3) 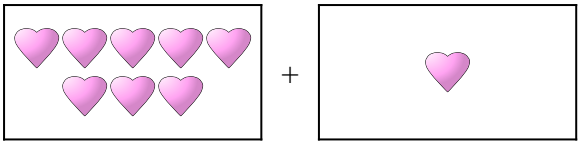

4) 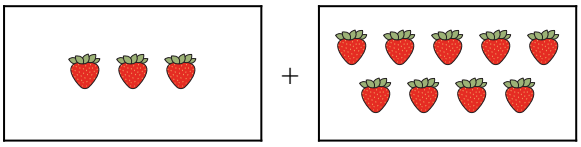

5) 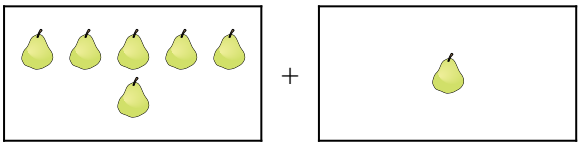

6) 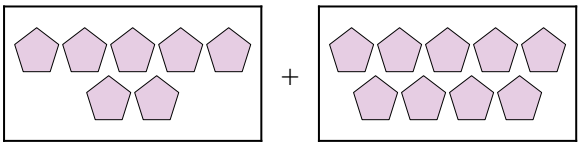

7) 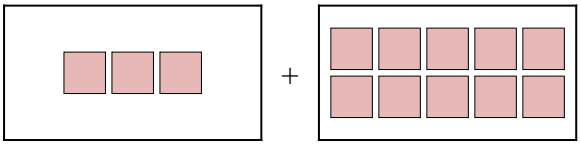

8) 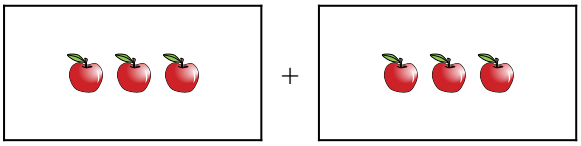

9) 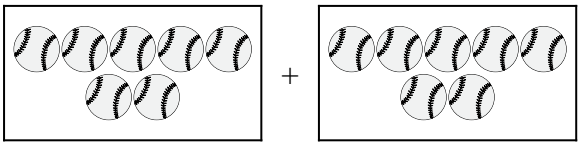

10) 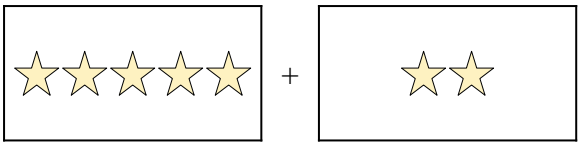

Answers

1. 9 + 1 = 10
2. 8 + 2 = 10
3. 8 + 1 = 9
4. 3 + 9 = 12
5. 6 + 1 = 7
6. 7 + 9 = 16
7. 3 + 10 = 13
8. 3 + 3 = 6
9. 7 + 7 = 14
10. 5 + 2 = 7

1-10	90	80	70	60	50	40	30	20	10	0

Matching Addition

Name:

Express the visual problem as an equation with answer.

1) 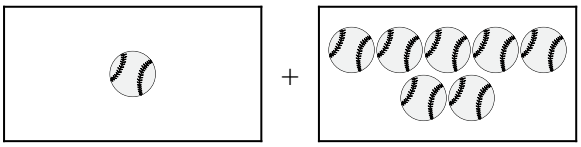

2) 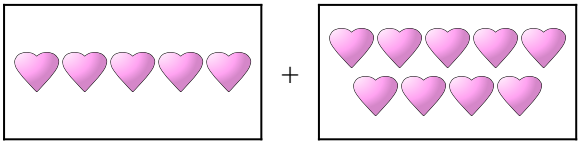

3) 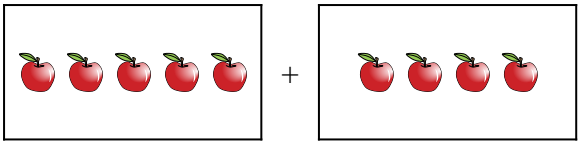

4) 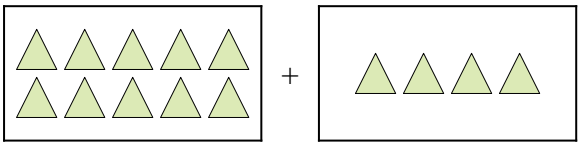

5) 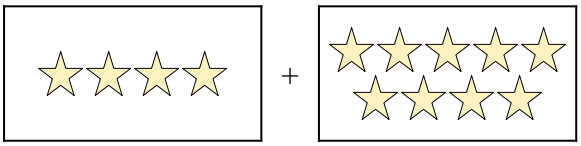

6) 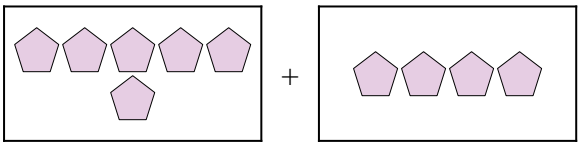

7) 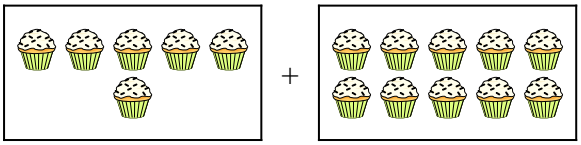

8) 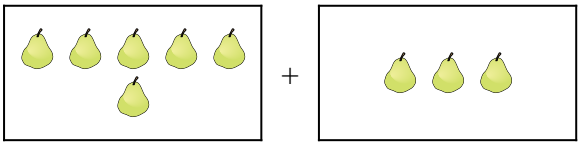

9) 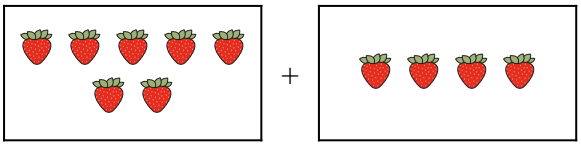

10) 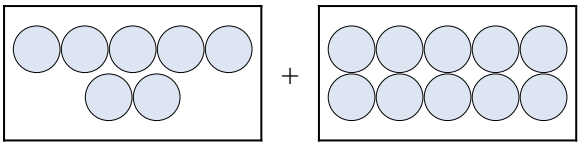

Answers

1. _____
2. _____
3. _____
4. _____
5. _____
6. _____
7. _____
8. _____
9. _____
10. _____

1-10	90	80	70	60	50	40	30	20	10	0

Matching Addition

Name: **Answer Key**

Express the visual problem as an equation with answer.

1) 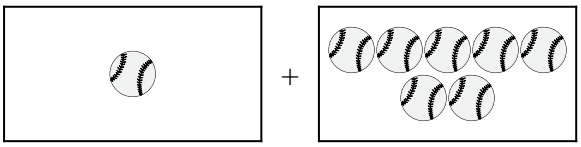

2) 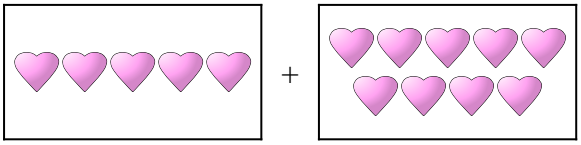

3) 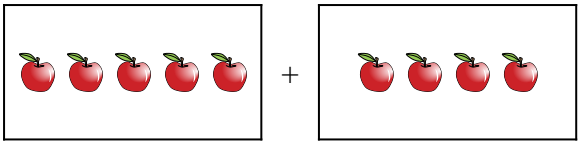

4) 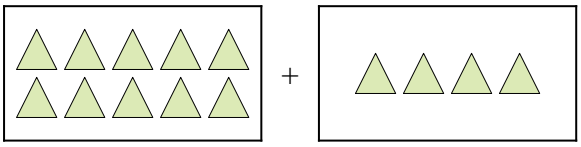

5) 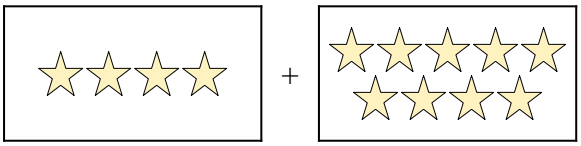

6) 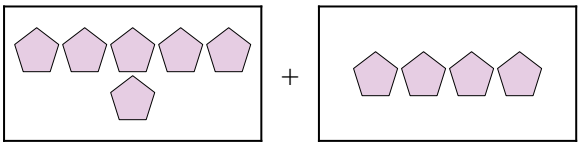

7) 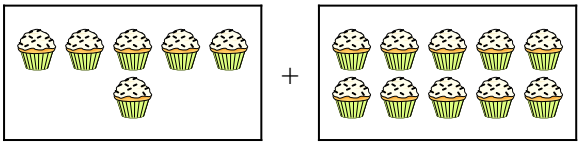

8) 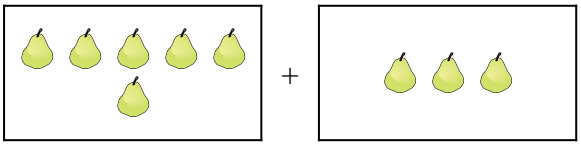

9) 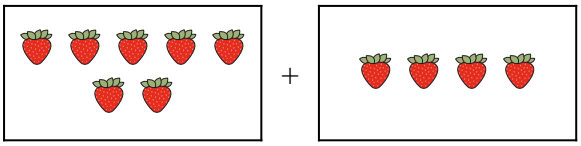

10) 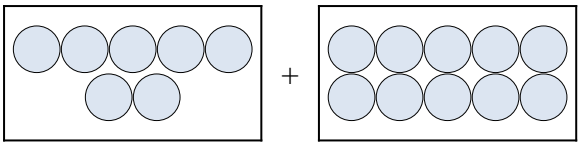

Answers

1. **1 + 7 = 8**
2. **5 + 9 = 14**
3. **5 + 4 = 9**
4. **10 + 4 = 14**
5. **4 + 9 = 13**
6. **6 + 4 = 10**
7. **6 + 10 = 16**
8. **6 + 3 = 9**
9. **7 + 4 = 11**
10. **7 + 10 = 17**

1-10	90	80	70	60	50	40	30	20	10	0

Matching Addition

Name:

Express the visual problem as an equation with answer.

1) 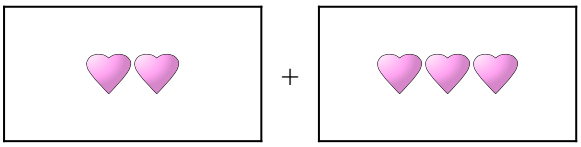

2) 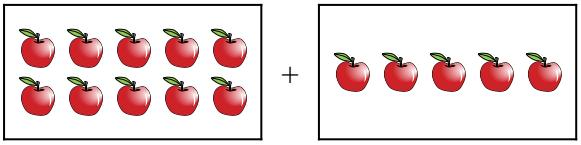

3) 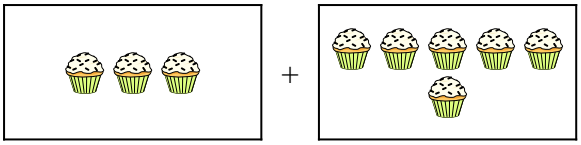

4) 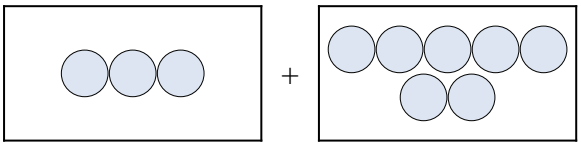

5) 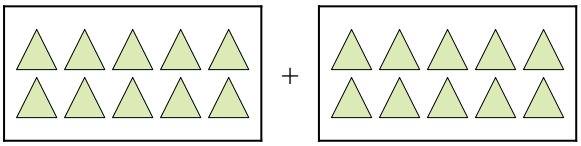

6) 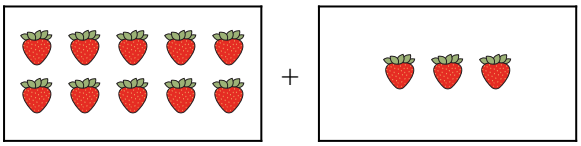

7) 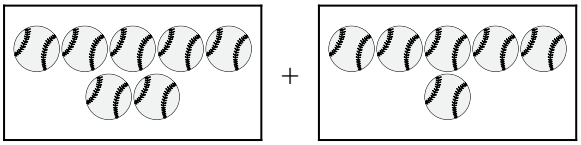

8) 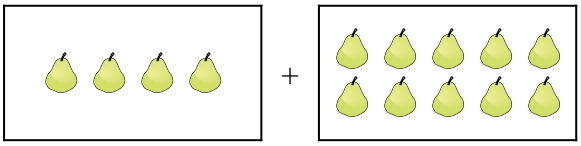

9) 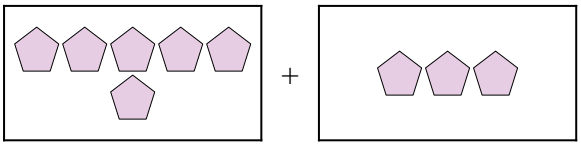

10) 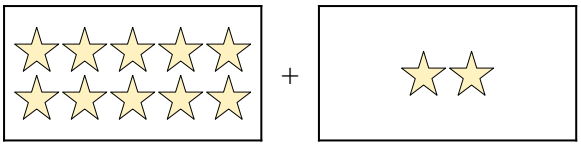

Answers

1. _____
2. _____
3. _____
4. _____
5. _____
6. _____
7. _____
8. _____
9. _____
10. _____

1-10	90	80	70	60	50	40	30	20	10	0

Matching Addition

Name: **Answer Key**

Express the visual problem as an equation with answer.

1) 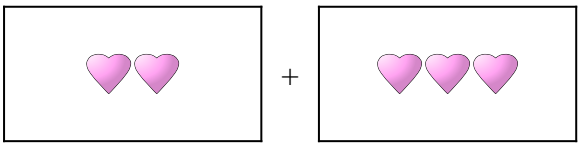

2) 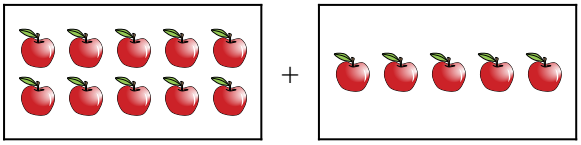

3) 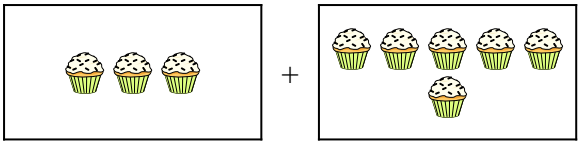

4) 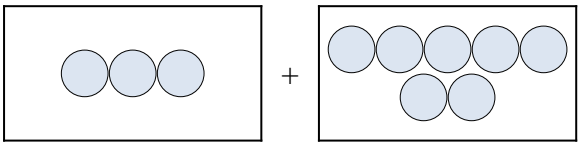

5) 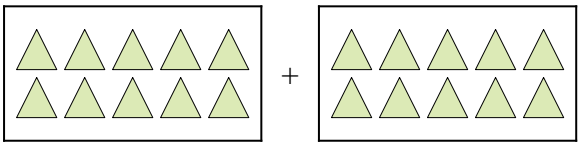

6) 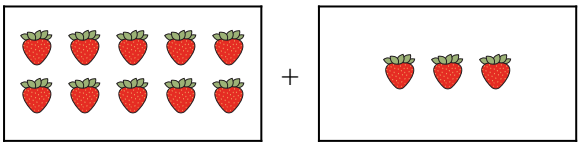

7) 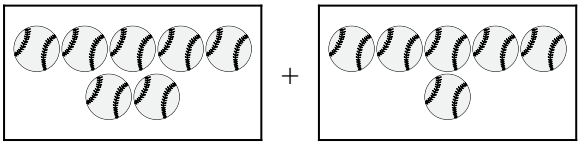

8) 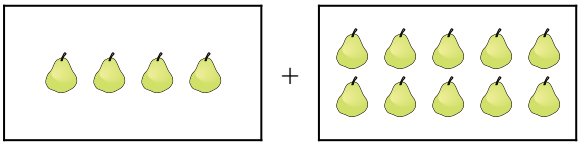

9) 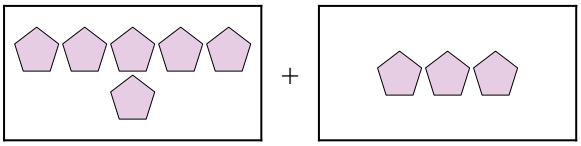

10) 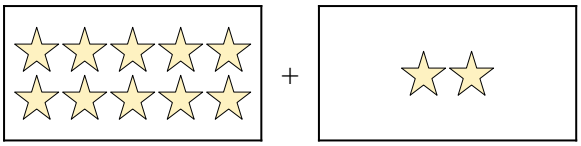

Answers

1. 2 + 3 = 5
2. 10 + 5 = 15
3. 3 + 6 = 9
4. 3 + 7 = 10
5. 10 + 10 = 20
6. 10 + 3 = 13
7. 7 + 6 = 13
8. 4 + 10 = 14
9. 6 + 3 = 9
10. 10 + 2 = 12

1-10	90	80	70	60	50	40	30	20	10	0

Matching Addition

Name:

Express the visual problem as an equation with answer.

1) 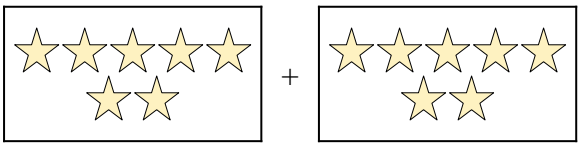

2) 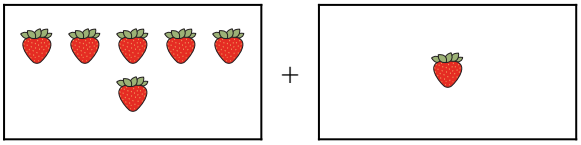

3) 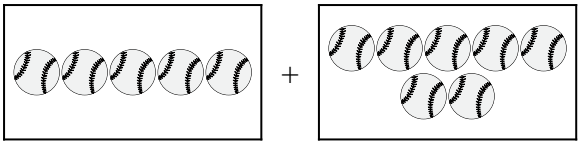

4) 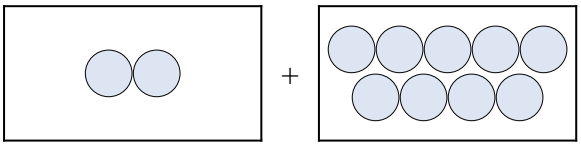

5) 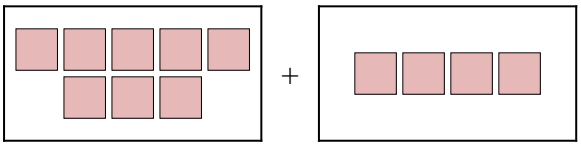

6) 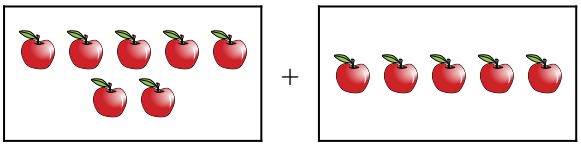

7) 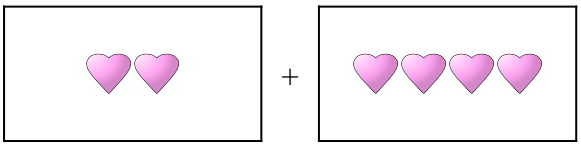

8) 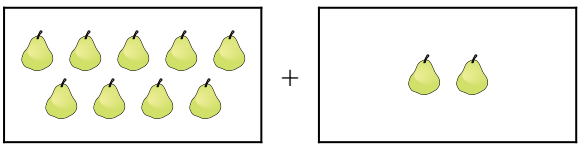

9) 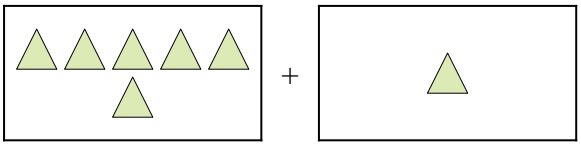

10) 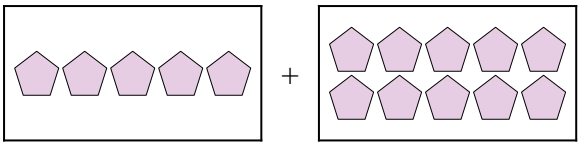

Answers

1. _____
2. _____
3. _____
4. _____
5. _____
6. _____
7. _____
8. _____
9. _____
10. _____

1-10	90	80	70	60	50	40	30	20	10	0

Matching Addition

Name: **Answer Key**

Express the visual problem as an equation with answer.

1) 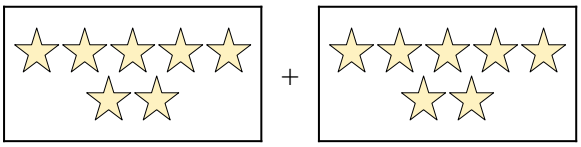

2) 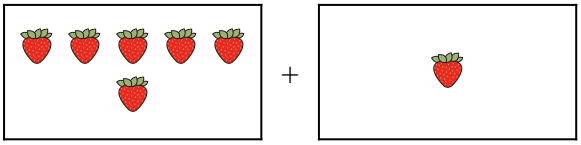

3) 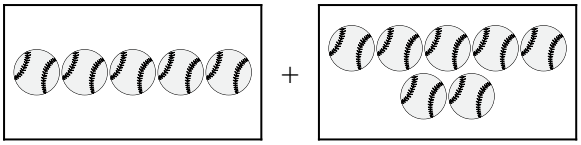

4) 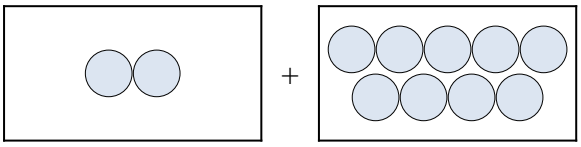

5) 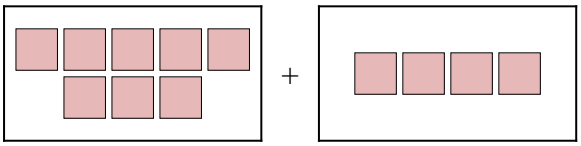

6) 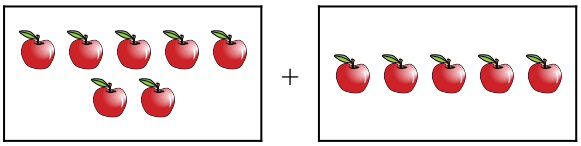

7) 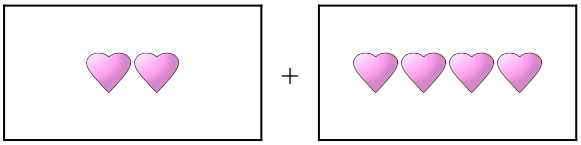

8) 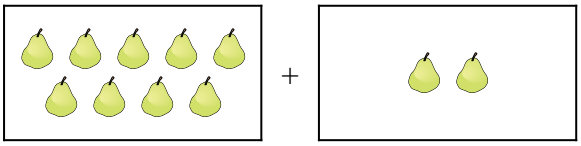

9) 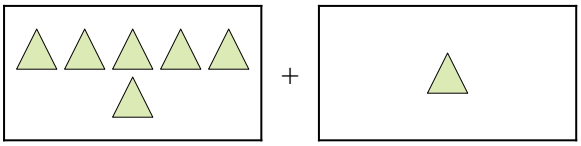

10) 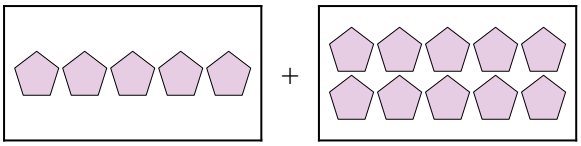

Answers

1. **7 + 7 = 14**
2. **6 + 1 = 7**
3. **5 + 7 = 12**
4. **2 + 9 = 11**
5. **8 + 4 = 12**
6. **7 + 5 = 12**
7. **2 + 4 = 6**
8. **9 + 2 = 11**
9. **6 + 1 = 7**
10. **5 + 10 = 15**

1-10	90	80	70	60	50	40	30	20	10	0

Matching Addition

Name:

Express the visual problem as an equation with answer.

1) 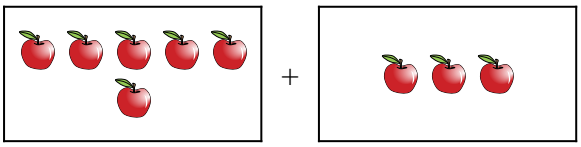

2) 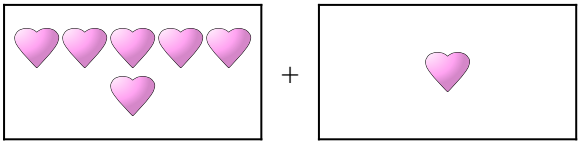

3) 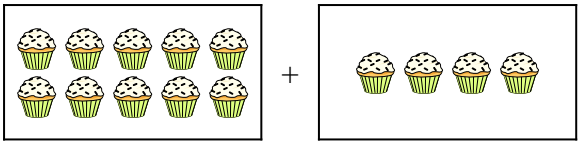

4) 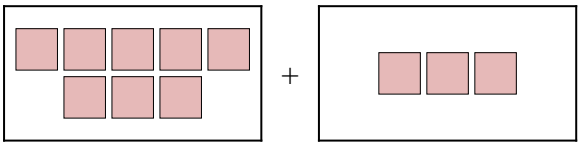

5) 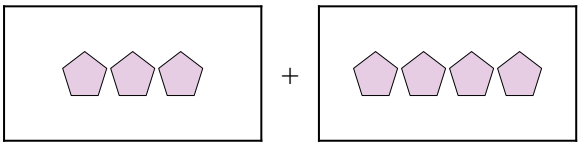

6) 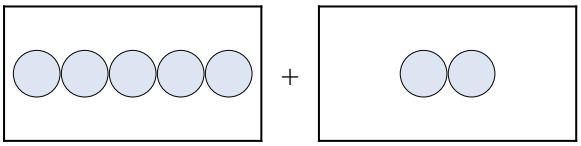

7) 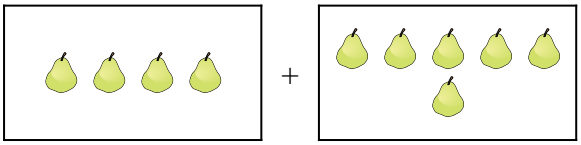

8) 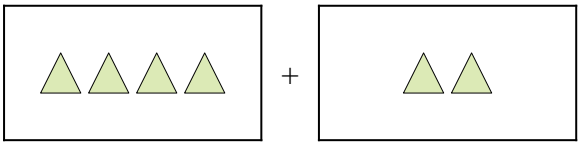

9) 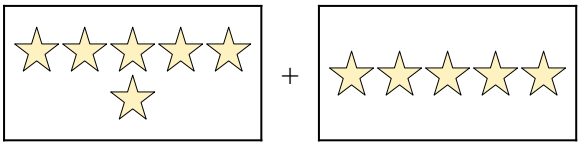

10) 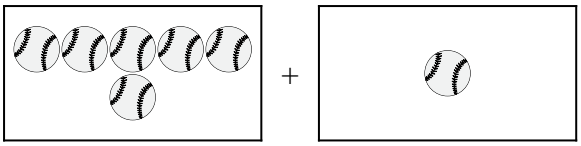

Answers

1. _____
2. _____
3. _____
4. _____
5. _____
6. _____
7. _____
8. _____
9. _____
10. _____

1-10	90	80	70	60	50	40	30	20	10	0

Matching Addition

Name: **Answer Key**

Express the visual problem as an equation with answer.

1) 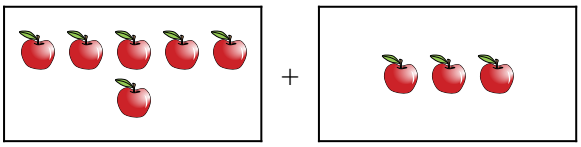

2) 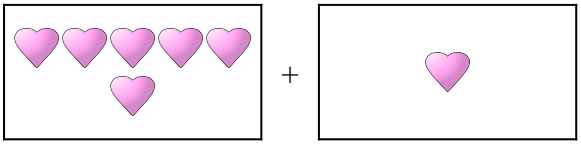

3) 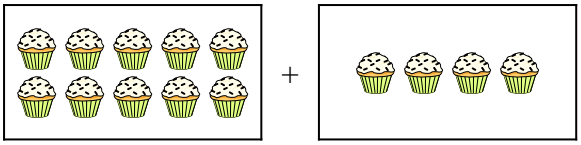

4) 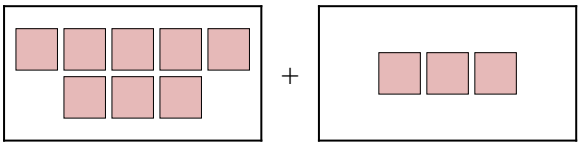

5) 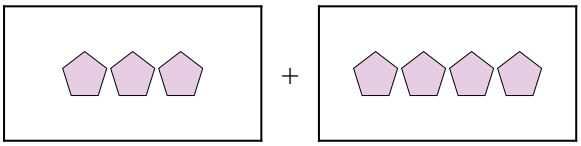

6) 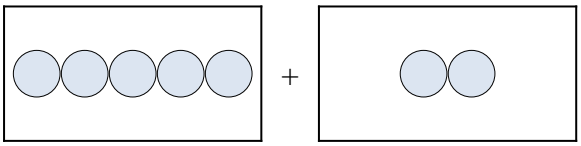

7) 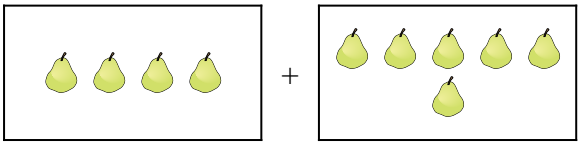

8) 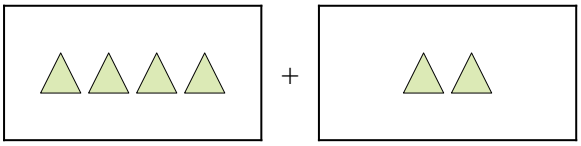

9) 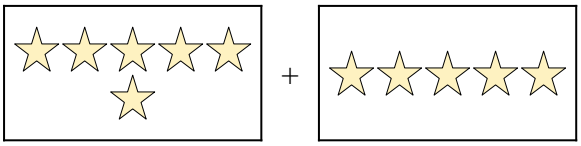

10) 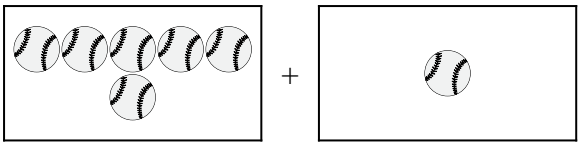

Answers

1. 6 + 3 = 9
2. 6 + 1 = 7
3. 10 + 4 = 14
4. 8 + 3 = 11
5. 3 + 4 = 7
6. 5 + 2 = 7
7. 4 + 6 = 10
8. 4 + 2 = 6
9. 6 + 5 = 11
10. 6 + 1 = 7

1-10	90	80	70	60	50	40	30	20	10	0

Matching Addition

Name:

Express the visual problem as an equation with answer.

1) 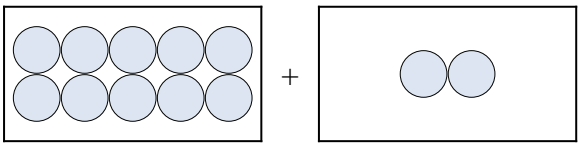

2) 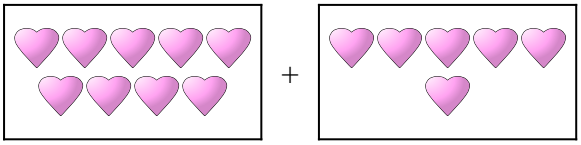

3) 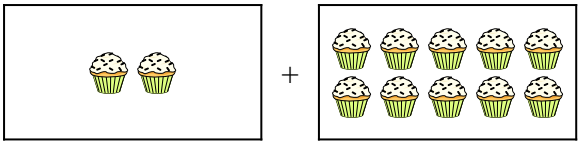

4) 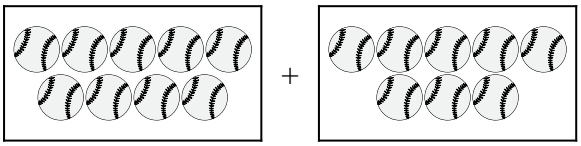

5) 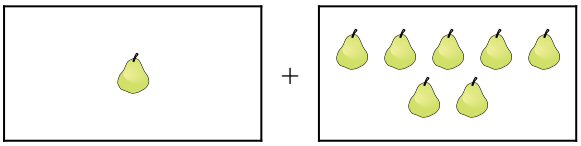

6) 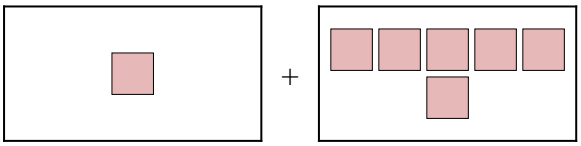

7) 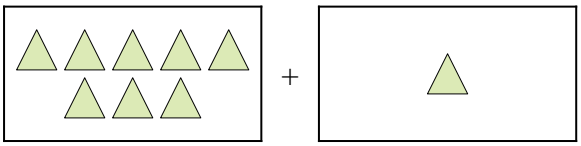

8) 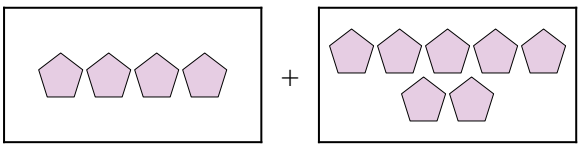

9) 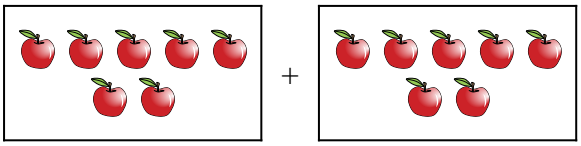

10) 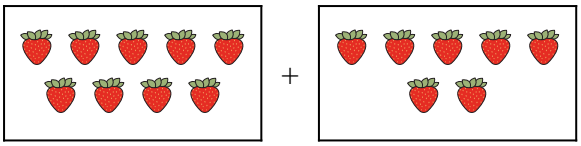

Answers

1. _____
2. _____
3. _____
4. _____
5. _____
6. _____
7. _____
8. _____
9. _____
10. _____

1-10	90	80	70	60	50	40	30	20	10	0

Matching Addition

Name: **Answer Key**

Express the visual problem as an equation with answer.

1) 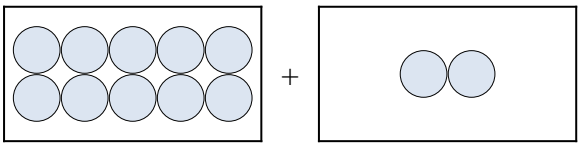

2) 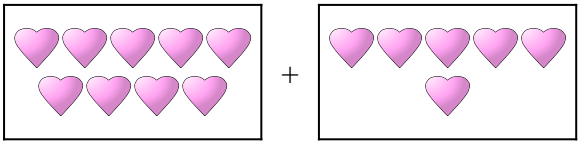

3) 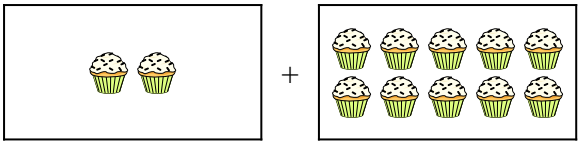

4) 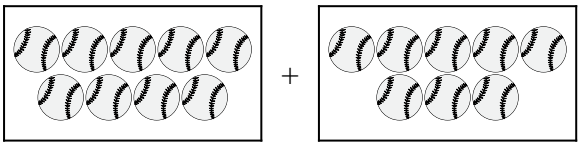

5) 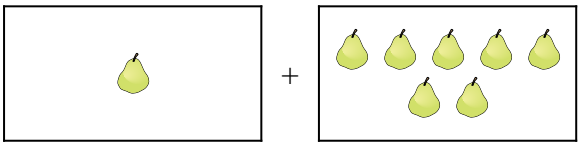

6) 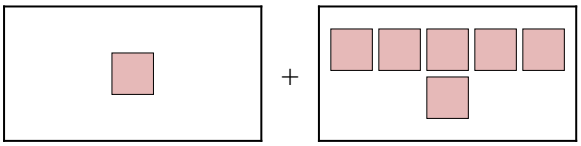

7) 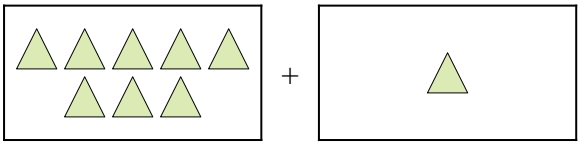

8) 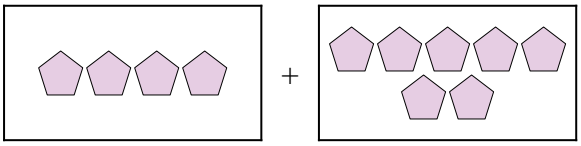

9) 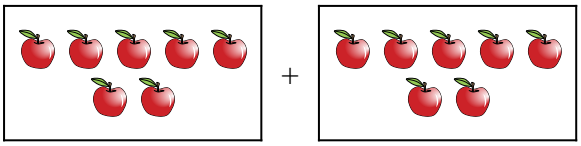

10) 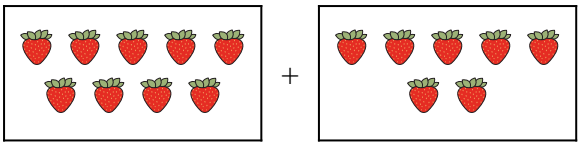

Answers

1. **10 + 2 = 12**
2. **9 + 6 = 15**
3. **2 + 10 = 12**
4. **9 + 8 = 17**
5. **1 + 7 = 8**
6. **1 + 6 = 7**
7. **8 + 1 = 9**
8. **4 + 7 = 11**
9. **7 + 7 = 14**
10. **9 + 7 = 16**

1-10	90	80	70	60	50	40	30	20	10	0

Matching Addition

Name:

Express the visual problem as an equation with answer.

1) 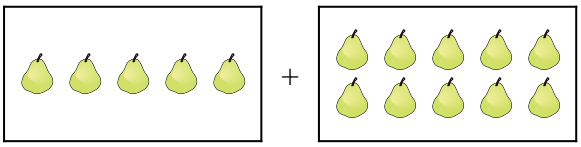

2) 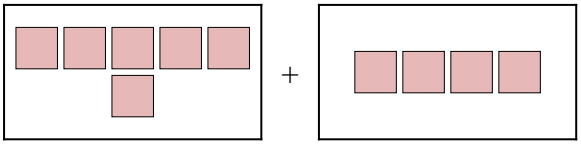

3) 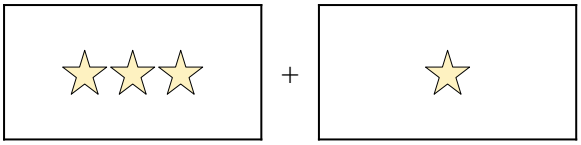

4) 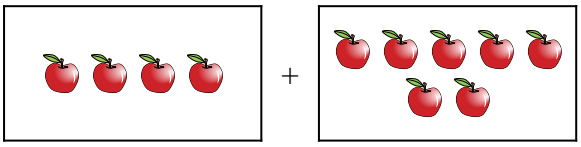

5) 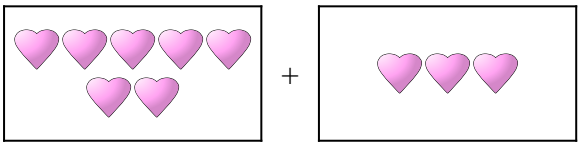

6) 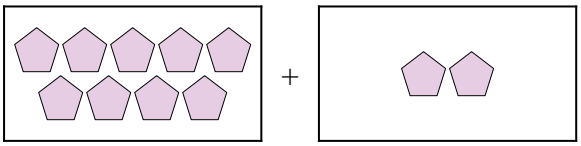

7) 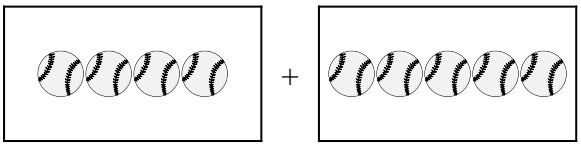

8) 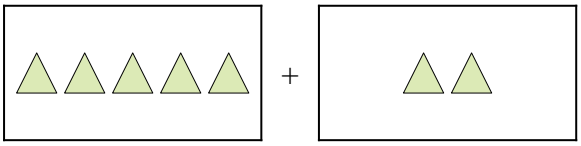

9) 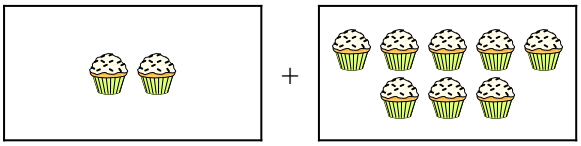

10) 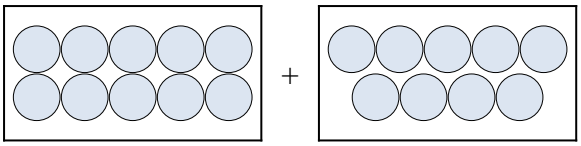

Answers

1. _____
2. _____
3. _____
4. _____
5. _____
6. _____
7. _____
8. _____
9. _____
10. _____

1-10	90	80	70	60	50	40	30	20	10	0

Matching Addition

Name: **Answer Key**

Express the visual problem as an equation with answer.

1) 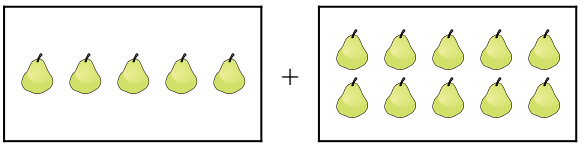

2) 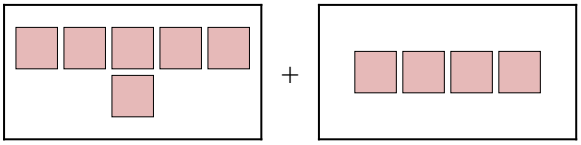

3) 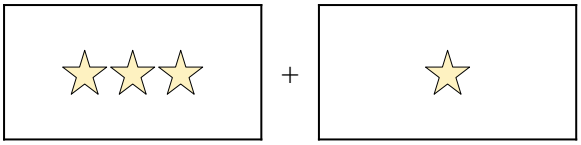

4) 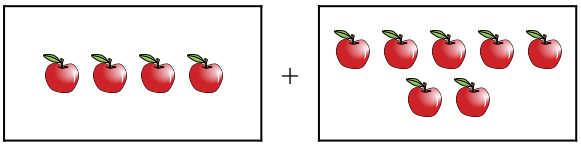

5) 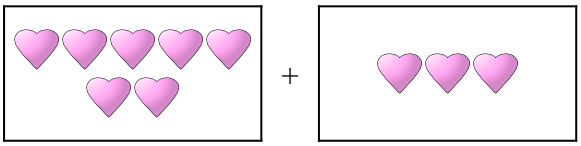

6) 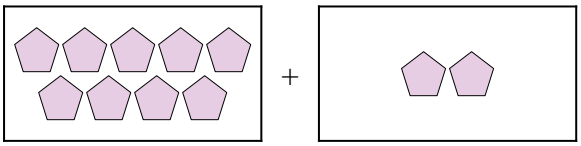

7) 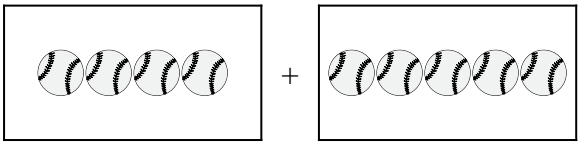

8) 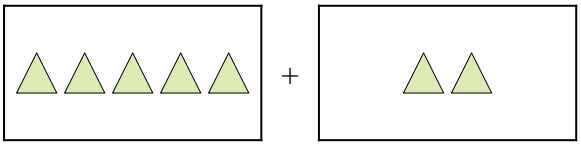

9) 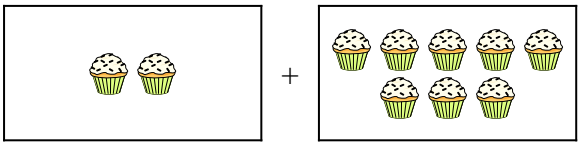

10) 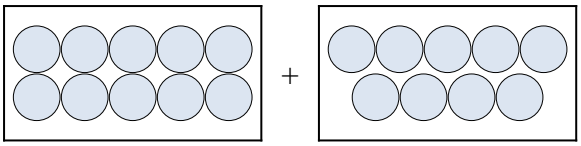

Answers

1. **5 + 10 = 15**
2. **6 + 4 = 10**
3. **3 + 1 = 4**
4. **4 + 7 = 11**
5. **7 + 3 = 10**
6. **9 + 2 = 11**
7. **4 + 5 = 9**
8. **5 + 2 = 7**
9. **2 + 8 = 10**
10. **10 + 9 = 19**

1-10	90	80	70	60	50	40	30	20	10	0

Matching Addition

Name:

Express the visual problem as an equation with answer.

1) 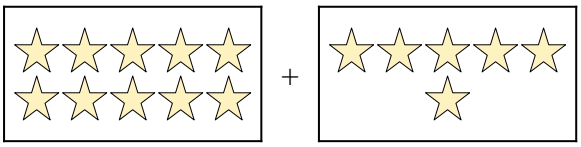

2) 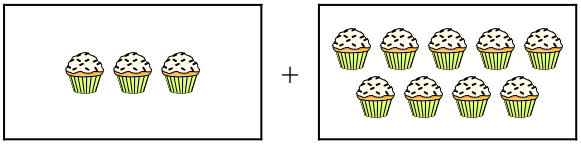

3) 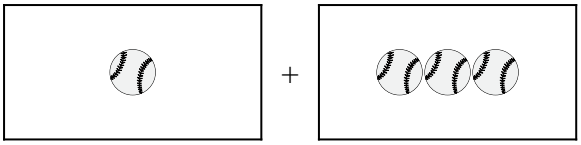

4) 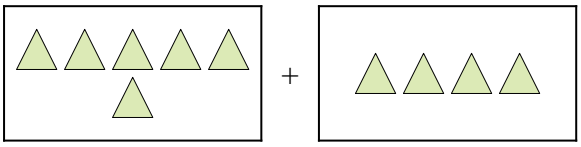

5) 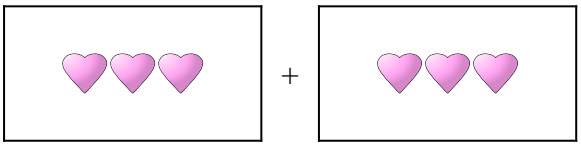

6) 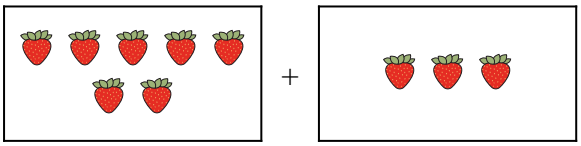

7) 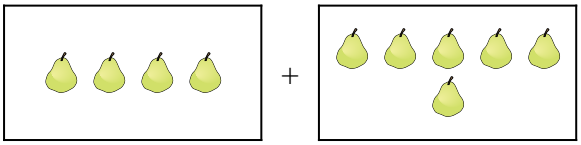

8) 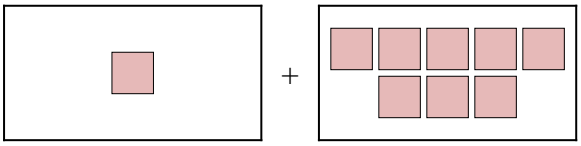

9) 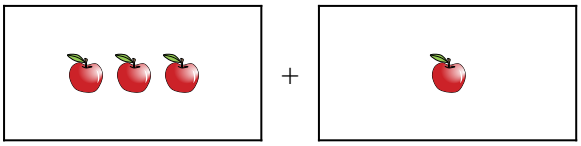

10) 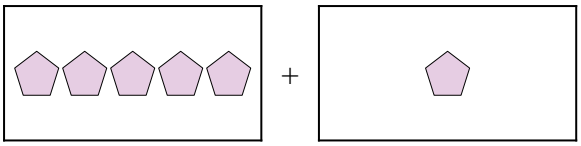

Answers

1. _____
2. _____
3. _____
4. _____
5. _____
6. _____
7. _____
8. _____
9. _____
10. _____

1-10	90	80	70	60	50	40	30	20	10	0

Matching Addition

Name: **Answer Key**

Express the visual problem as an equation with answer.

1) 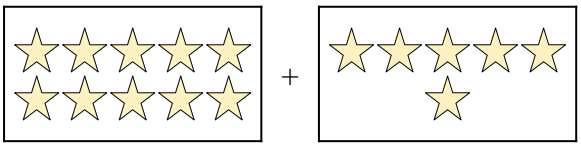

2) 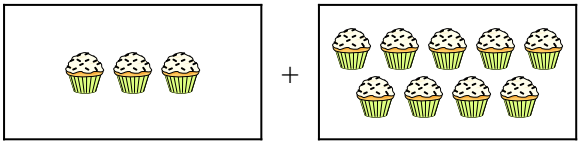

3) 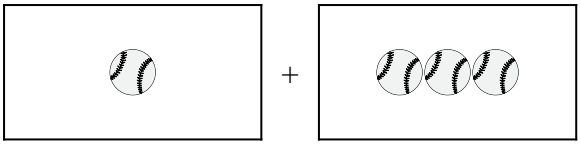

4) 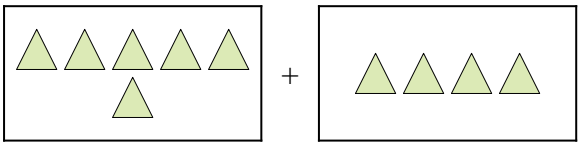

5) 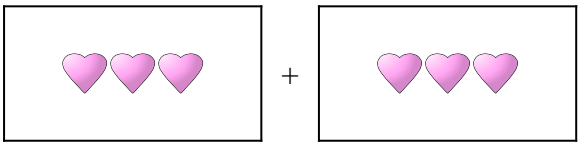

6) 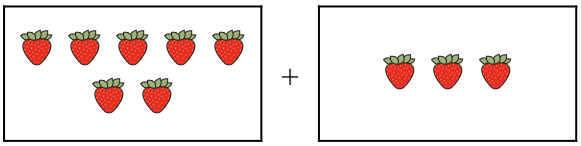

7) 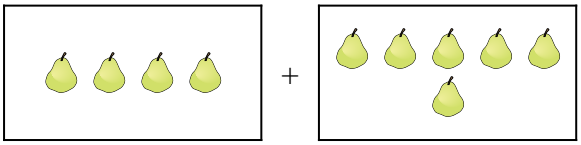

8) 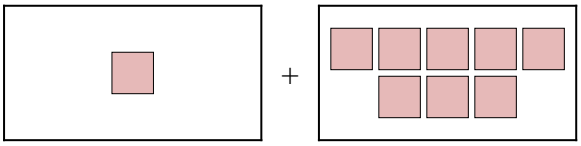

9) 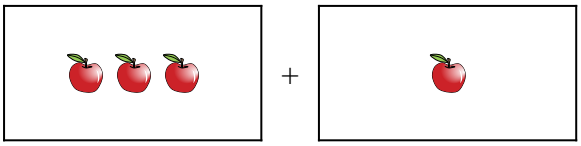

10) 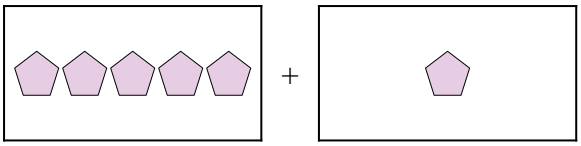

Answers

1. **10 + 6 = 16**
2. **3 + 9 = 12**
3. **1 + 3 = 4**
4. **6 + 4 = 10**
5. **3 + 3 = 6**
6. **7 + 3 = 10**
7. **4 + 6 = 10**
8. **1 + 8 = 9**
9. **3 + 1 = 4**
10. **5 + 1 = 6**

1-10	90	80	70	60	50	40	30	20	10	0