Division Drills (6s) Name:

Fill in the blanks for each problem.

30÷6 = _____	36÷6 = _____	60÷6 = _____	12÷6 = _____
18÷6 = _____	42÷6 = _____	24÷6 = _____	54÷6 = _____
48÷6 = _____	6÷6 = _____	30÷6 = _____	12÷6 = _____
36÷6 = _____	54÷6 = _____	6÷6 = _____	60÷6 = _____
18÷6 = _____	42÷6 = _____	48÷6 = _____	24÷6 = _____
12÷6 = _____	36÷6 = _____	30÷6 = _____	42÷6 = _____
6÷6 = _____	54÷6 = _____	48÷6 = _____	24÷6 = _____
60÷6 = _____	18÷6 = _____	36÷6 = _____	60÷6 = _____
30÷6 = _____	54÷6 = _____	24÷6 = _____	18÷6 = _____
42÷6 = _____	12÷6 = _____	6÷6 = _____	48÷6 = _____
60÷6 = _____	30÷6 = _____	36÷6 = _____	6÷6 = _____
12÷6 = _____	24÷6 = _____	18÷6 = _____	42÷6 = _____
54÷6 = _____	48÷6 = _____	36÷6 = _____	18÷6 = _____
48÷6 = _____	12÷6 = _____	54÷6 = _____	30÷6 = _____
24÷6 = _____	60÷6 = _____	6÷6 = _____	42÷6 = _____
42÷6 = _____	48÷6 = _____	30÷6 = _____	24÷6 = _____
12÷6 = _____	60÷6 = _____	36÷6 = _____	6÷6 = _____
18÷6 = _____	54÷6 = _____	30÷6 = _____	54÷6 = _____
60÷6 = _____	24÷6 = _____	48÷6 = _____	36÷6 = _____
6÷6 = _____	42÷6 = _____	12÷6 = _____	18÷6 = _____
42÷6 = _____	12÷6 = _____	60÷6 = _____	30÷6 = _____
54÷6 = _____	18÷6 = _____	48÷6 = _____	6÷6 = _____
36÷6 = _____	24÷6 = _____	42÷6 = _____	36÷6 = _____
30÷6 = _____	24÷6 = _____	48÷6 = _____	60÷6 = _____
6÷6 = _____	12÷6 = _____	18÷6 = _____	54÷6 = _____

1-15	99	98	97	96	95	94	93	92	91	90	89	88	87	86	85
16-30	84	83	82	81	80	79	78	77	76	75	74	73	72	71	70

Division Drills (6s) Name: **Answer Key**

Fill in the blanks for each problem.

30÷6 = 5	36÷6 = 6	60÷6 = 10	12÷6 = 2
18÷6 = 3	42÷6 = 7	24÷6 = 4	54÷6 = 9
48÷6 = 8	6÷6 = 1	30÷6 = 5	12÷6 = 2
36÷6 = 6	54÷6 = 9	6÷6 = 1	60÷6 = 10
18÷6 = 3	42÷6 = 7	48÷6 = 8	24÷6 = 4
12÷6 = 2	36÷6 = 6	30÷6 = 5	42÷6 = 7
6÷6 = 1	54÷6 = 9	48÷6 = 8	24÷6 = 4
60÷6 = 10	18÷6 = 3	36÷6 = 6	60÷6 = 10
30÷6 = 5	54÷6 = 9	24÷6 = 4	18÷6 = 3
42÷6 = 7	12÷6 = 2	6÷6 = 1	48÷6 = 8
60÷6 = 10	30÷6 = 5	36÷6 = 6	6÷6 = 1
12÷6 = 2	24÷6 = 4	18÷6 = 3	42÷6 = 7
54÷6 = 9	48÷6 = 8	36÷6 = 6	18÷6 = 3
48÷6 = 8	12÷6 = 2	54÷6 = 9	30÷6 = 5
24÷6 = 4	60÷6 = 10	6÷6 = 1	42÷6 = 7
42÷6 = 7	48÷6 = 8	30÷6 = 5	24÷6 = 4
12÷6 = 2	60÷6 = 10	36÷6 = 6	6÷6 = 1
18÷6 = 3	54÷6 = 9	30÷6 = 5	54÷6 = 9
60÷6 = 10	24÷6 = 4	48÷6 = 8	36÷6 = 6
6÷6 = 1	42÷6 = 7	12÷6 = 2	18÷6 = 3
42÷6 = 7	12÷6 = 2	60÷6 = 10	30÷6 = 5
54÷6 = 9	18÷6 = 3	48÷6 = 8	6÷6 = 1
36÷6 = 6	24÷6 = 4	42÷6 = 7	36÷6 = 6
30÷6 = 5	24÷6 = 4	48÷6 = 8	60÷6 = 10
6÷6 = 1	12÷6 = 2	18÷6 = 3	54÷6 = 9

1-15	99	98	97	96	95	94	93	92	91	90	89	88	87	86	85
16-30	84	83	82	81	80	79	78	77	76	75	74	73	72	71	70

Division Drills (6s) Name:

Fill in the blanks for each problem.

48÷6 = _____	12÷6 = _____	24÷6 = _____	18÷6 = _____
30÷6 = _____	54÷6 = _____	6÷6 = _____	36÷6 = _____
60÷6 = _____	42÷6 = _____	24÷6 = _____	6÷6 = _____
54÷6 = _____	36÷6 = _____	60÷6 = _____	48÷6 = _____
30÷6 = _____	18÷6 = _____	12÷6 = _____	42÷6 = _____
36÷6 = _____	24÷6 = _____	48÷6 = _____	6÷6 = _____
18÷6 = _____	54÷6 = _____	60÷6 = _____	30÷6 = _____
42÷6 = _____	12÷6 = _____	36÷6 = _____	24÷6 = _____
60÷6 = _____	6÷6 = _____	12÷6 = _____	54÷6 = _____
48÷6 = _____	42÷6 = _____	18÷6 = _____	30÷6 = _____
48÷6 = _____	60÷6 = _____	24÷6 = _____	36÷6 = _____
54÷6 = _____	30÷6 = _____	6÷6 = _____	18÷6 = _____
12÷6 = _____	42÷6 = _____	60÷6 = _____	30÷6 = _____
24÷6 = _____	18÷6 = _____	48÷6 = _____	12÷6 = _____
36÷6 = _____	54÷6 = _____	42÷6 = _____	6÷6 = _____
42÷6 = _____	48÷6 = _____	54÷6 = _____	60÷6 = _____
24÷6 = _____	18÷6 = _____	36÷6 = _____	12÷6 = _____
6÷6 = _____	30÷6 = _____	18÷6 = _____	6÷6 = _____
54÷6 = _____	36÷6 = _____	24÷6 = _____	48÷6 = _____
30÷6 = _____	12÷6 = _____	42÷6 = _____	60÷6 = _____
42÷6 = _____	24÷6 = _____	54÷6 = _____	6÷6 = _____
48÷6 = _____	12÷6 = _____	30÷6 = _____	18÷6 = _____
36÷6 = _____	60÷6 = _____	54÷6 = _____	42÷6 = _____
30÷6 = _____	48÷6 = _____	18÷6 = _____	6÷6 = _____
60÷6 = _____	12÷6 = _____	24÷6 = _____	36÷6 = _____

1-15	99	98	97	96	95	94	93	92	91	90	89	88	87	86	85
16-30	84	83	82	81	80	79	78	77	76	75	74	73	72	71	70

Division Drills (6s) Name: **Answer Key**

Fill in the blanks for each problem.

48÷6 = 8	12÷6 = 2	24÷6 = 4	18÷6 = 3
30÷6 = 5	54÷6 = 9	6÷6 = 1	36÷6 = 6
60÷6 = 10	42÷6 = 7	24÷6 = 4	6÷6 = 1
54÷6 = 9	36÷6 = 6	60÷6 = 10	48÷6 = 8
30÷6 = 5	18÷6 = 3	12÷6 = 2	42÷6 = 7
36÷6 = 6	24÷6 = 4	48÷6 = 8	6÷6 = 1
18÷6 = 3	54÷6 = 9	60÷6 = 10	30÷6 = 5
42÷6 = 7	12÷6 = 2	36÷6 = 6	24÷6 = 4
60÷6 = 10	6÷6 = 1	12÷6 = 2	54÷6 = 9
48÷6 = 8	42÷6 = 7	18÷6 = 3	30÷6 = 5
48÷6 = 8	60÷6 = 10	24÷6 = 4	36÷6 = 6
54÷6 = 9	30÷6 = 5	6÷6 = 1	18÷6 = 3
12÷6 = 2	42÷6 = 7	60÷6 = 10	30÷6 = 5
24÷6 = 4	18÷6 = 3	48÷6 = 8	12÷6 = 2
36÷6 = 6	54÷6 = 9	42÷6 = 7	6÷6 = 1
42÷6 = 7	48÷6 = 8	54÷6 = 9	60÷6 = 10
24÷6 = 4	18÷6 = 3	36÷6 = 6	12÷6 = 2
6÷6 = 1	30÷6 = 5	18÷6 = 3	6÷6 = 1
54÷6 = 9	36÷6 = 6	24÷6 = 4	48÷6 = 8
30÷6 = 5	12÷6 = 2	42÷6 = 7	60÷6 = 10
42÷6 = 7	24÷6 = 4	54÷6 = 9	6÷6 = 1
48÷6 = 8	12÷6 = 2	30÷6 = 5	18÷6 = 3
36÷6 = 6	60÷6 = 10	54÷6 = 9	42÷6 = 7
30÷6 = 5	48÷6 = 8	18÷6 = 3	6÷6 = 1
60÷6 = 10	12÷6 = 2	24÷6 = 4	36÷6 = 6

1-15	99	98	97	96	95	94	93	92	91	90	89	88	87	86	85
16-30	84	83	82	81	80	79	78	77	76	75	74	73	72	71	70

Division Drills (6s) Name:

Fill in the blanks for each problem.

18÷6 = _____	60÷6 = _____	54÷6 = _____	6÷6 = _____
36÷6 = _____	48÷6 = _____	30÷6 = _____	42÷6 = _____
24÷6 = _____	12÷6 = _____	18÷6 = _____	12÷6 = _____
54÷6 = _____	48÷6 = _____	36÷6 = _____	30÷6 = _____
6÷6 = _____	42÷6 = _____	24÷6 = _____	60÷6 = _____
48÷6 = _____	54÷6 = _____	12÷6 = _____	60÷6 = _____
42÷6 = _____	36÷6 = _____	18÷6 = _____	30÷6 = _____
24÷6 = _____	6÷6 = _____	18÷6 = _____	54÷6 = _____
12÷6 = _____	60÷6 = _____	30÷6 = _____	42÷6 = _____
48÷6 = _____	6÷6 = _____	24÷6 = _____	36÷6 = _____
12÷6 = _____	30÷6 = _____	60÷6 = _____	24÷6 = _____
18÷6 = _____	6÷6 = _____	54÷6 = _____	48÷6 = _____
36÷6 = _____	42÷6 = _____	6÷6 = _____	42÷6 = _____
30÷6 = _____	60÷6 = _____	24÷6 = _____	54÷6 = _____
18÷6 = _____	36÷6 = _____	48÷6 = _____	12÷6 = _____
24÷6 = _____	12÷6 = _____	18÷6 = _____	48÷6 = _____
6÷6 = _____	30÷6 = _____	60÷6 = _____	42÷6 = _____
54÷6 = _____	36÷6 = _____	42÷6 = _____	30÷6 = _____
60÷6 = _____	54÷6 = _____	48÷6 = _____	12÷6 = _____
6÷6 = _____	24÷6 = _____	18÷6 = _____	36÷6 = _____
30÷6 = _____	60÷6 = _____	54÷6 = _____	12÷6 = _____
36÷6 = _____	42÷6 = _____	48÷6 = _____	18÷6 = _____
24÷6 = _____	6÷6 = _____	60÷6 = _____	54÷6 = _____
30÷6 = _____	24÷6 = _____	6÷6 = _____	48÷6 = _____
18÷6 = _____	42÷6 = _____	12÷6 = _____	36÷6 = _____

1-15	99	98	97	96	95	94	93	92	91	90	89	88	87	86	85
16-30	84	83	82	81	80	79	78	77	76	75	74	73	72	71	70

Division Drills (6s) Name: **Answer Key**

Fill in the blanks for each problem.

18÷6 = 3	60÷6 = 10	54÷6 = 9	6÷6 = 1
36÷6 = 6	48÷6 = 8	30÷6 = 5	42÷6 = 7
24÷6 = 4	12÷6 = 2	18÷6 = 3	12÷6 = 2
54÷6 = 9	48÷6 = 8	36÷6 = 6	30÷6 = 5
6÷6 = 1	42÷6 = 7	24÷6 = 4	60÷6 = 10
48÷6 = 8	54÷6 = 9	12÷6 = 2	60÷6 = 10
42÷6 = 7	36÷6 = 6	18÷6 = 3	30÷6 = 5
24÷6 = 4	6÷6 = 1	18÷6 = 3	54÷6 = 9
12÷6 = 2	60÷6 = 10	30÷6 = 5	42÷6 = 7
48÷6 = 8	6÷6 = 1	24÷6 = 4	36÷6 = 6
12÷6 = 2	30÷6 = 5	60÷6 = 10	24÷6 = 4
18÷6 = 3	6÷6 = 1	54÷6 = 9	48÷6 = 8
36÷6 = 6	42÷6 = 7	6÷6 = 1	42÷6 = 7
30÷6 = 5	60÷6 = 10	24÷6 = 4	54÷6 = 9
18÷6 = 3	36÷6 = 6	48÷6 = 8	12÷6 = 2
24÷6 = 4	12÷6 = 2	18÷6 = 3	48÷6 = 8
6÷6 = 1	30÷6 = 5	60÷6 = 10	42÷6 = 7
54÷6 = 9	36÷6 = 6	42÷6 = 7	30÷6 = 5
60÷6 = 10	54÷6 = 9	48÷6 = 8	12÷6 = 2
6÷6 = 1	24÷6 = 4	18÷6 = 3	36÷6 = 6
30÷6 = 5	60÷6 = 10	54÷6 = 9	12÷6 = 2
36÷6 = 6	42÷6 = 7	48÷6 = 8	18÷6 = 3
24÷6 = 4	6÷6 = 1	60÷6 = 10	54÷6 = 9
30÷6 = 5	24÷6 = 4	6÷6 = 1	48÷6 = 8
18÷6 = 3	42÷6 = 7	12÷6 = 2	36÷6 = 6

1-15	99	98	97	96	95	94	93	92	91	90	89	88	87	86	85
16-30	84	83	82	81	80	79	78	77	76	75	74	73	72	71	70

Division Drills (6s) Name:

Fill in the blanks for each problem.

30÷6 = _____	12÷6 = _____	6÷6 = _____	54÷6 = _____
36÷6 = _____	60÷6 = _____	18÷6 = _____	42÷6 = _____
24÷6 = _____	48÷6 = _____	12÷6 = _____	18÷6 = _____
60÷6 = _____	48÷6 = _____	42÷6 = _____	6÷6 = _____
30÷6 = _____	54÷6 = _____	36÷6 = _____	24÷6 = _____
18÷6 = _____	24÷6 = _____	42÷6 = _____	60÷6 = _____
36÷6 = _____	54÷6 = _____	48÷6 = _____	6÷6 = _____
30÷6 = _____	12÷6 = _____	42÷6 = _____	18÷6 = _____
6÷6 = _____	12÷6 = _____	30÷6 = _____	36÷6 = _____
48÷6 = _____	54÷6 = _____	60÷6 = _____	24÷6 = _____
36÷6 = _____	54÷6 = _____	6÷6 = _____	12÷6 = _____
18÷6 = _____	42÷6 = _____	30÷6 = _____	48÷6 = _____
60÷6 = _____	24÷6 = _____	24÷6 = _____	60÷6 = _____
12÷6 = _____	42÷6 = _____	6÷6 = _____	30÷6 = _____
36÷6 = _____	54÷6 = _____	48÷6 = _____	18÷6 = _____
54÷6 = _____	6÷6 = _____	30÷6 = _____	48÷6 = _____
60÷6 = _____	12÷6 = _____	24÷6 = _____	18÷6 = _____
36÷6 = _____	42÷6 = _____	6÷6 = _____	36÷6 = _____
48÷6 = _____	42÷6 = _____	30÷6 = _____	54÷6 = _____
18÷6 = _____	60÷6 = _____	12÷6 = _____	24÷6 = _____
36÷6 = _____	18÷6 = _____	60÷6 = _____	24÷6 = _____
54÷6 = _____	12÷6 = _____	42÷6 = _____	6÷6 = _____
48÷6 = _____	30÷6 = _____	18÷6 = _____	6÷6 = _____
12÷6 = _____	60÷6 = _____	48÷6 = _____	30÷6 = _____
42÷6 = _____	36÷6 = _____	24÷6 = _____	54÷6 = _____

1-15	99	98	97	96	95	94	93	92	91	90	89	88	87	86	85
16-30	84	83	82	81	80	79	78	77	76	75	74	73	72	71	70

Division Drills (6s) Name: **Answer Key**

Fill in the blanks for each problem.

30÷6 = 5	12÷6 = 2	6÷6 = 1	54÷6 = 9
36÷6 = 6	60÷6 = 10	18÷6 = 3	42÷6 = 7
24÷6 = 4	48÷6 = 8	12÷6 = 2	18÷6 = 3
60÷6 = 10	48÷6 = 8	42÷6 = 7	6÷6 = 1
30÷6 = 5	54÷6 = 9	36÷6 = 6	24÷6 = 4
18÷6 = 3	24÷6 = 4	42÷6 = 7	60÷6 = 10
36÷6 = 6	54÷6 = 9	48÷6 = 8	6÷6 = 1
30÷6 = 5	12÷6 = 2	42÷6 = 7	18÷6 = 3
6÷6 = 1	12÷6 = 2	30÷6 = 5	36÷6 = 6
48÷6 = 8	54÷6 = 9	60÷6 = 10	24÷6 = 4
36÷6 = 6	54÷6 = 9	6÷6 = 1	12÷6 = 2
18÷6 = 3	42÷6 = 7	30÷6 = 5	48÷6 = 8
60÷6 = 10	24÷6 = 4	24÷6 = 4	60÷6 = 10
12÷6 = 2	42÷6 = 7	6÷6 = 1	30÷6 = 5
36÷6 = 6	54÷6 = 9	48÷6 = 8	18÷6 = 3
54÷6 = 9	6÷6 = 1	30÷6 = 5	48÷6 = 8
60÷6 = 10	12÷6 = 2	24÷6 = 4	18÷6 = 3
36÷6 = 6	42÷6 = 7	6÷6 = 1	36÷6 = 6
48÷6 = 8	42÷6 = 7	30÷6 = 5	54÷6 = 9
18÷6 = 3	60÷6 = 10	12÷6 = 2	24÷6 = 4
36÷6 = 6	18÷6 = 3	60÷6 = 10	24÷6 = 4
54÷6 = 9	12÷6 = 2	42÷6 = 7	6÷6 = 1
48÷6 = 8	30÷6 = 5	18÷6 = 3	6÷6 = 1
12÷6 = 2	60÷6 = 10	48÷6 = 8	30÷6 = 5
42÷6 = 7	36÷6 = 6	24÷6 = 4	54÷6 = 9

1-15	99	98	97	96	95	94	93	92	91	90	89	88	87	86	85
16-30	84	83	82	81	80	79	78	77	76	75	74	73	72	71	70

Division Drills (6s) Name:

Fill in the blanks for each problem.

60÷6 = _____	18÷6 = _____	6÷6 = _____	30÷6 = _____
24÷6 = _____	36÷6 = _____	12÷6 = _____	48÷6 = _____
54÷6 = _____	42÷6 = _____	54÷6 = _____	12÷6 = _____
6÷6 = _____	60÷6 = _____	24÷6 = _____	48÷6 = _____
36÷6 = _____	42÷6 = _____	30÷6 = _____	18÷6 = _____
30÷6 = _____	42÷6 = _____	24÷6 = _____	12÷6 = _____
48÷6 = _____	6÷6 = _____	36÷6 = _____	54÷6 = _____
60÷6 = _____	18÷6 = _____	30÷6 = _____	54÷6 = _____
48÷6 = _____	42÷6 = _____	36÷6 = _____	6÷6 = _____
12÷6 = _____	24÷6 = _____	18÷6 = _____	60÷6 = _____
48÷6 = _____	12÷6 = _____	54÷6 = _____	6÷6 = _____
30÷6 = _____	42÷6 = _____	60÷6 = _____	36÷6 = _____
24÷6 = _____	18÷6 = _____	42÷6 = _____	18÷6 = _____
48÷6 = _____	30÷6 = _____	60÷6 = _____	6÷6 = _____
24÷6 = _____	12÷6 = _____	36÷6 = _____	54÷6 = _____
42÷6 = _____	24÷6 = _____	60÷6 = _____	18÷6 = _____
12÷6 = _____	54÷6 = _____	30÷6 = _____	36÷6 = _____
48÷6 = _____	6÷6 = _____	54÷6 = _____	18÷6 = _____
30÷6 = _____	6÷6 = _____	36÷6 = _____	12÷6 = _____
60÷6 = _____	42÷6 = _____	24÷6 = _____	48÷6 = _____
42÷6 = _____	60÷6 = _____	48÷6 = _____	24÷6 = _____
6÷6 = _____	54÷6 = _____	18÷6 = _____	12÷6 = _____
36÷6 = _____	30÷6 = _____	30÷6 = _____	36÷6 = _____
12÷6 = _____	24÷6 = _____	60÷6 = _____	6÷6 = _____
54÷6 = _____	48÷6 = _____	42÷6 = _____	18÷6 = _____

1-15	99	98	97	96	95	94	93	92	91	90	89	88	87	86	85
16-30	84	83	82	81	80	79	78	77	76	75	74	73	72	71	70

Division Drills (6s) Name: **Answer Key**

Fill in the blanks for each problem.

60÷6 = 10	18÷6 = 3	6÷6 = 1	30÷6 = 5
24÷6 = 4	36÷6 = 6	12÷6 = 2	48÷6 = 8
54÷6 = 9	42÷6 = 7	54÷6 = 9	12÷6 = 2
6÷6 = 1	60÷6 = 10	24÷6 = 4	48÷6 = 8
36÷6 = 6	42÷6 = 7	30÷6 = 5	18÷6 = 3
30÷6 = 5	42÷6 = 7	24÷6 = 4	12÷6 = 2
48÷6 = 8	6÷6 = 1	36÷6 = 6	54÷6 = 9
60÷6 = 10	18÷6 = 3	30÷6 = 5	54÷6 = 9
48÷6 = 8	42÷6 = 7	36÷6 = 6	6÷6 = 1
12÷6 = 2	24÷6 = 4	18÷6 = 3	60÷6 = 10
48÷6 = 8	12÷6 = 2	54÷6 = 9	6÷6 = 1
30÷6 = 5	42÷6 = 7	60÷6 = 10	36÷6 = 6
24÷6 = 4	18÷6 = 3	42÷6 = 7	18÷6 = 3
48÷6 = 8	30÷6 = 5	60÷6 = 10	6÷6 = 1
24÷6 = 4	12÷6 = 2	36÷6 = 6	54÷6 = 9
42÷6 = 7	24÷6 = 4	60÷6 = 10	18÷6 = 3
12÷6 = 2	54÷6 = 9	30÷6 = 5	36÷6 = 6
48÷6 = 8	6÷6 = 1	54÷6 = 9	18÷6 = 3
30÷6 = 5	6÷6 = 1	36÷6 = 6	12÷6 = 2
60÷6 = 10	42÷6 = 7	24÷6 = 4	48÷6 = 8
42÷6 = 7	60÷6 = 10	48÷6 = 8	24÷6 = 4
6÷6 = 1	54÷6 = 9	18÷6 = 3	12÷6 = 2
36÷6 = 6	30÷6 = 5	30÷6 = 5	36÷6 = 6
12÷6 = 2	24÷6 = 4	60÷6 = 10	6÷6 = 1
54÷6 = 9	48÷6 = 8	42÷6 = 7	18÷6 = 3

1-15	99	98	97	96	95	94	93	92	91	90	89	88	87	86	85
16-30	84	83	82	81	80	79	78	77	76	75	74	73	72	71	70

Division Drills (6s) Name:

Fill in the blanks for each problem.

36÷6 = _____	54÷6 = _____	48÷6 = _____	24÷6 = _____
42÷6 = _____	18÷6 = _____	6÷6 = _____	12÷6 = _____
60÷6 = _____	30÷6 = _____	6÷6 = _____	24÷6 = _____
60÷6 = _____	18÷6 = _____	42÷6 = _____	12÷6 = _____
36÷6 = _____	48÷6 = _____	54÷6 = _____	30÷6 = _____
54÷6 = _____	42÷6 = _____	24÷6 = _____	48÷6 = _____
30÷6 = _____	6÷6 = _____	36÷6 = _____	60÷6 = _____
12÷6 = _____	18÷6 = _____	54÷6 = _____	30÷6 = _____
12÷6 = _____	60÷6 = _____	36÷6 = _____	42÷6 = _____
24÷6 = _____	18÷6 = _____	6÷6 = _____	48÷6 = _____
36÷6 = _____	60÷6 = _____	18÷6 = _____	42÷6 = _____
30÷6 = _____	48÷6 = _____	12÷6 = _____	54÷6 = _____
24÷6 = _____	6÷6 = _____	48÷6 = _____	18÷6 = _____
6÷6 = _____	24÷6 = _____	60÷6 = _____	54÷6 = _____
42÷6 = _____	36÷6 = _____	30÷6 = _____	12÷6 = _____
36÷6 = _____	30÷6 = _____	12÷6 = _____	48÷6 = _____
18÷6 = _____	54÷6 = _____	42÷6 = _____	6÷6 = _____
24÷6 = _____	60÷6 = _____	30÷6 = _____	42÷6 = _____
18÷6 = _____	48÷6 = _____	12÷6 = _____	24÷6 = _____
60÷6 = _____	36÷6 = _____	6÷6 = _____	54÷6 = _____
24÷6 = _____	6÷6 = _____	36÷6 = _____	12÷6 = _____
18÷6 = _____	48÷6 = _____	30÷6 = _____	60÷6 = _____
54÷6 = _____	42÷6 = _____	36÷6 = _____	48÷6 = _____
42÷6 = _____	24÷6 = _____	60÷6 = _____	12÷6 = _____
30÷6 = _____	18÷6 = _____	6÷6 = _____	54÷6 = _____

1-15	99	98	97	96	95	94	93	92	91	90	89	88	87	86	85
16-30	84	83	82	81	80	79	78	77	76	75	74	73	72	71	70

Division Drills (6s) Name: **Answer Key**

Fill in the blanks for each problem.

36÷6 = 6	54÷6 = 9	48÷6 = 8	24÷6 = 4
42÷6 = 7	18÷6 = 3	6÷6 = 1	12÷6 = 2
60÷6 = 10	30÷6 = 5	6÷6 = 1	24÷6 = 4
60÷6 = 10	18÷6 = 3	42÷6 = 7	12÷6 = 2
36÷6 = 6	48÷6 = 8	54÷6 = 9	30÷6 = 5
54÷6 = 9	42÷6 = 7	24÷6 = 4	48÷6 = 8
30÷6 = 5	6÷6 = 1	36÷6 = 6	60÷6 = 10
12÷6 = 2	18÷6 = 3	54÷6 = 9	30÷6 = 5
12÷6 = 2	60÷6 = 10	36÷6 = 6	42÷6 = 7
24÷6 = 4	18÷6 = 3	6÷6 = 1	48÷6 = 8
36÷6 = 6	60÷6 = 10	18÷6 = 3	42÷6 = 7
30÷6 = 5	48÷6 = 8	12÷6 = 2	54÷6 = 9
24÷6 = 4	6÷6 = 1	48÷6 = 8	18÷6 = 3
6÷6 = 1	24÷6 = 4	60÷6 = 10	54÷6 = 9
42÷6 = 7	36÷6 = 6	30÷6 = 5	12÷6 = 2
36÷6 = 6	30÷6 = 5	12÷6 = 2	48÷6 = 8
18÷6 = 3	54÷6 = 9	42÷6 = 7	6÷6 = 1
24÷6 = 4	60÷6 = 10	30÷6 = 5	42÷6 = 7
18÷6 = 3	48÷6 = 8	12÷6 = 2	24÷6 = 4
60÷6 = 10	36÷6 = 6	6÷6 = 1	54÷6 = 9
24÷6 = 4	6÷6 = 1	36÷6 = 6	12÷6 = 2
18÷6 = 3	48÷6 = 8	30÷6 = 5	60÷6 = 10
54÷6 = 9	42÷6 = 7	36÷6 = 6	48÷6 = 8
42÷6 = 7	24÷6 = 4	60÷6 = 10	12÷6 = 2
30÷6 = 5	18÷6 = 3	6÷6 = 1	54÷6 = 9

1-15	99	98	97	96	95	94	93	92	91	90	89	88	87	86	85
16-30	84	83	82	81	80	79	78	77	76	75	74	73	72	71	70

Division Drills (6s) Name:

Fill in the blanks for each problem.

6÷6 = _____	24÷6 = _____	54÷6 = _____	48÷6 = _____
18÷6 = _____	30÷6 = _____	42÷6 = _____	60÷6 = _____
36÷6 = _____	12÷6 = _____	36÷6 = _____	60÷6 = _____
54÷6 = _____	6÷6 = _____	48÷6 = _____	42÷6 = _____
12÷6 = _____	24÷6 = _____	30÷6 = _____	18÷6 = _____
12÷6 = _____	48÷6 = _____	18÷6 = _____	42÷6 = _____
36÷6 = _____	30÷6 = _____	24÷6 = _____	54÷6 = _____
60÷6 = _____	6÷6 = _____	30÷6 = _____	12÷6 = _____
60÷6 = _____	36÷6 = _____	6÷6 = _____	24÷6 = _____
48÷6 = _____	42÷6 = _____	54÷6 = _____	18÷6 = _____
12÷6 = _____	24÷6 = _____	48÷6 = _____	60÷6 = _____
36÷6 = _____	54÷6 = _____	6÷6 = _____	42÷6 = _____
18÷6 = _____	30÷6 = _____	54÷6 = _____	36÷6 = _____
18÷6 = _____	30÷6 = _____	24÷6 = _____	6÷6 = _____
12÷6 = _____	48÷6 = _____	42÷6 = _____	60÷6 = _____
12÷6 = _____	18÷6 = _____	54÷6 = _____	36÷6 = _____
48÷6 = _____	30÷6 = _____	60÷6 = _____	6÷6 = _____
42÷6 = _____	24÷6 = _____	18÷6 = _____	48÷6 = _____
12÷6 = _____	6÷6 = _____	42÷6 = _____	24÷6 = _____
60÷6 = _____	30÷6 = _____	36÷6 = _____	54÷6 = _____
48÷6 = _____	54÷6 = _____	18÷6 = _____	60÷6 = _____
30÷6 = _____	24÷6 = _____	12÷6 = _____	36÷6 = _____
42÷6 = _____	6÷6 = _____	24÷6 = _____	12÷6 = _____
36÷6 = _____	18÷6 = _____	30÷6 = _____	48÷6 = _____
6÷6 = _____	54÷6 = _____	42÷6 = _____	60÷6 = _____

1-15	99	98	97	96	95	94	93	92	91	90	89	88	87	86	85
16-30	84	83	82	81	80	79	78	77	76	75	74	73	72	71	70

Division Drills (6s) Name: **Answer Key**

Fill in the blanks for each problem.

6÷6 = 1	24÷6 = 4	54÷6 = 9	48÷6 = 8
18÷6 = 3	30÷6 = 5	42÷6 = 7	60÷6 = 10
36÷6 = 6	12÷6 = 2	36÷6 = 6	60÷6 = 10
54÷6 = 9	6÷6 = 1	48÷6 = 8	42÷6 = 7
12÷6 = 2	24÷6 = 4	30÷6 = 5	18÷6 = 3
12÷6 = 2	48÷6 = 8	18÷6 = 3	42÷6 = 7
36÷6 = 6	30÷6 = 5	24÷6 = 4	54÷6 = 9
60÷6 = 10	6÷6 = 1	30÷6 = 5	12÷6 = 2
60÷6 = 10	36÷6 = 6	6÷6 = 1	24÷6 = 4
48÷6 = 8	42÷6 = 7	54÷6 = 9	18÷6 = 3
12÷6 = 2	24÷6 = 4	48÷6 = 8	60÷6 = 10
36÷6 = 6	54÷6 = 9	6÷6 = 1	42÷6 = 7
18÷6 = 3	30÷6 = 5	54÷6 = 9	36÷6 = 6
18÷6 = 3	30÷6 = 5	24÷6 = 4	6÷6 = 1
12÷6 = 2	48÷6 = 8	42÷6 = 7	60÷6 = 10
12÷6 = 2	18÷6 = 3	54÷6 = 9	36÷6 = 6
48÷6 = 8	30÷6 = 5	60÷6 = 10	6÷6 = 1
42÷6 = 7	24÷6 = 4	18÷6 = 3	48÷6 = 8
12÷6 = 2	6÷6 = 1	42÷6 = 7	24÷6 = 4
60÷6 = 10	30÷6 = 5	36÷6 = 6	54÷6 = 9
48÷6 = 8	54÷6 = 9	18÷6 = 3	60÷6 = 10
30÷6 = 5	24÷6 = 4	12÷6 = 2	36÷6 = 6
42÷6 = 7	6÷6 = 1	24÷6 = 4	12÷6 = 2
36÷6 = 6	18÷6 = 3	30÷6 = 5	48÷6 = 8
6÷6 = 1	54÷6 = 9	42÷6 = 7	60÷6 = 10

1-15	99	98	97	96	95	94	93	92	91	90	89	88	87	86	85
16-30	84	83	82	81	80	79	78	77	76	75	74	73	72	71	70

Division Drills (6s) Name:

Fill in the blanks for each problem.

6÷6 = _____	12÷6 = _____	30÷6 = _____	24÷6 = _____
60÷6 = _____	48÷6 = _____	42÷6 = _____	54÷6 = _____
36÷6 = _____	18÷6 = _____	24÷6 = _____	12÷6 = _____
54÷6 = _____	36÷6 = _____	30÷6 = _____	60÷6 = _____
18÷6 = _____	6÷6 = _____	42÷6 = _____	48÷6 = _____
6÷6 = _____	24÷6 = _____	18÷6 = _____	30÷6 = _____
42÷6 = _____	12÷6 = _____	60÷6 = _____	54÷6 = _____
36÷6 = _____	48÷6 = _____	12÷6 = _____	30÷6 = _____
18÷6 = _____	24÷6 = _____	60÷6 = _____	48÷6 = _____
36÷6 = _____	42÷6 = _____	54÷6 = _____	6÷6 = _____
24÷6 = _____	30÷6 = _____	18÷6 = _____	6÷6 = _____
48÷6 = _____	36÷6 = _____	54÷6 = _____	60÷6 = _____
12÷6 = _____	42÷6 = _____	12÷6 = _____	42÷6 = _____
18÷6 = _____	30÷6 = _____	6÷6 = _____	36÷6 = _____
54÷6 = _____	24÷6 = _____	60÷6 = _____	48÷6 = _____
42÷6 = _____	60÷6 = _____	36÷6 = _____	54÷6 = _____
18÷6 = _____	24÷6 = _____	30÷6 = _____	6÷6 = _____
48÷6 = _____	12÷6 = _____	60÷6 = _____	18÷6 = _____
24÷6 = _____	48÷6 = _____	12÷6 = _____	6÷6 = _____
36÷6 = _____	42÷6 = _____	54÷6 = _____	30÷6 = _____
54÷6 = _____	24÷6 = _____	12÷6 = _____	30÷6 = _____
36÷6 = _____	18÷6 = _____	48÷6 = _____	60÷6 = _____
42÷6 = _____	6÷6 = _____	30÷6 = _____	48÷6 = _____
18÷6 = _____	6÷6 = _____	36÷6 = _____	12÷6 = _____
54÷6 = _____	42÷6 = _____	60÷6 = _____	24÷6 = _____

1-15	99	98	97	96	95	94	93	92	91	90	89	88	87	86	85
16-30	84	83	82	81	80	79	78	77	76	75	74	73	72	71	70

Division Drills (6s) Name: **Answer Key**

Fill in the blanks for each problem.

6÷6 = 1	12÷6 = 2	30÷6 = 5	24÷6 = 4
60÷6 = 10	48÷6 = 8	42÷6 = 7	54÷6 = 9
36÷6 = 6	18÷6 = 3	24÷6 = 4	12÷6 = 2
54÷6 = 9	36÷6 = 6	30÷6 = 5	60÷6 = 10
18÷6 = 3	6÷6 = 1	42÷6 = 7	48÷6 = 8
6÷6 = 1	24÷6 = 4	18÷6 = 3	30÷6 = 5
42÷6 = 7	12÷6 = 2	60÷6 = 10	54÷6 = 9
36÷6 = 6	48÷6 = 8	12÷6 = 2	30÷6 = 5
18÷6 = 3	24÷6 = 4	60÷6 = 10	48÷6 = 8
36÷6 = 6	42÷6 = 7	54÷6 = 9	6÷6 = 1
24÷6 = 4	30÷6 = 5	18÷6 = 3	6÷6 = 1
48÷6 = 8	36÷6 = 6	54÷6 = 9	60÷6 = 10
12÷6 = 2	42÷6 = 7	12÷6 = 2	42÷6 = 7
18÷6 = 3	30÷6 = 5	6÷6 = 1	36÷6 = 6
54÷6 = 9	24÷6 = 4	60÷6 = 10	48÷6 = 8
42÷6 = 7	60÷6 = 10	36÷6 = 6	54÷6 = 9
18÷6 = 3	24÷6 = 4	30÷6 = 5	6÷6 = 1
48÷6 = 8	12÷6 = 2	60÷6 = 10	18÷6 = 3
24÷6 = 4	48÷6 = 8	12÷6 = 2	6÷6 = 1
36÷6 = 6	42÷6 = 7	54÷6 = 9	30÷6 = 5
54÷6 = 9	24÷6 = 4	12÷6 = 2	30÷6 = 5
36÷6 = 6	18÷6 = 3	48÷6 = 8	60÷6 = 10
42÷6 = 7	6÷6 = 1	30÷6 = 5	48÷6 = 8
18÷6 = 3	6÷6 = 1	36÷6 = 6	12÷6 = 2
54÷6 = 9	42÷6 = 7	60÷6 = 10	24÷6 = 4

1-15	99	98	97	96	95	94	93	92	91	90	89	88	87	86	85
16-30	84	83	82	81	80	79	78	77	76	75	74	73	72	71	70

Division Drills (6s) Name:

Fill in the blanks for each problem.

30÷6 = _____	36÷6 = _____	18÷6 = _____	6÷6 = _____
54÷6 = _____	12÷6 = _____	60÷6 = _____	48÷6 = _____
24÷6 = _____	42÷6 = _____	54÷6 = _____	6÷6 = _____
48÷6 = _____	18÷6 = _____	12÷6 = _____	42÷6 = _____
60÷6 = _____	36÷6 = _____	24÷6 = _____	30÷6 = _____
12÷6 = _____	30÷6 = _____	48÷6 = _____	6÷6 = _____
54÷6 = _____	24÷6 = _____	42÷6 = _____	36÷6 = _____
60÷6 = _____	18÷6 = _____	18÷6 = _____	12÷6 = _____
60÷6 = _____	48÷6 = _____	30÷6 = _____	36÷6 = _____
24÷6 = _____	6÷6 = _____	54÷6 = _____	42÷6 = _____
12÷6 = _____	24÷6 = _____	60÷6 = _____	36÷6 = _____
42÷6 = _____	30÷6 = _____	18÷6 = _____	54÷6 = _____
6÷6 = _____	48÷6 = _____	48÷6 = _____	54÷6 = _____
30÷6 = _____	42÷6 = _____	60÷6 = _____	36÷6 = _____
24÷6 = _____	18÷6 = _____	6÷6 = _____	12÷6 = _____
12÷6 = _____	42÷6 = _____	54÷6 = _____	6÷6 = _____
18÷6 = _____	48÷6 = _____	24÷6 = _____	60÷6 = _____
30÷6 = _____	36÷6 = _____	30÷6 = _____	36÷6 = _____
54÷6 = _____	12÷6 = _____	6÷6 = _____	42÷6 = _____
24÷6 = _____	48÷6 = _____	60÷6 = _____	18÷6 = _____
12÷6 = _____	42÷6 = _____	24÷6 = _____	6÷6 = _____
48÷6 = _____	36÷6 = _____	60÷6 = _____	18÷6 = _____
30÷6 = _____	54÷6 = _____	54÷6 = _____	48÷6 = _____
42÷6 = _____	24÷6 = _____	36÷6 = _____	18÷6 = _____
60÷6 = _____	12÷6 = _____	6÷6 = _____	30÷6 = _____

1-15	99	98	97	96	95	94	93	92	91	90	89	88	87	86	85
16-30	84	83	82	81	80	79	78	77	76	75	74	73	72	71	70

Division Drills (6s) Name: **Answer Key**

Fill in the blanks for each problem.

30÷6 = 5	36÷6 = 6	18÷6 = 3	6÷6 = 1
54÷6 = 9	12÷6 = 2	60÷6 = 10	48÷6 = 8
24÷6 = 4	42÷6 = 7	54÷6 = 9	6÷6 = 1
48÷6 = 8	18÷6 = 3	12÷6 = 2	42÷6 = 7
60÷6 = 10	36÷6 = 6	24÷6 = 4	30÷6 = 5
12÷6 = 2	30÷6 = 5	48÷6 = 8	6÷6 = 1
54÷6 = 9	24÷6 = 4	42÷6 = 7	36÷6 = 6
60÷6 = 10	18÷6 = 3	18÷6 = 3	12÷6 = 2
60÷6 = 10	48÷6 = 8	30÷6 = 5	36÷6 = 6
24÷6 = 4	6÷6 = 1	54÷6 = 9	42÷6 = 7
12÷6 = 2	24÷6 = 4	60÷6 = 10	36÷6 = 6
42÷6 = 7	30÷6 = 5	18÷6 = 3	54÷6 = 9
6÷6 = 1	48÷6 = 8	48÷6 = 8	54÷6 = 9
30÷6 = 5	42÷6 = 7	60÷6 = 10	36÷6 = 6
24÷6 = 4	18÷6 = 3	6÷6 = 1	12÷6 = 2
12÷6 = 2	42÷6 = 7	54÷6 = 9	6÷6 = 1
18÷6 = 3	48÷6 = 8	24÷6 = 4	60÷6 = 10
30÷6 = 5	36÷6 = 6	30÷6 = 5	36÷6 = 6
54÷6 = 9	12÷6 = 2	6÷6 = 1	42÷6 = 7
24÷6 = 4	48÷6 = 8	60÷6 = 10	18÷6 = 3
12÷6 = 2	42÷6 = 7	24÷6 = 4	6÷6 = 1
48÷6 = 8	36÷6 = 6	60÷6 = 10	18÷6 = 3
30÷6 = 5	54÷6 = 9	54÷6 = 9	48÷6 = 8
42÷6 = 7	24÷6 = 4	36÷6 = 6	18÷6 = 3
60÷6 = 10	12÷6 = 2	6÷6 = 1	30÷6 = 5

1-15	99	98	97	96	95	94	93	92	91	90	89	88	87	86	85
16-30	84	83	82	81	80	79	78	77	76	75	74	73	72	71	70

Division Drills (6s) Name:

Fill in the blanks for each problem.

6÷6 = _____	54÷6 = _____	30÷6 = _____	60÷6 = _____
42÷6 = _____	24÷6 = _____	48÷6 = _____	18÷6 = _____
12÷6 = _____	36÷6 = _____	24÷6 = _____	18÷6 = _____
54÷6 = _____	48÷6 = _____	36÷6 = _____	42÷6 = _____
12÷6 = _____	6÷6 = _____	60÷6 = _____	30÷6 = _____
48÷6 = _____	12÷6 = _____	54÷6 = _____	60÷6 = _____
6÷6 = _____	42÷6 = _____	30÷6 = _____	24÷6 = _____
36÷6 = _____	18÷6 = _____	12÷6 = _____	42÷6 = _____
48÷6 = _____	30÷6 = _____	6÷6 = _____	36÷6 = _____
54÷6 = _____	60÷6 = _____	24÷6 = _____	18÷6 = _____
48÷6 = _____	18÷6 = _____	42÷6 = _____	54÷6 = _____
12÷6 = _____	24÷6 = _____	60÷6 = _____	30÷6 = _____
36÷6 = _____	6÷6 = _____	42÷6 = _____	24÷6 = _____
54÷6 = _____	6÷6 = _____	36÷6 = _____	60÷6 = _____
48÷6 = _____	12÷6 = _____	30÷6 = _____	18÷6 = _____
60÷6 = _____	36÷6 = _____	12÷6 = _____	42÷6 = _____
54÷6 = _____	48÷6 = _____	24÷6 = _____	18÷6 = _____
6÷6 = _____	30÷6 = _____	36÷6 = _____	12÷6 = _____
60÷6 = _____	30÷6 = _____	54÷6 = _____	18÷6 = _____
6÷6 = _____	48÷6 = _____	24÷6 = _____	42÷6 = _____
30÷6 = _____	6÷6 = _____	18÷6 = _____	24÷6 = _____
60÷6 = _____	42÷6 = _____	54÷6 = _____	12÷6 = _____
48÷6 = _____	36÷6 = _____	18÷6 = _____	30÷6 = _____
36÷6 = _____	48÷6 = _____	42÷6 = _____	12÷6 = _____
54÷6 = _____	60÷6 = _____	6÷6 = _____	24÷6 = _____

1-15	99	98	97	96	95	94	93	92	91	90	89	88	87	86	85
16-30	84	83	82	81	80	79	78	77	76	75	74	73	72	71	70

Division Drills (6s) Name: **Answer Key**

Fill in the blanks for each problem.

6÷6 = 1	54÷6 = 9	30÷6 = 5	60÷6 = 10
42÷6 = 7	24÷6 = 4	48÷6 = 8	18÷6 = 3
12÷6 = 2	36÷6 = 6	24÷6 = 4	18÷6 = 3
54÷6 = 9	48÷6 = 8	36÷6 = 6	42÷6 = 7
12÷6 = 2	6÷6 = 1	60÷6 = 10	30÷6 = 5
48÷6 = 8	12÷6 = 2	54÷6 = 9	60÷6 = 10
6÷6 = 1	42÷6 = 7	30÷6 = 5	24÷6 = 4
36÷6 = 6	18÷6 = 3	12÷6 = 2	42÷6 = 7
48÷6 = 8	30÷6 = 5	6÷6 = 1	36÷6 = 6
54÷6 = 9	60÷6 = 10	24÷6 = 4	18÷6 = 3
48÷6 = 8	18÷6 = 3	42÷6 = 7	54÷6 = 9
12÷6 = 2	24÷6 = 4	60÷6 = 10	30÷6 = 5
36÷6 = 6	6÷6 = 1	42÷6 = 7	24÷6 = 4
54÷6 = 9	6÷6 = 1	36÷6 = 6	60÷6 = 10
48÷6 = 8	12÷6 = 2	30÷6 = 5	18÷6 = 3
60÷6 = 10	36÷6 = 6	12÷6 = 2	42÷6 = 7
54÷6 = 9	48÷6 = 8	24÷6 = 4	18÷6 = 3
6÷6 = 1	30÷6 = 5	36÷6 = 6	12÷6 = 2
60÷6 = 10	30÷6 = 5	54÷6 = 9	18÷6 = 3
6÷6 = 1	48÷6 = 8	24÷6 = 4	42÷6 = 7
30÷6 = 5	6÷6 = 1	18÷6 = 3	24÷6 = 4
60÷6 = 10	42÷6 = 7	54÷6 = 9	12÷6 = 2
48÷6 = 8	36÷6 = 6	18÷6 = 3	30÷6 = 5
36÷6 = 6	48÷6 = 8	42÷6 = 7	12÷6 = 2
54÷6 = 9	60÷6 = 10	6÷6 = 1	24÷6 = 4

1-15	99	98	97	96	95	94	93	92	91	90	89	88	87	86	85
16-30	84	83	82	81	80	79	78	77	76	75	74	73	72	71	70