Dividing with a Numberline

Name:

**Use the numberline to solve each problem. The first is marked for you.**

**1)**

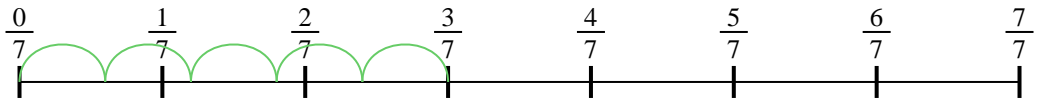

$\frac{3}{7} \div 5$

**2)**

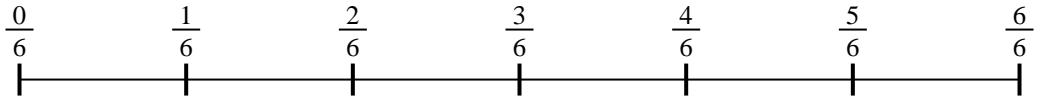

$\frac{2}{6} \div 3$

**3)**

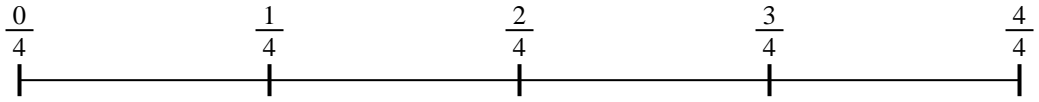

$\frac{2}{4} \div 4$

**4)**

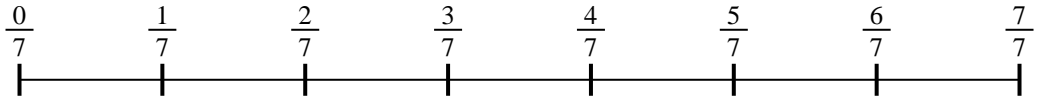

$\frac{2}{7} \div 5$

**5)**

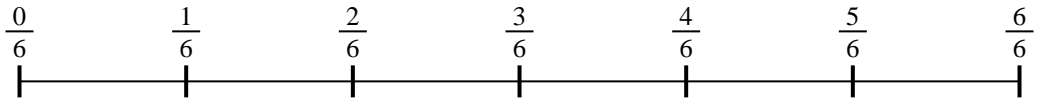

$\frac{4}{6} \div 5$

**6)**

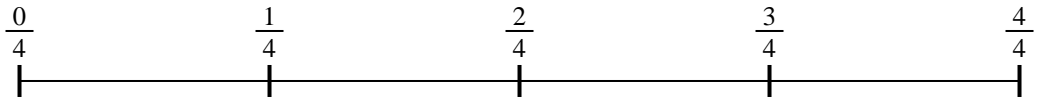

$\frac{2}{4} \div 6$

**7)**

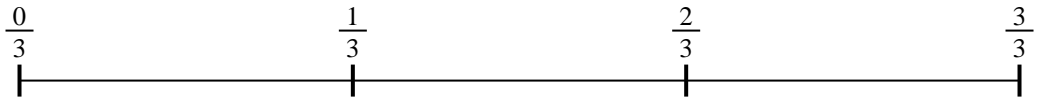

$\frac{2}{3} \div 2$

**8)**

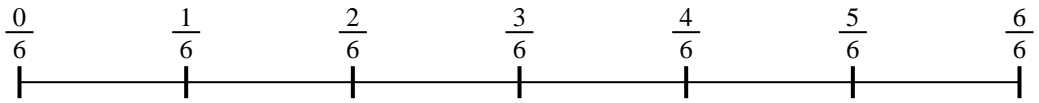

$\frac{5}{6} \div 6$

**9)**

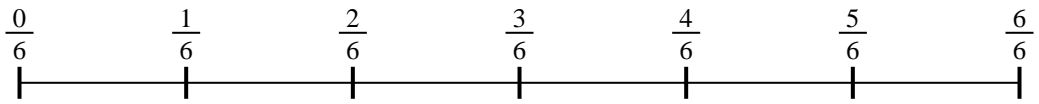

$\frac{4}{6} \div 6$

**Answers**

1. _____
2. _____
3. _____
4. _____
5. _____
6. _____
7. _____
8. _____
9. _____



| 1-9 | 89 | 78 | 67 | 56 | 44 | 33 | 22 | 11 | 0 |
|---|---|---|---|---|---|---|---|---|---|

Dividing with a Numberline

Name: **Answer Key**

**Use the numberline to solve each problem. The first is marked for you.**

**1)**

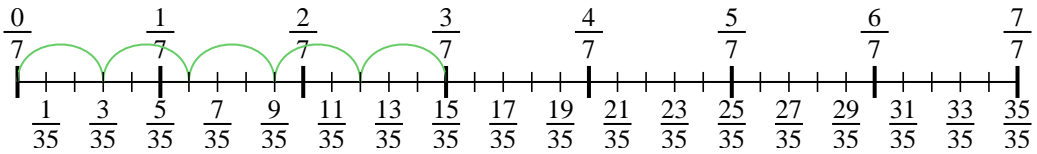

$\frac{3}{7} \div 5$

**2)**

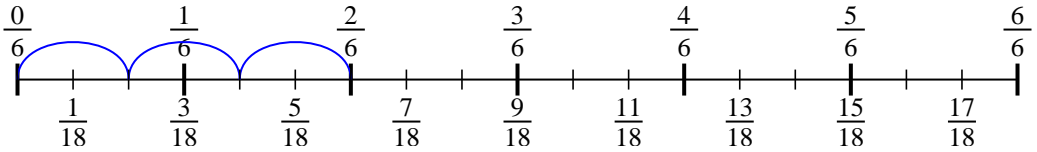

$\frac{2}{6} \div 3$

**3)**

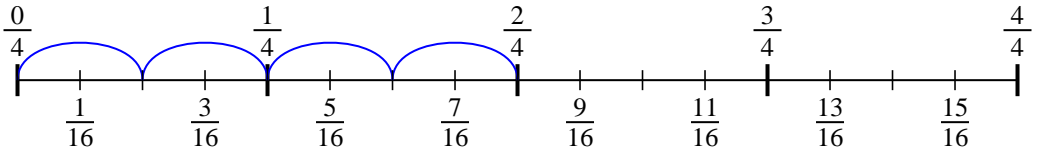

$\frac{2}{4} \div 4$

**4)**

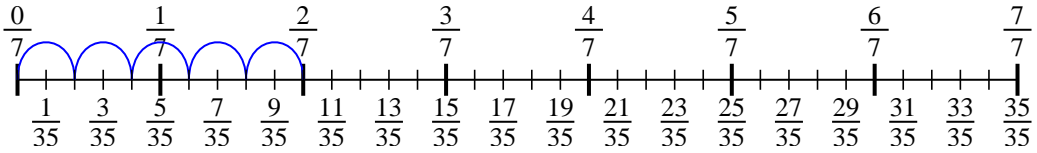

$\frac{2}{7} \div 5$

**5)**

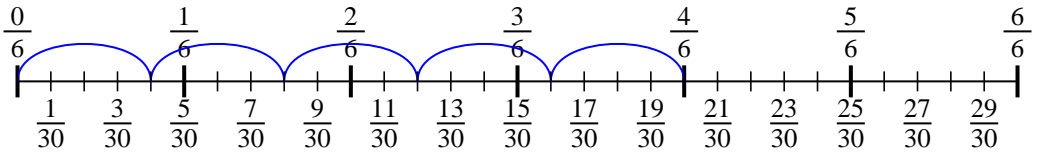

$\frac{4}{6} \div 5$

**6)**

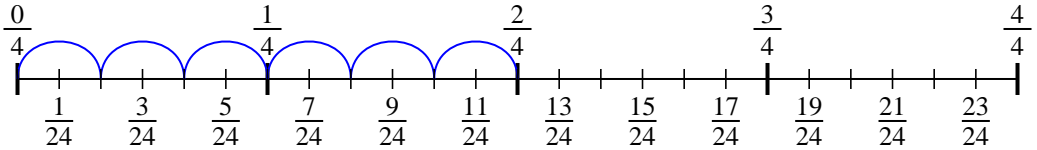

$\frac{2}{4} \div 6$

**7)**

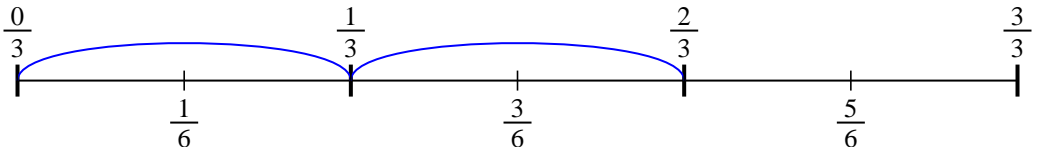

$\frac{2}{3} \div 2$

**8)**

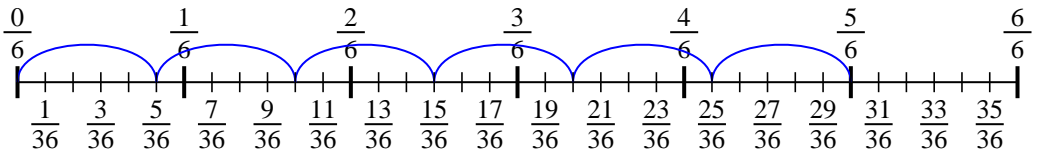

$\frac{5}{6} \div 6$

**9)**

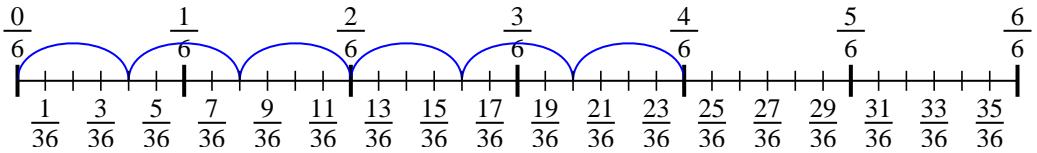

$\frac{4}{6} \div 6$

## Answers

1. $\frac{3}{35}$
2. $\frac{2}{18}$
3. $\frac{2}{16}$
4. $\frac{2}{35}$
5. $\frac{4}{30}$
6. $\frac{2}{24}$
7. $\frac{2}{6}$
8. $\frac{5}{36}$
9. $\frac{4}{36}$



| 1-9 | 89 | 78 | 67 | 56 | 44 | 33 | 22 | 11 | 0 |
|---|---|---|---|---|---|---|---|---|---|

Dividing with a Numberline

Name:

**Use the numberline to solve each problem. The first is marked for you.**

| | | | |
|---|---|---|---|
| $^{2}/_{18}$ | $^{2}/_{24}$ | $^{5}/_{36}$ | $^{2}/_{16}$ |
| $^{4}/_{36}$ | $^{3}/_{35}$ | $^{2}/_{35}$ | $^{4}/_{30}$ |
| $^{2}/_{6}$ | | | |

**1)**

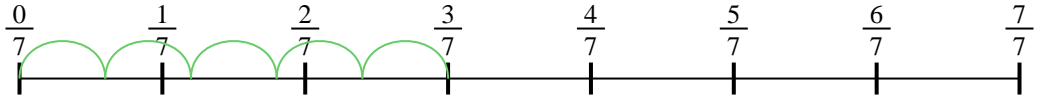

$^{3}/_{7} \div 5$

**2)**

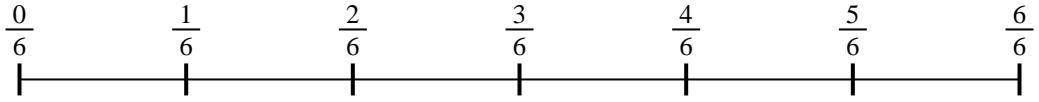

$^{2}/_{6} \div 3$

**3)**

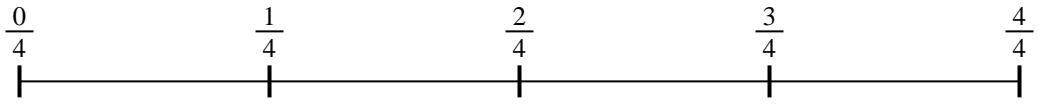

$^{2}/_{4} \div 4$

**4)**

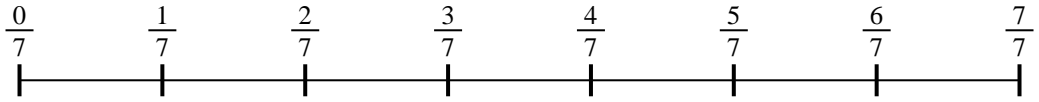

$^{2}/_{7} \div 5$

**5)**

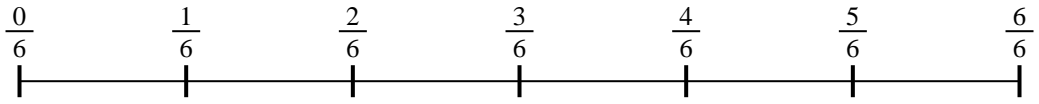

$^{4}/_{6} \div 5$

**6)**

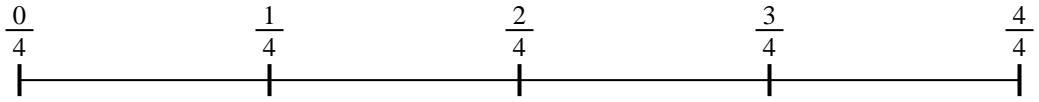

$^{2}/_{4} \div 6$

**7)**

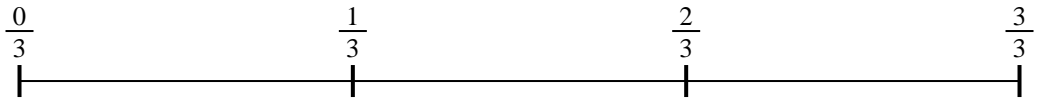

$^{2}/_{3} \div 2$

**8)**

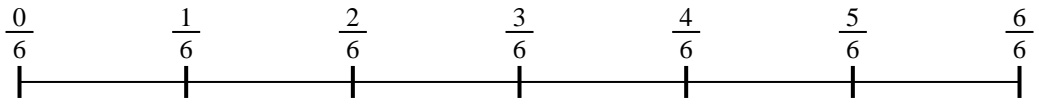

$^{5}/_{6} \div 6$

**9)**

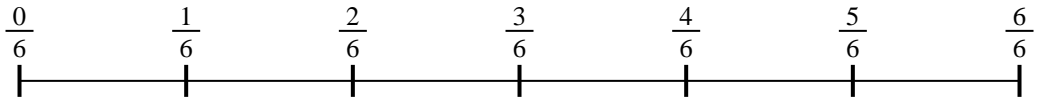

$^{4}/_{6} \div 6$

**Answers**

1. _____
2. _____
3. _____
4. _____
5. _____
6. _____
7. _____
8. _____
9. _____



| 1-9 | 89 | 78 | 67 | 56 | 44 | 33 | 22 | 11 | 0 |
|---|---|---|---|---|---|---|---|---|---|