Use the array provided to solve each problem.

1)

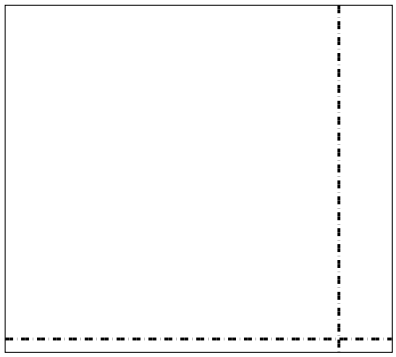

$52 \times 58 =$

2)

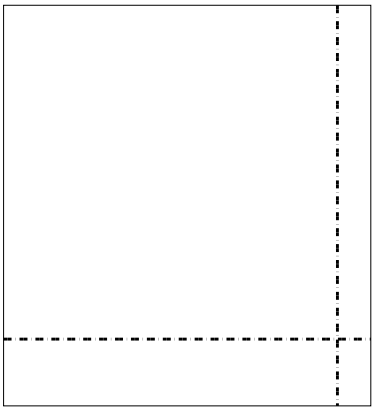

$36 \times 33 =$

3)

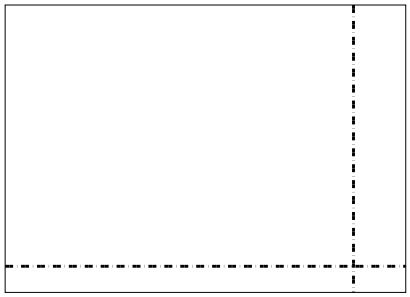

$33 \times 46 =$

4)

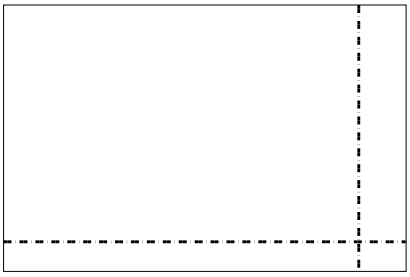

$45 \times 68 =$

5)

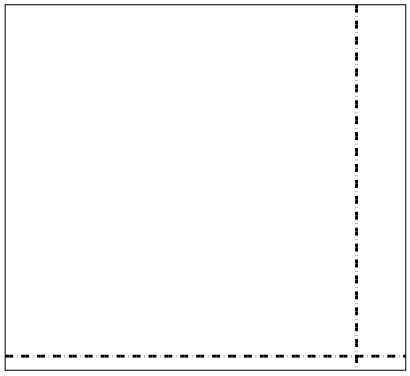

$52 \times 57 =$

6)

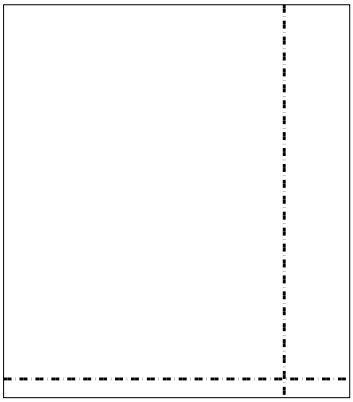

$42 \times 37 =$

Answers

1. _____
2. _____
3. _____
4. _____
5. _____
6. _____

1-6	83	67	50	33	17	0

Multiplying Using Arrays

Name: **Answer Key**

Use the array provided to solve each problem.

1)

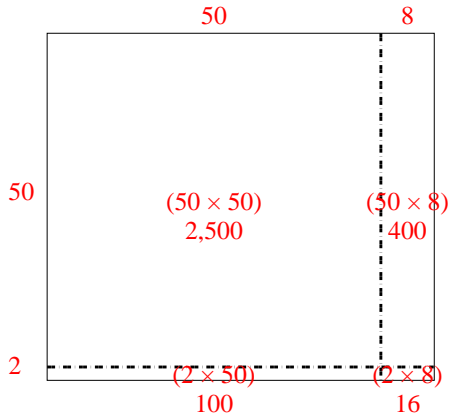

52×58 =

2)

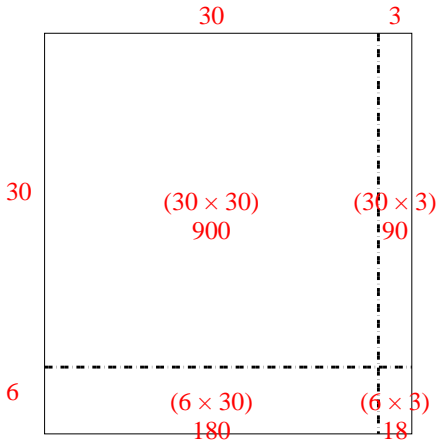

36×33 =

3)

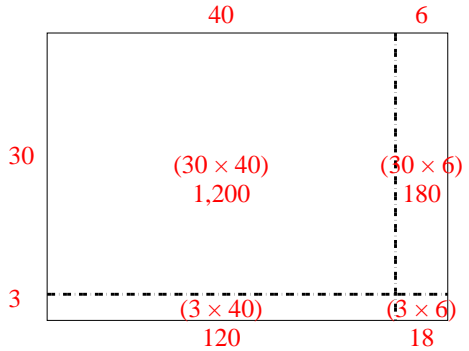

33×46 =

4)

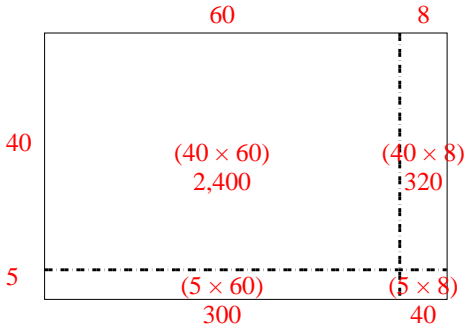

45×68 =

5)

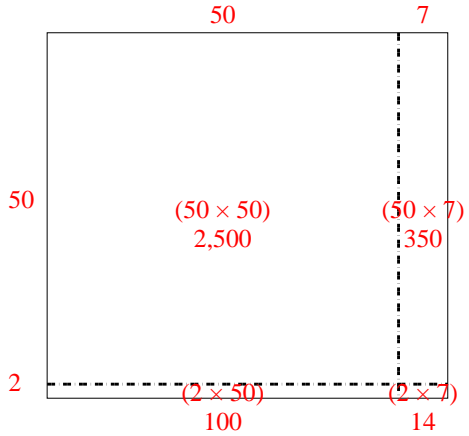

52×57 =

6)

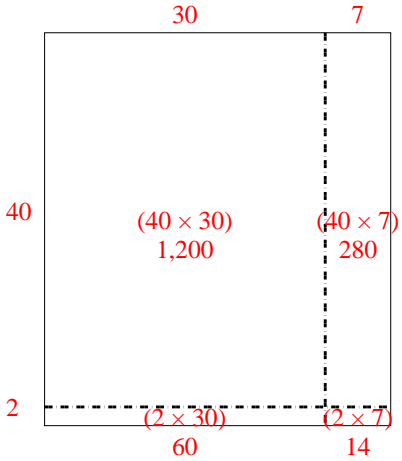

42×37 =

Answers

1. **3,016**
2. **1,188**
3. **1,518**
4. **3,060**
5. **2,964**
6. **1,554**

1-6	83	67	50	33	17	0