Identifying Shapes

Name:

Determine if the figure shown is a 'Triangle', 'Square', 'Rectangle', 'Hexagon' or 'Other'.

1)

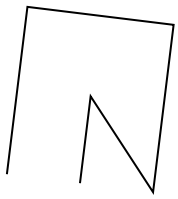

2)

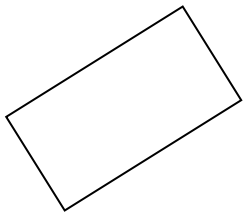

3)

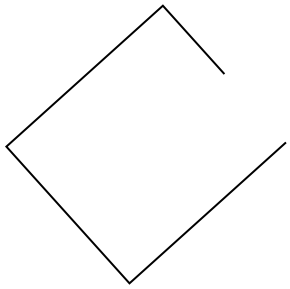

4)

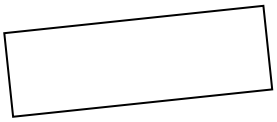

5)

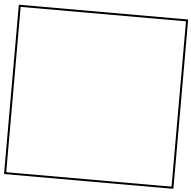

6)

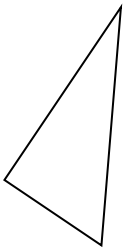

7)

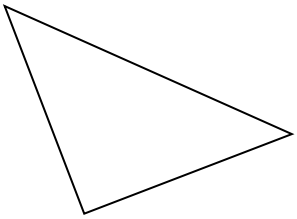

8)

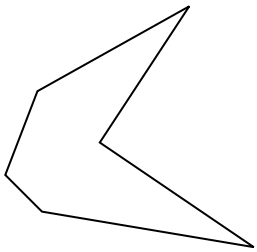

9)

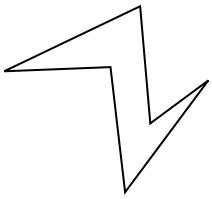

10)

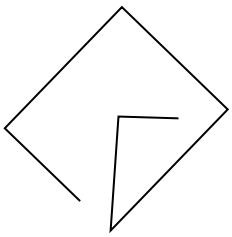

11)

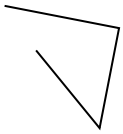

12)

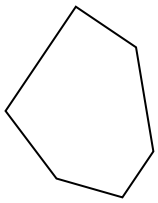

13)

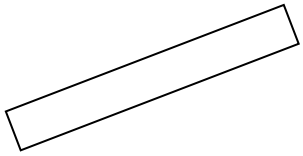

14)

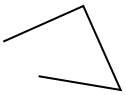

15)

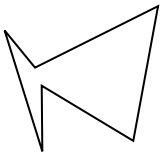

Answers

1. _____
2. _____
3. _____
4. _____
5. _____
6. _____
7. _____
8. _____
9. _____
10. _____
11. _____
12. _____
13. _____
14. _____
15. _____

1-10	93	87	80	73	67	60	53	47	40	33
11-15	27	20	13	7	0					

Identifying Shapes

Name: **Answer Key**

Determine if the figure shown is a 'Triangle', 'Square', 'Rectangle', 'Hexagon' or 'Other'.

1)

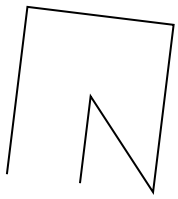

2)

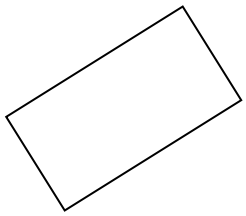

3)

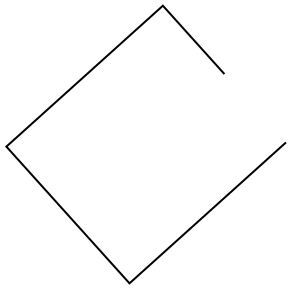

4)

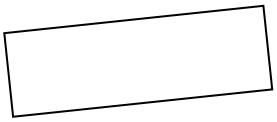

5)

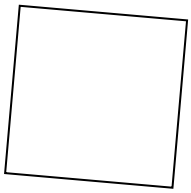

6)

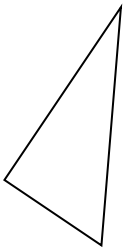

7)

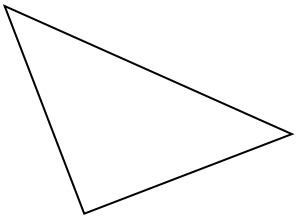

8)

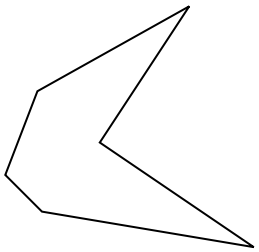

9)

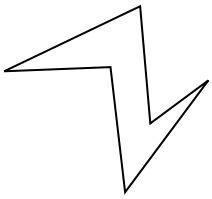

10)

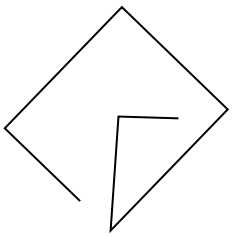

11)

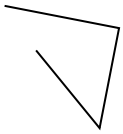

12)

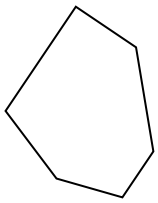

13)

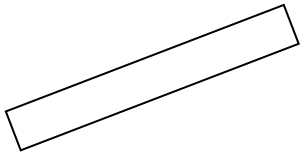

14)

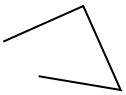

15)

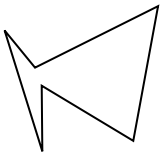

Answers

1. other
2. rectangle
3. other
4. rectangle
5. square
6. triangle
7. triangle
8. hexagon
9. hexagon
10. other
11. other
12. hexagon
13. rectangle
14. other
15. hexagon

1-10	93	87	80	73	67	60	53	47	40	33
11-15	27	20	13	7	0					