Identifying Irregular Shapes Name:

Identify the type of shape shown.

1) 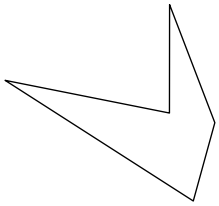

2) 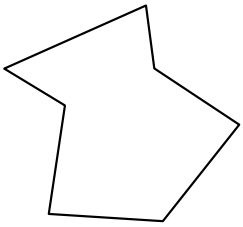

3) 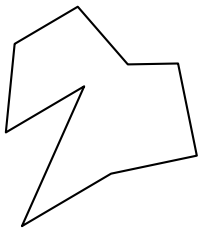

4) 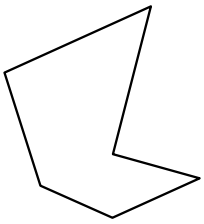

5) 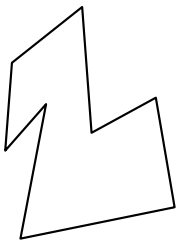

6) 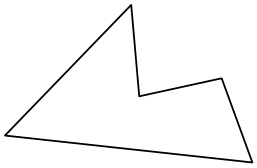

7) 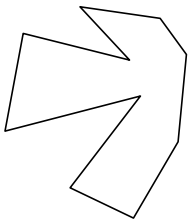

8) 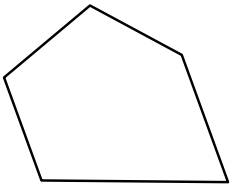

9) 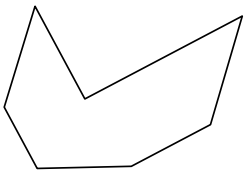

10) 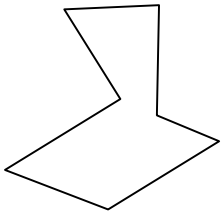

11) 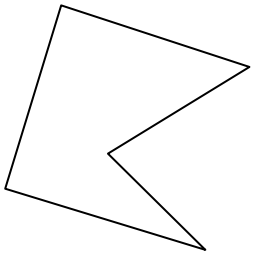

12) 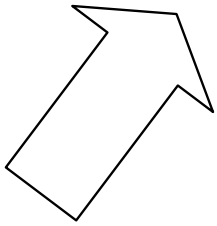

13) 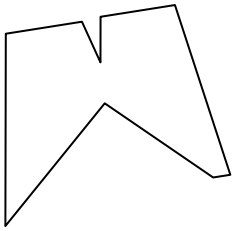

14) 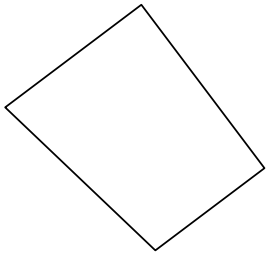

15) 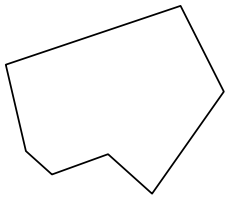

16) 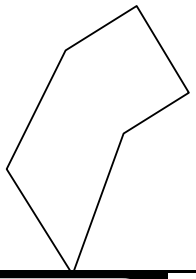

17) 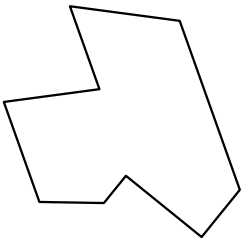

18) 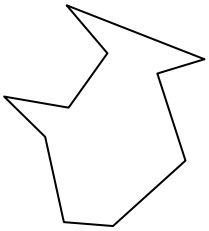

Answers

1. _____
2. _____
3. _____
4. _____
5. _____
6. _____
7. _____
8. _____
9. _____
10. _____
11. _____
12. _____
13. _____
14. _____
15. _____
16. _____
17. _____
18. _____
19. _____
20. _____
21.

1-10	93	87	80	73	67	60	53	47	40	33
11-15	27	20	13	7	0					

Identifying Irregular Shapes

Name: **Answer Key**

Identify the type of shape shown.

1) 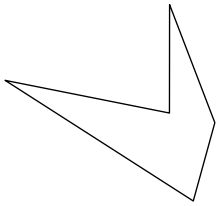

2) 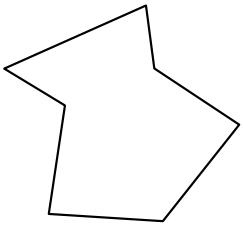

3) 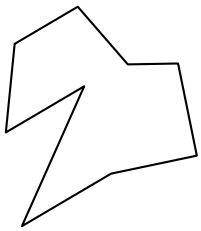

4) 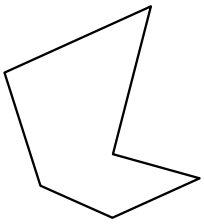

5) 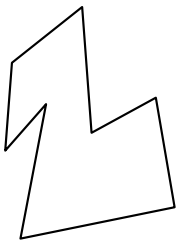

6) 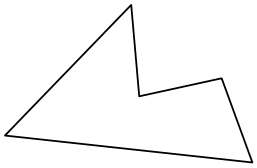

7) 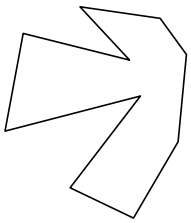

8) 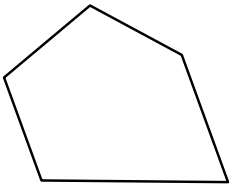

9) 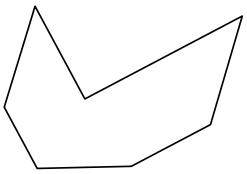

10) 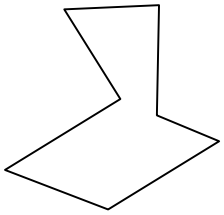

11) 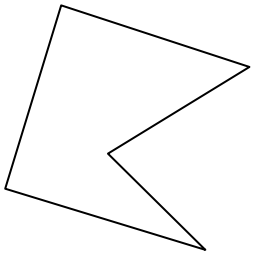

12) 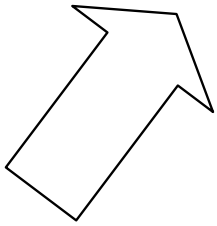

13) 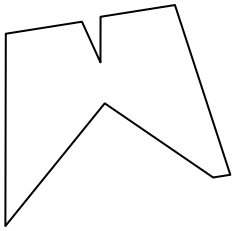

14) 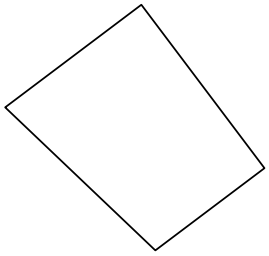

15) 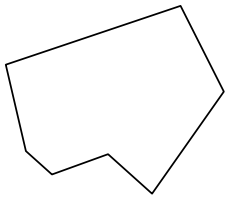

16) 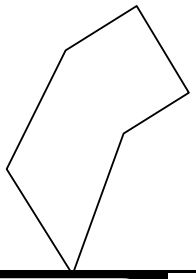

17) 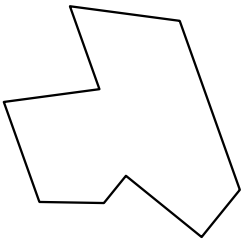

18) 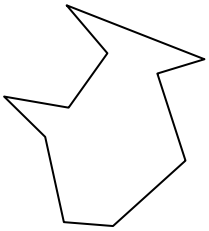

Answers

1. pentagon
2. heptagon
3. nonagon
4. hexagon
5. octagon
6. pentagon
7. decagon
8. pentagon
9. heptagon
10. heptagon
11. pentagon
12. heptagon
13. nonagon
14. quadrilateral
15. heptagon
16. hexagon
17. nonagon
18. decagon
19. nonagon
20. hexagon
21. octagon

1-10	93	87	80	73	67	60	53	47	40	33
11-15	27	20	13	7	0					