Identifying Irregular Shapes

Name:

Identify the type of shape shown.

1)

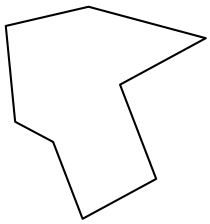

2)

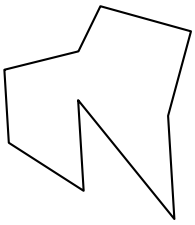

3)

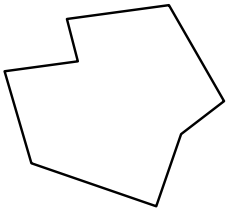

4)

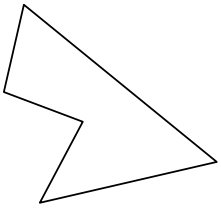

5)

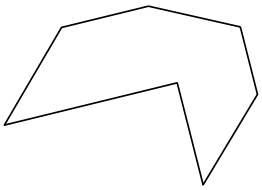

6)

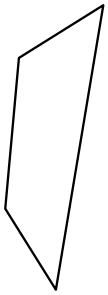

7)

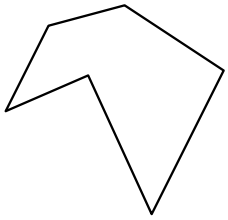

8)

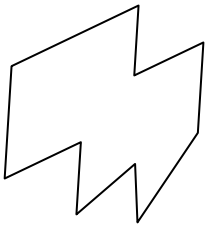

9)

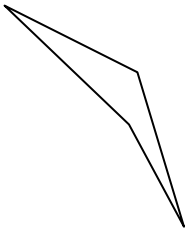

10)

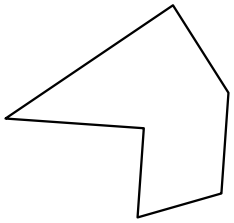

11)

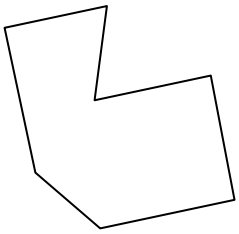

12)

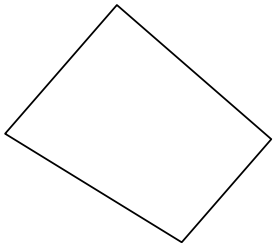

13)

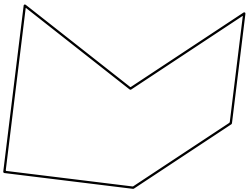

14)

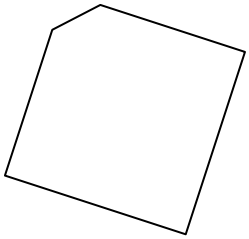

15)

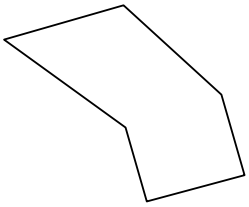

16)

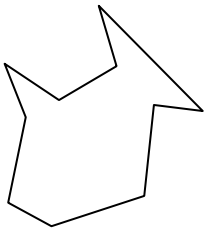

17)

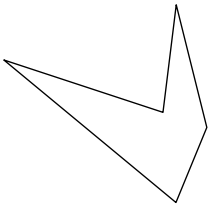

18)

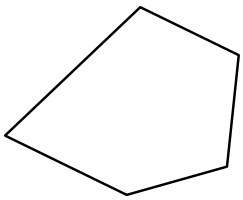

Answers

1. _____
2. _____
3. _____
4. _____
5. _____
6. _____
7. _____
8. _____
9. _____
10. _____
11. _____
12. _____
13. _____
14. _____
15. _____
16. _____
17. _____
18. _____
19. _____
20. _____
21.

1-10	93	87	80	73	67	60	53	47	40	33
11-15	27	20	13	7	0					

Identifying Irregular Shapes

Name: **Answer Key**

Identify the type of shape shown.

1)

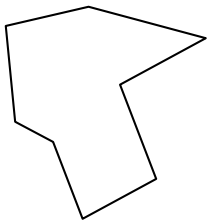

2)

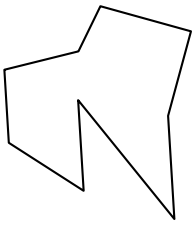

3)

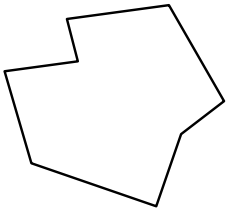

4)

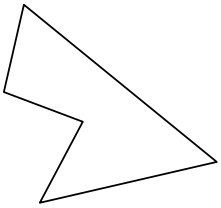

5)

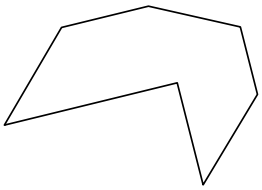

6)

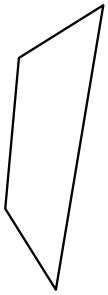

7)

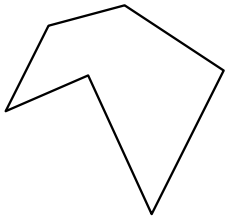

8)

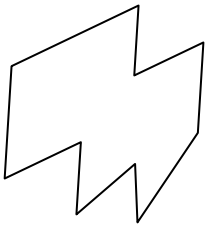

9)

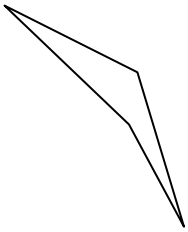

10)

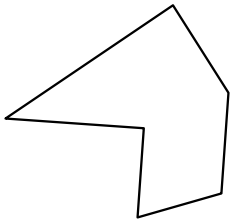

11)

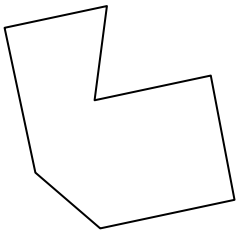

12)

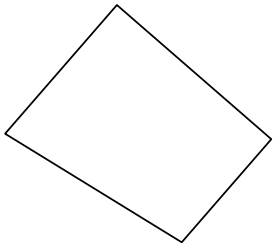

13)

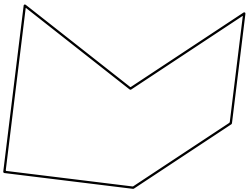

14)

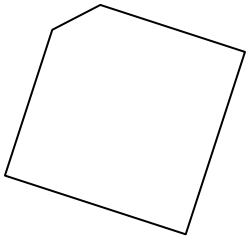

15)

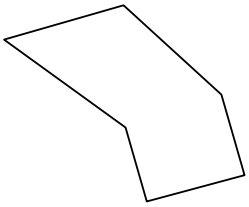

16)

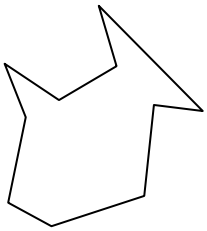

17)

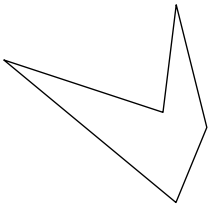

18)

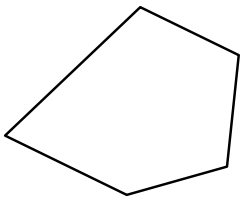

Answers

1. octagon
2. nonagon
3. octagon
4. pentagon
5. heptagon
6. quadrilateral
7. hexagon
8. decagon
9. quadrilateral
10. hexagon
11. heptagon
12. quadrilateral
13. hexagon
14. pentagon
15. hexagon
16. decagon
17. pentagon
18. pentagon
19. quadrilateral
20. decagon
21. pentagon

1-10	93	87	80	73	67	60	53	47	40	33
11-15	27	20	13	7	0					