Determining Tally Mark Value

Name:

Determine the value of each set of tally marks.

1) 卌 卌 卌 ||||

2) 卌 卌 卌 卌 卌 卌 |

3) 卌 卌 卌 卌 卌 卌 ||||

4) 卌 卌 卌 卌 卌 卌 卌 |

5) 卌 卌 卌 |

6) 卌 卌 卌 卌 卌 卌 卌 卌 |

7) 卌 卌 卌 卌

8) 卌 卌 |||

9) 卌 ||

10) 卌 卌 卌 卌 卌 卌 卌 |||

11) 卌 卌 卌 卌 卌 卌 卌 卌 卌 卌

12) 卌 卌 卌 卌 卌 卌 卌 卌 ||||

13) 卌 卌 卌

14) 卌 卌 卌 ||

15) 卌 卌 卌 卌 卌 卌 卌 卌 卌 |||

16) 卌 卌 卌 卌 卌 |||

17) 卌 卌 卌 卌 卌 ||

18) 卌 卌 卌 卌 卌 卌 卌 卌 ||

Answers

1. _____
2. _____
3. _____
4. _____
5. _____
6. _____
7. _____
8. _____
9. _____
10. _____
11. _____
12. _____
13. _____
14. _____
15. _____
16. _____
17. _____
18. _____

1-10	94	89	83	78	72	67	61	56	50	44
11-18	39	33	28	22	17	11	6	0		

Determining Tally Mark Value

Name: **Answer Key**

Determine the value of each set of tally marks.

1) 卌 卌 卌 ||||

2) 卌 卌 卌 卌 卌 卌 |

3) 卌 卌 卌 卌 卌 卌 ||||

4) 卌 卌 卌 卌 卌 卌 卌 |

5) 卌 卌 卌 |

6) 卌 卌 卌 卌 卌 卌 卌 卌 |

7) 卌 卌 卌 卌

8) 卌 卌 |||

9) 卌 ||

10) 卌 卌 卌 卌 卌 卌 卌 |||

11) 卌 卌 卌 卌 卌 卌 卌 卌 卌 卌

12) 卌 卌 卌 卌 卌 卌 卌 卌 ||||

13) 卌 卌 卌

14) 卌 卌 卌 ||

15) 卌 卌 卌 卌 卌 卌 卌 卌 卌 |||

16) 卌 卌 卌 卌 卌 |||

17) 卌 卌 卌 卌 卌 ||

18) 卌 卌 卌 卌 卌 卌 卌 卌 ||

Answers

1. **19**
2. **31**
3. **34**
4. **36**
5. **16**
6. **41**
7. **20**
8. **13**
9. **7**
10. **38**
11. **50**
12. **44**
13. **15**
14. **17**
15. **48**
16. **28**
17. **27**
18. **42**

1-10	94	89	83	78	72	67	61	56	50	44
11-18	39	33	28	22	17	11	6	0		