Creating Clocks Name:

Draw the hour and minute hand on the clock so it represents the time shown.

1) 9:45

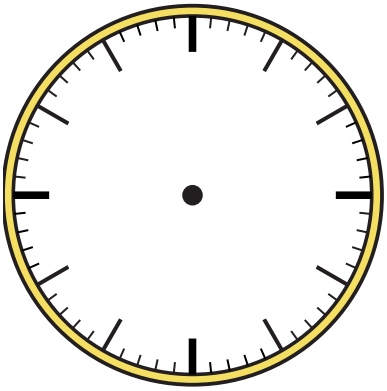

2) 6:45

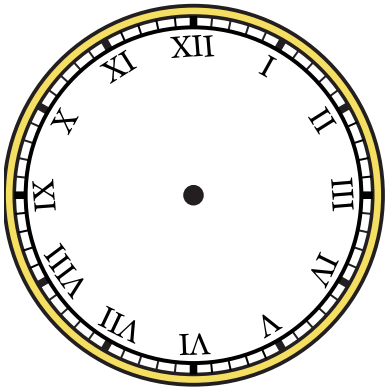

3) 5:00

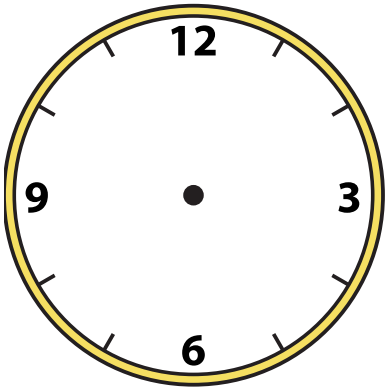

4) 4:45

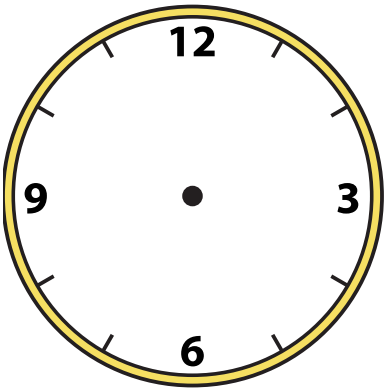

5) 8:30

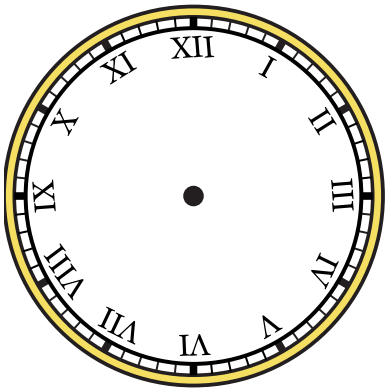

6)

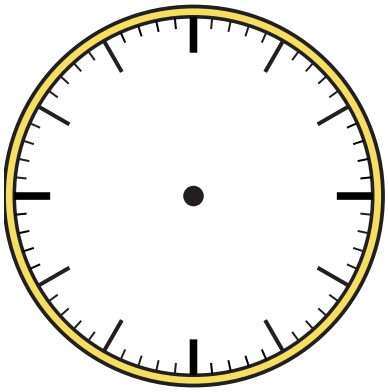

12:30

7)

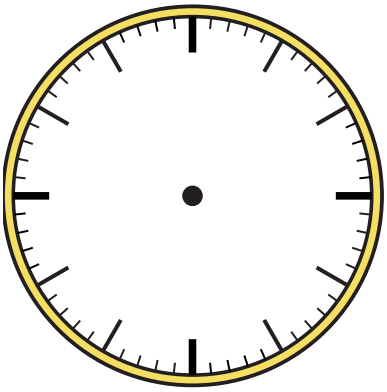

12:15

8) 5:15

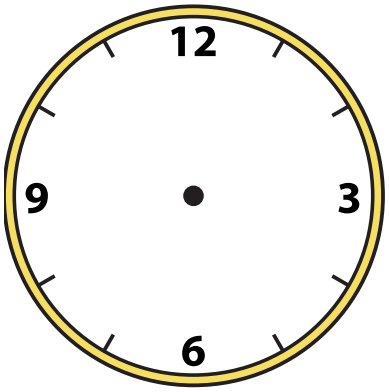

9) 1:00

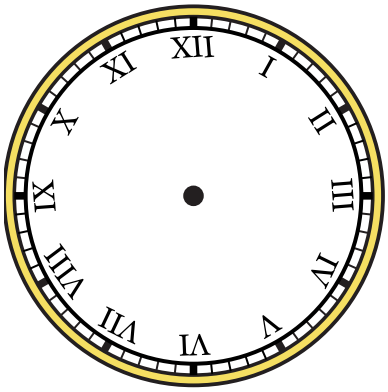

Creating Clocks Name: **Answer Key**

Draw the hour and minute hand on the clock so it represents the time shown.

1) 9:45

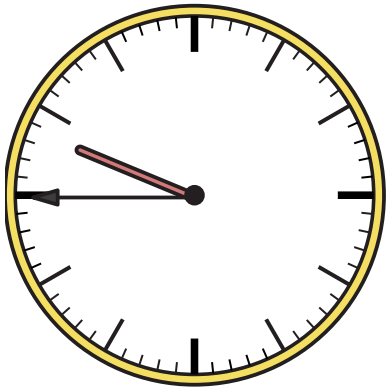

2) 6:45

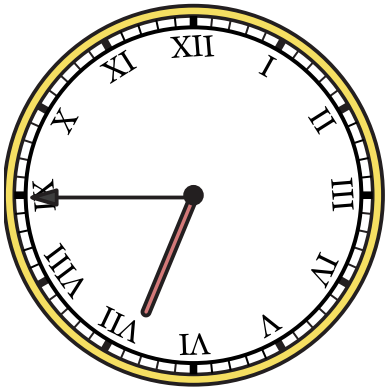

3) 5:00

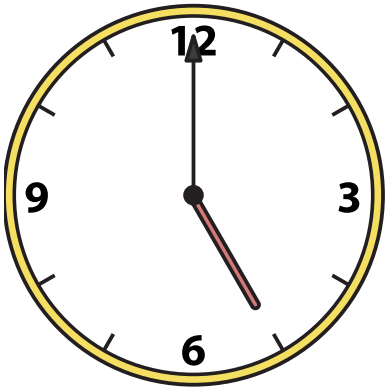

4) 4:45

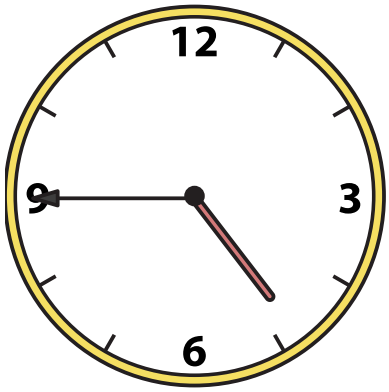

5) 8:30

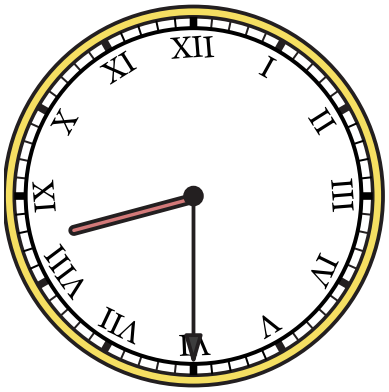

6)

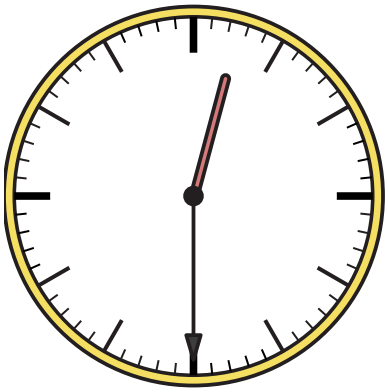

12:30

7)

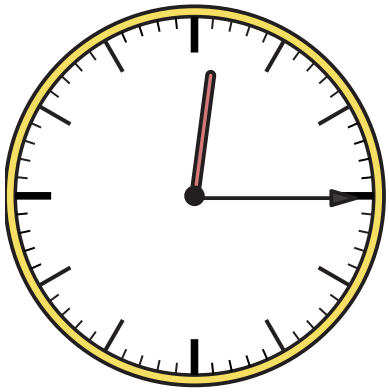

12:15

8) 5:15

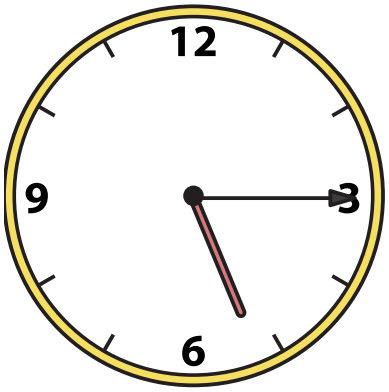

9) 1:00

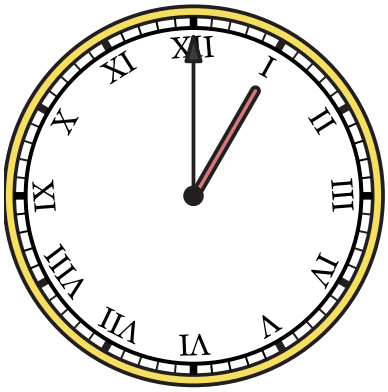