Creating Clocks Name:

Draw the hour and minute hand on the clock so it represents the time shown.

1)

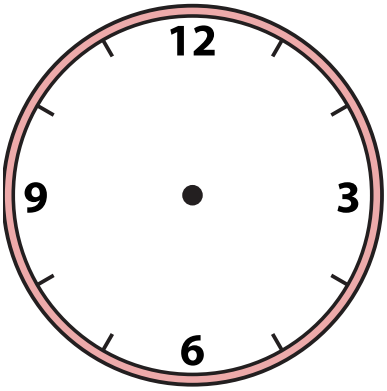

10:02

2)

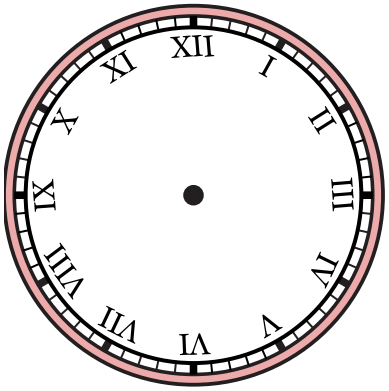

11:19

3) 9:17

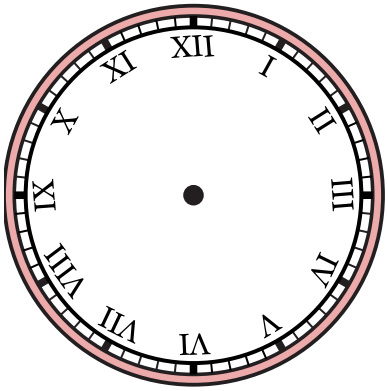

4) 3:40

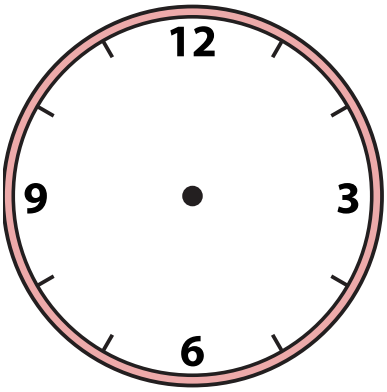

5) 1:47

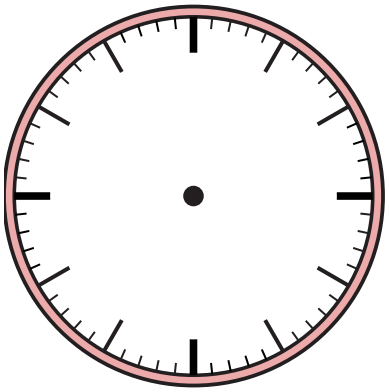

6)

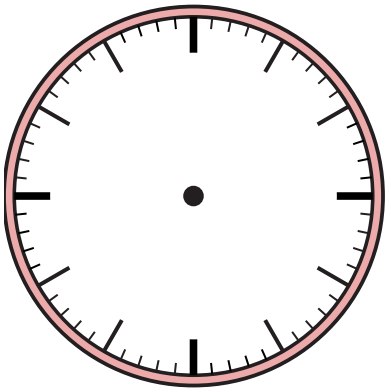

12:59

7) 8:50

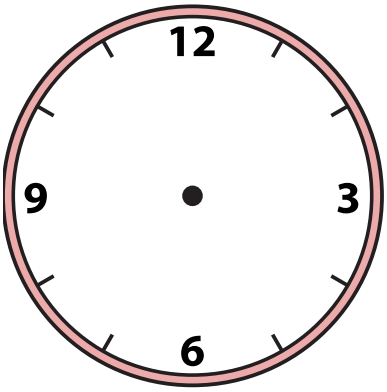

8) 3:45

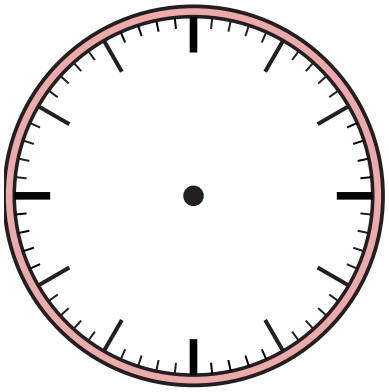

9) 3:25

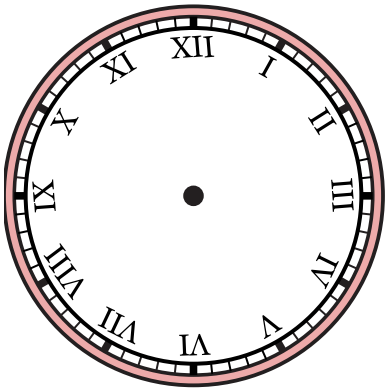

Creating Clocks Name: **Answer Key**

Draw the hour and minute hand on the clock so it represents the time shown.

1)

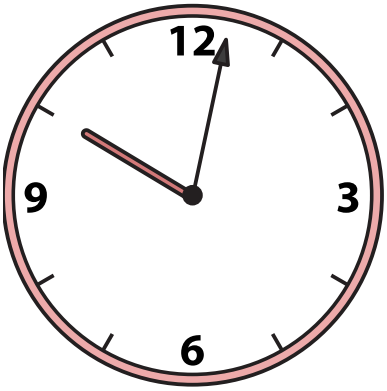

10:02

2)

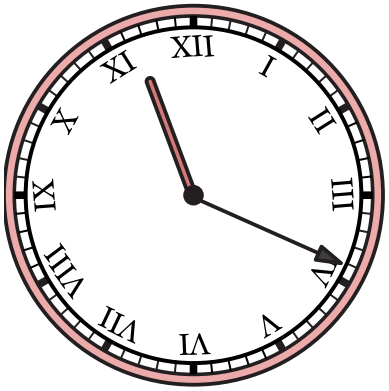

11:19

3) 9:17

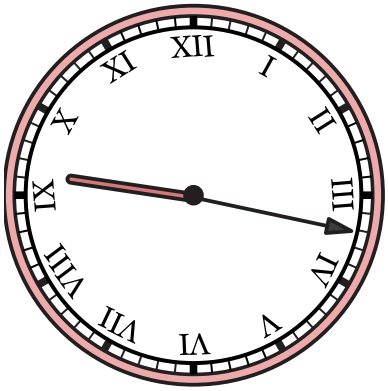

4) 3:40

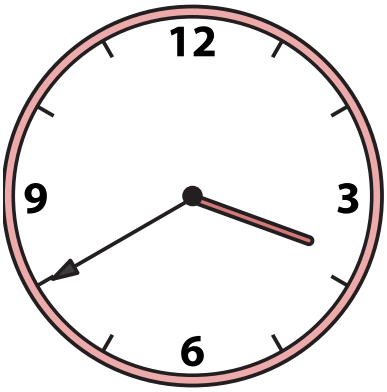

5) 1:47

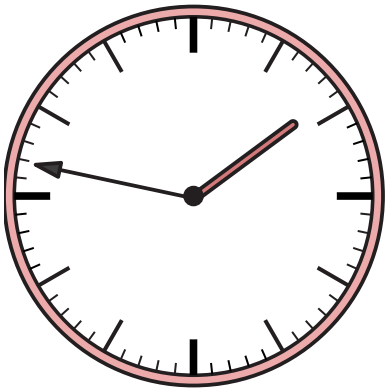

6)

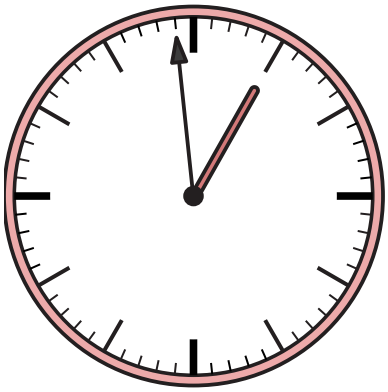

12:59

7) 8:50

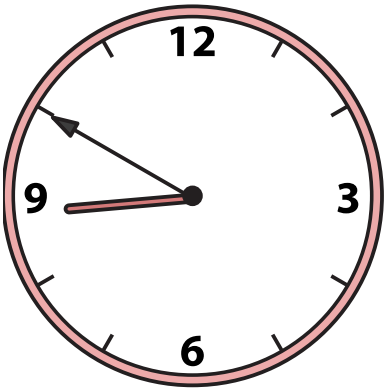

8) 3:45

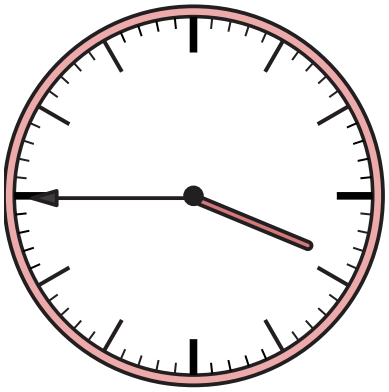

9) 3:25

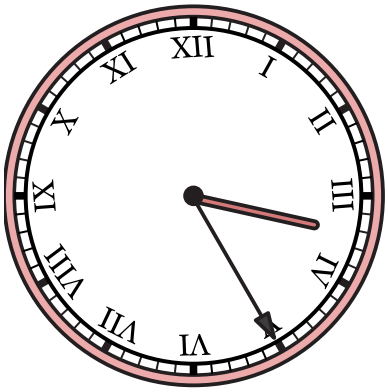