Draw the hour and minute hand on the clock so it represents the time shown.

1)

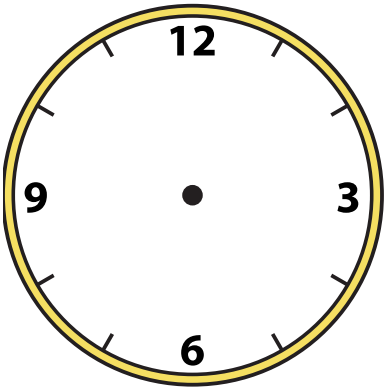

12:20

2) 6:40

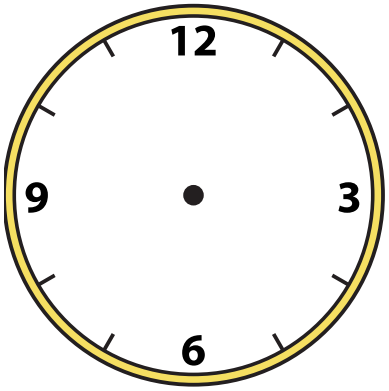

3) 7:15

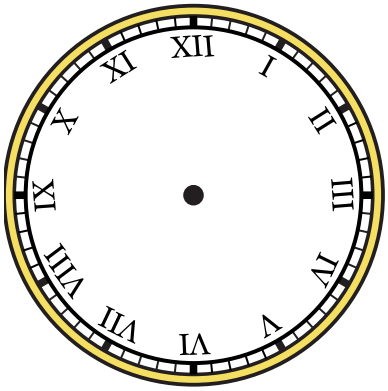

4) 8:50

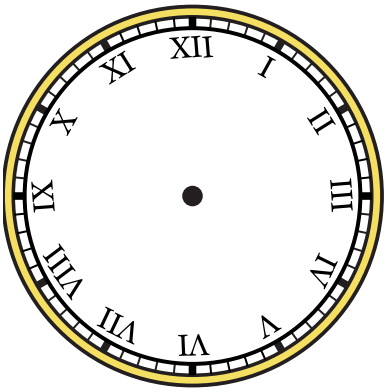

5) 2:05

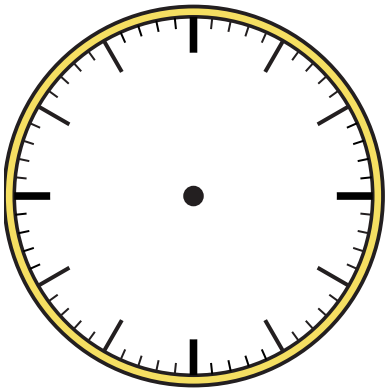

6) 2:00

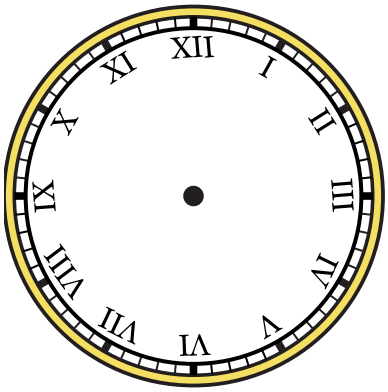

7)

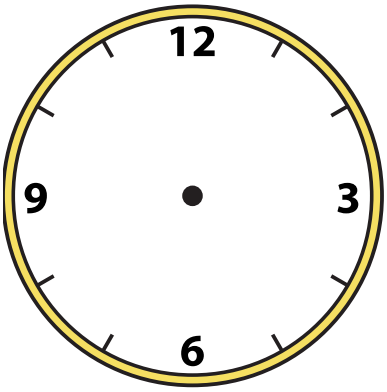

12:25

8) 2:35

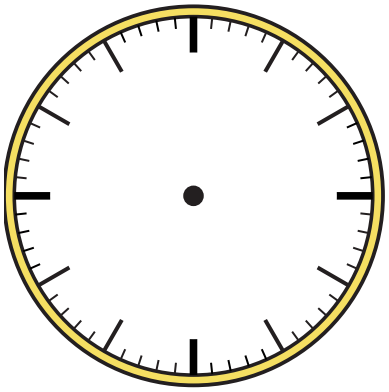

9) 9:30

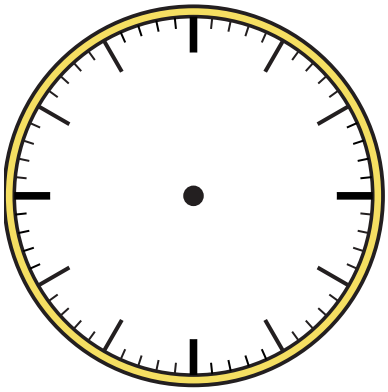

1-9	89	78	67	56	44	33	22	11	0

Draw the hour and minute hand on the clock so it represents the time shown.

1)

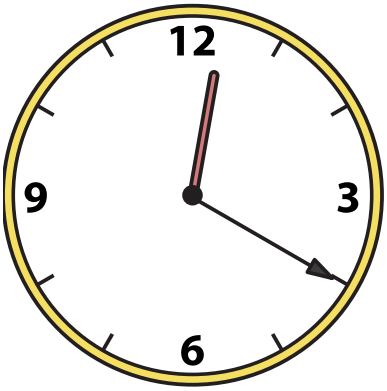

12:20

2) 6:40

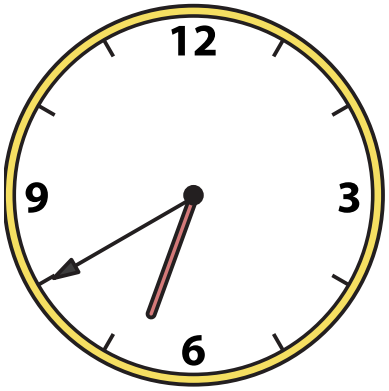

3) 7:15

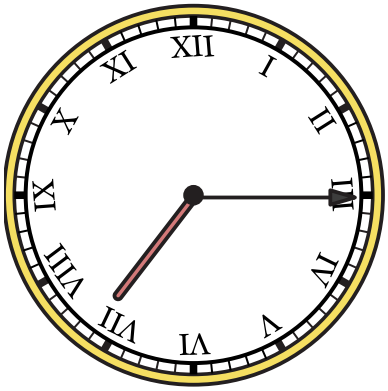

4) 8:50

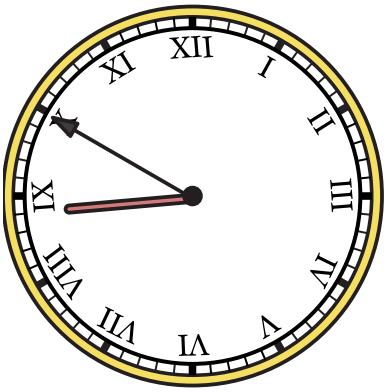

5) 2:05

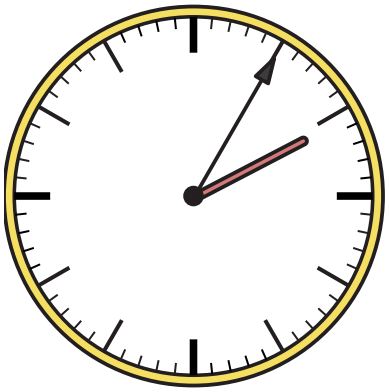

6) 2:00

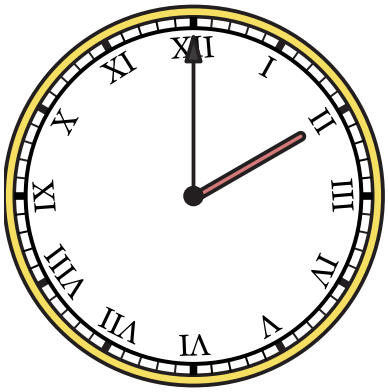

7)

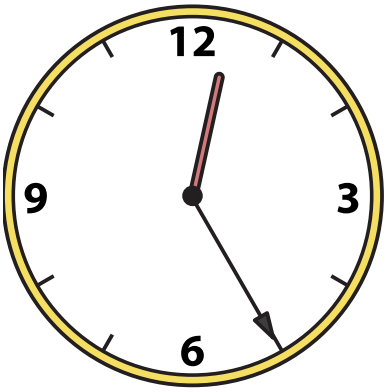

12:25

8) 2:35

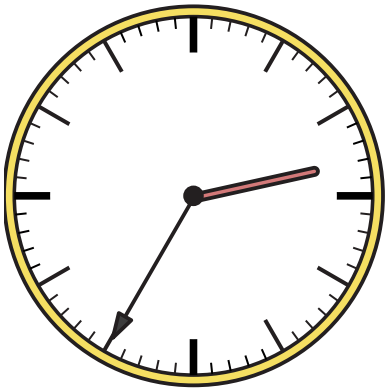

9) 9:30

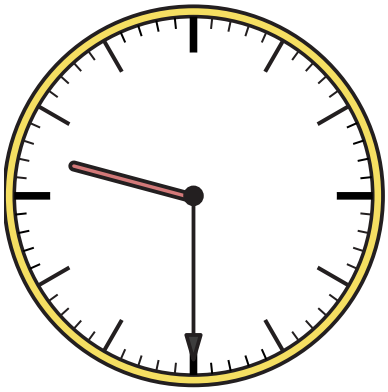

1-9	89	78	67	56	44	33	22	11	0