Creating Clocks Name:

Draw the hour and minute hand on the clock so it represents the time shown.

1)

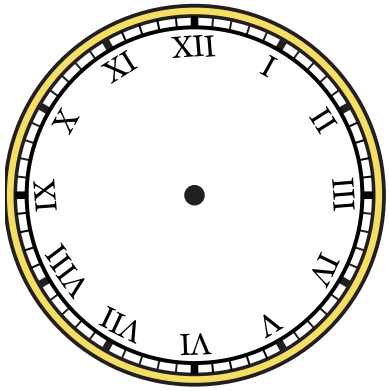

12:10

2) 9:35

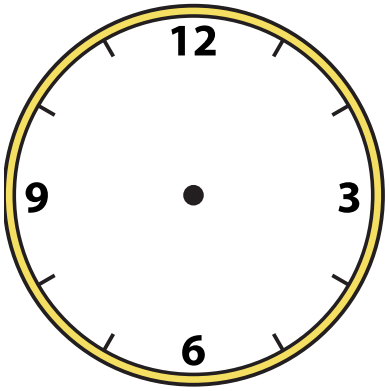

3) 8:50

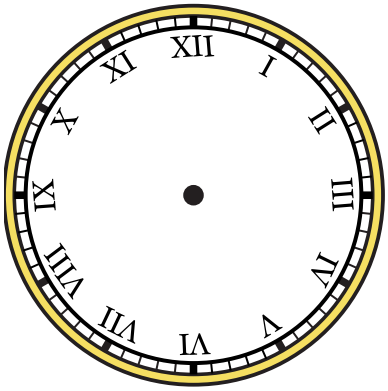

4) 2:50

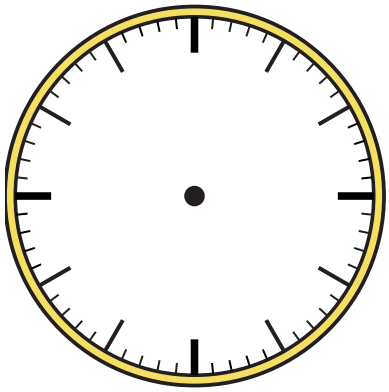

5)

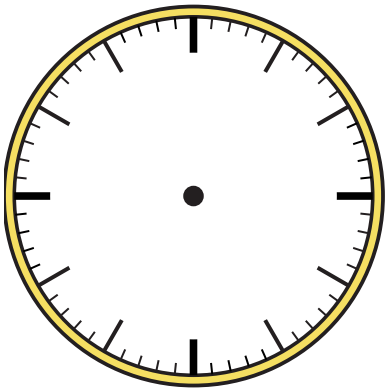

10:55

6) 4:40

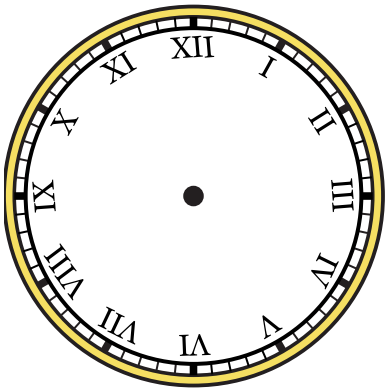

7) 5:50

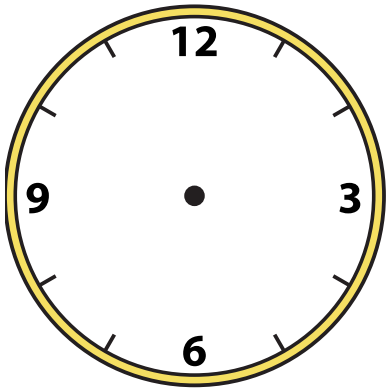

8)

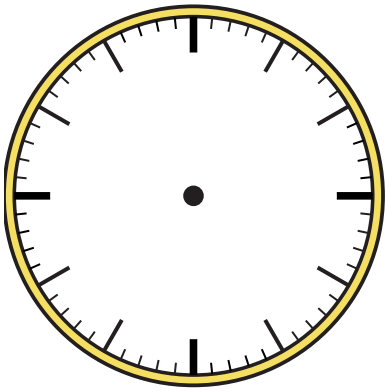

11:35

9) 9:45

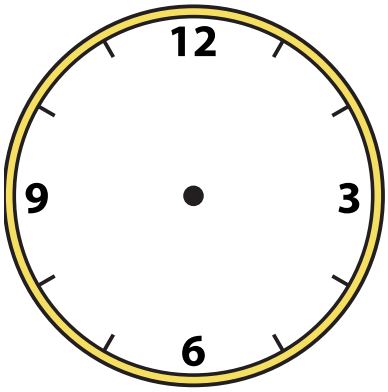

Creating Clocks Name: **Answer Key**

Draw the hour and minute hand on the clock so it represents the time shown.

1)

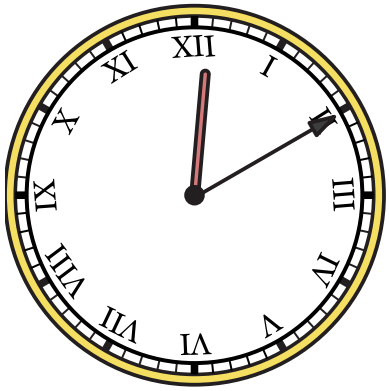

12:10

2) 9:35

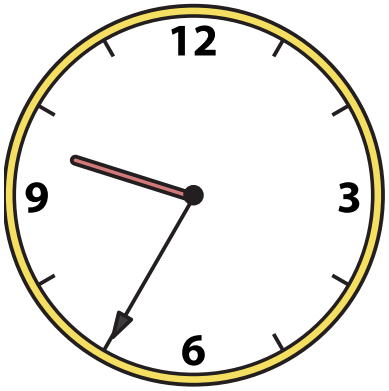

3) 8:50

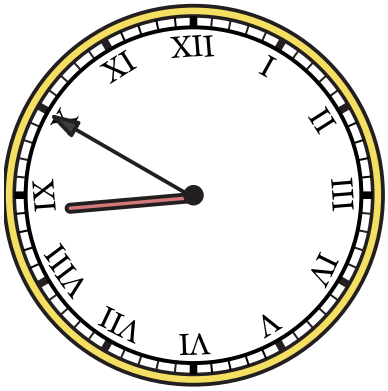

4) 2:50

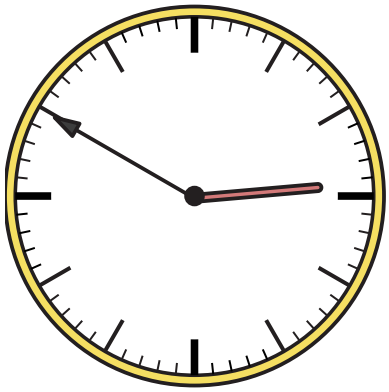

5)

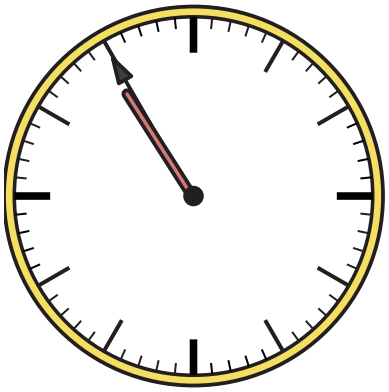

10:55

6) 4:40

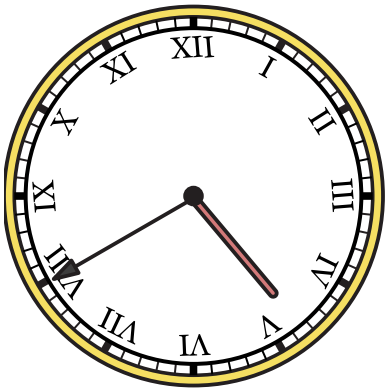

7) 5:50

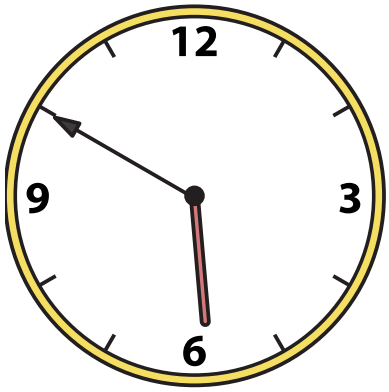

8)

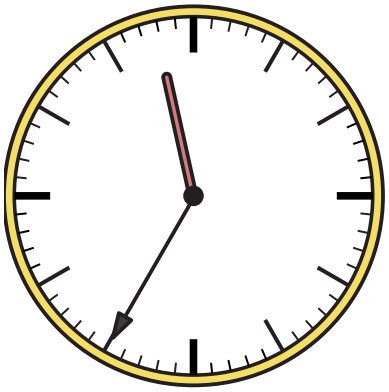

11:35

9) 9:45

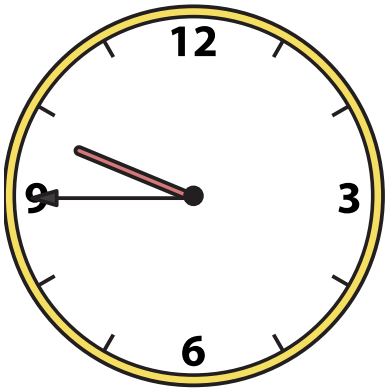

1-9	89	78	67	56	44	33	22	11	0