Finding Elapsed Time with a Numberline

Name:

Solve each problem.

1)

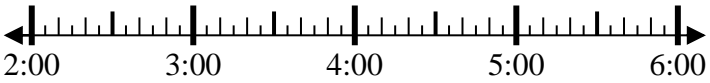

Start: 2:00

Elapsed: _____

End: 3:45

2)

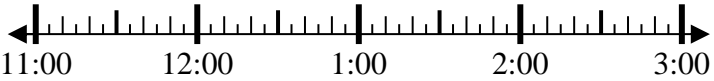

Start: 11:35

Elapsed: _____

End: 2:20

3)

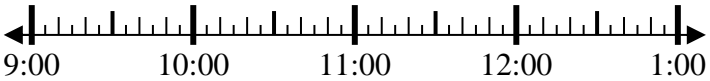

Start: 9:00

Elapsed: _____

End: 10:10

4)

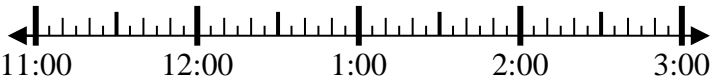

Start: 11:45

Elapsed: _____

End: 1:05

5)

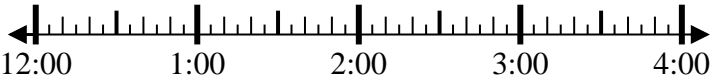

Start: 12:20

Elapsed: _____

End: 1:35

6)

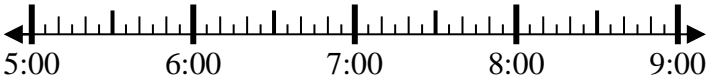

Start: 5:25

Elapsed: _____

End: 6:35

7)

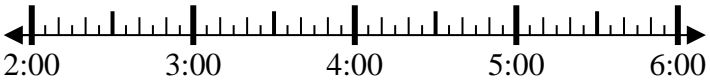

Start: 2:35

Elapsed: _____

End: 4:20

8)

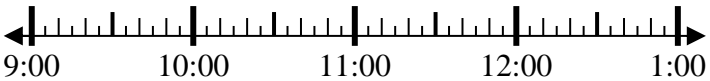

Start: 9:35

Elapsed: _____

End: 12:20

Answers

1. _____
2. _____
3. _____
4. _____
5. _____
6. _____
7. _____
8. _____

1-8	88	75	63	50	38	25	13	0

Finding Elapsed Time with a Numberline

Name: **Answer Key**

Solve each problem.

1)

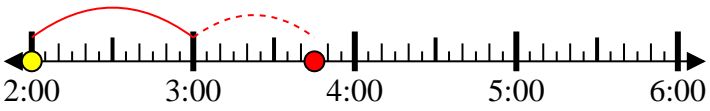

Start: 2:00
Elapsed: 1 hr & 45 mins
End: 3:45

2)

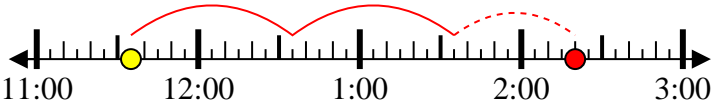

Start: 11:35
Elapsed: 2 hrs & 45 mins
End: 2:20

3)

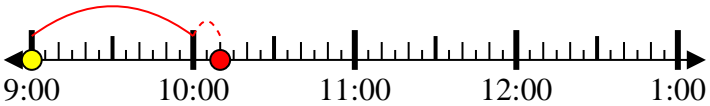

Start: 9:00
Elapsed: 1 hr & 10 mins
End: 10:10

4)

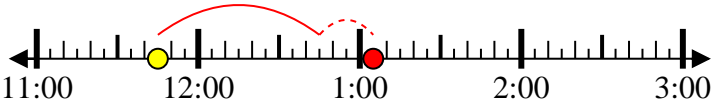

Start: 11:45
Elapsed: 1 hr & 20 mins
End: 1:05

5)

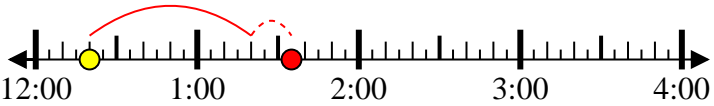

Start: 12:20
Elapsed: 1 hr & 15 mins
End: 1:35

6)

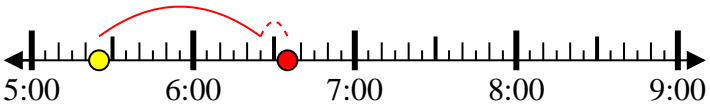

Start: 5:25
Elapsed: 1 hr & 10 mins
End: 6:35

7)

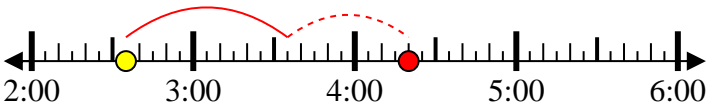

Start: 2:35
Elapsed: 1 hr & 45 mins
End: 4:20

8)

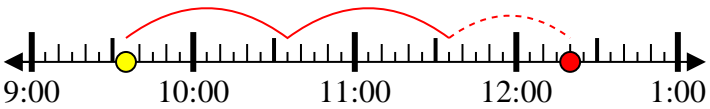

Start: 9:35
Elapsed: 2 hrs & 45 mins
End: 12:20

Answers

1. **1 hr & 45 mins**
2. **2 hrs & 45 mins**
3. **1 hr & 10 mins**
4. **1 hr & 20 mins**
5. **1 hr & 15 mins**
6. **1 hr & 10 mins**
7. **1 hr & 45 mins**
8. **2 hrs & 45 mins**

1-8	88	75	63	50	38	25	13	0