# Writing Inequalities from a Number Line

Name:

**Write an inequality to express the number line.**

**Ex)**

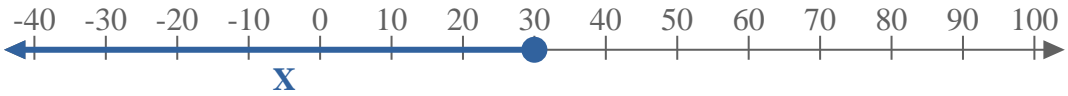


**1)**

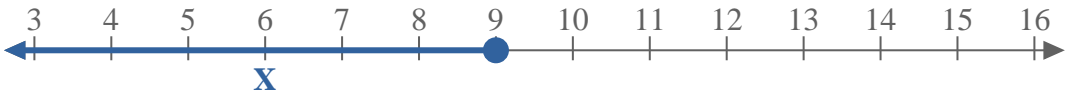


**2)**

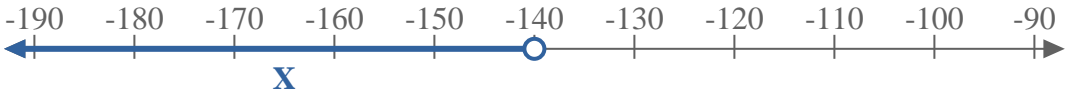


**3)**

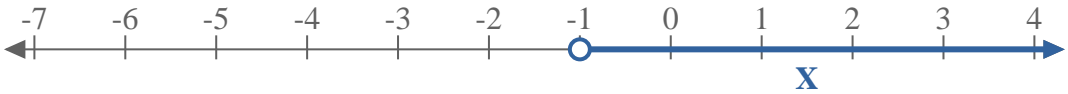


**4)**

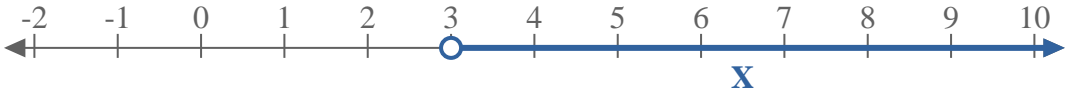


**5)**

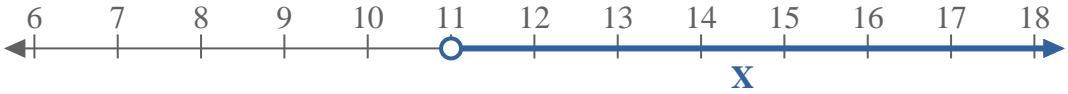


**6)**

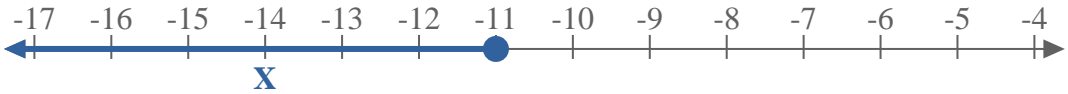


**7)**

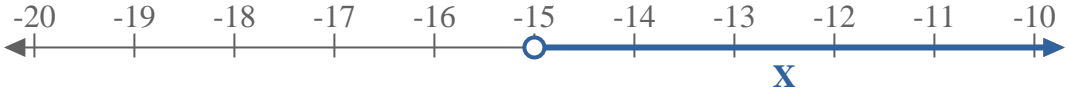


**8)**

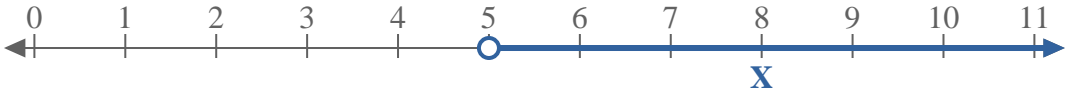


**9)**

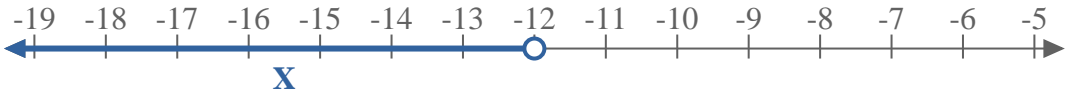


**10)**

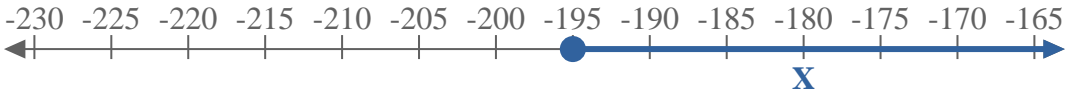


**11)**

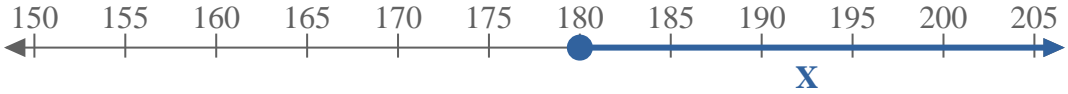


**12)**

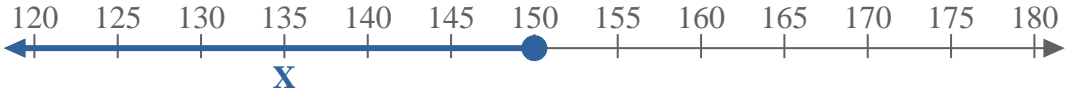


**13)**

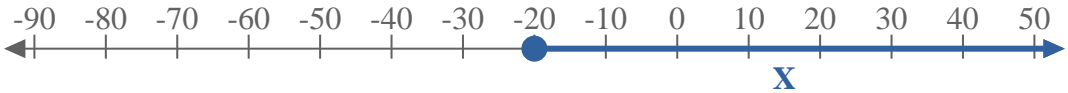


## Answers

Ex. $X \leq 30$

1. _____
2. _____
3. _____
4. _____
5. _____
6. _____
7. _____
8. _____
9. _____
10. _____
11. _____
12. _____
13. _____



| | | | | | | | | | | |
|---|---|---|---|---|---|---|---|---|---|---|
| 1-10 | 92 | 85 | 77 | 69 | 62 | 54 | 46 | 38 | 31 | 23 |
| 11-13 | 15 | 8 | 0 | | | | | | | |

Writing Inequalities from a Number Line

Name: **Answer Key**

**Write an inequality to express the number line.**

**Ex)**

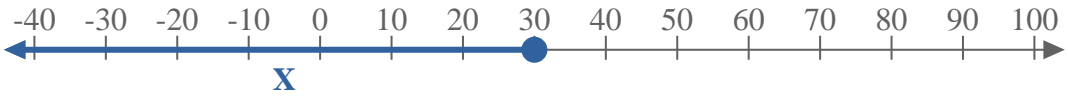


**1)**

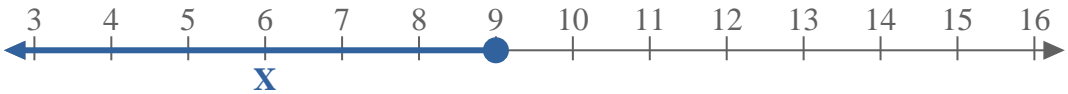


**2)**

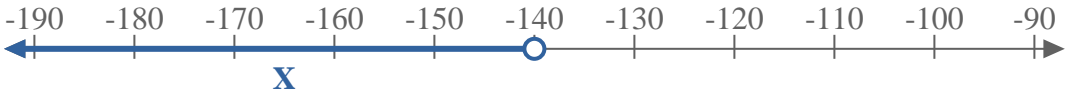


**3)**

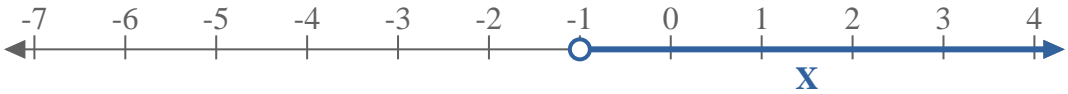


**4)**

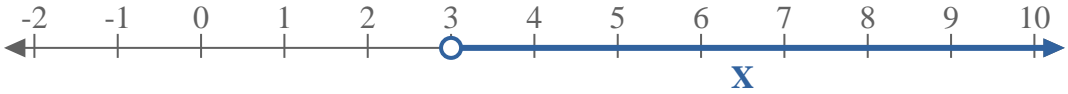


**5)**

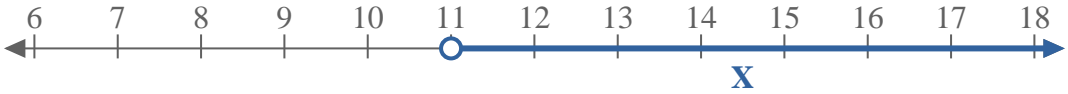


**6)**

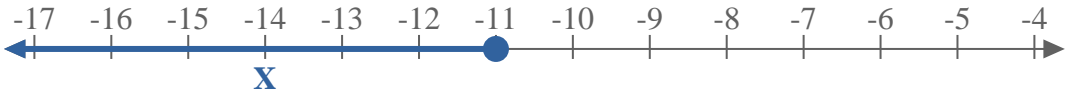


**7)**

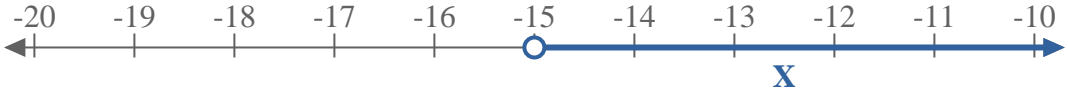


**8)**

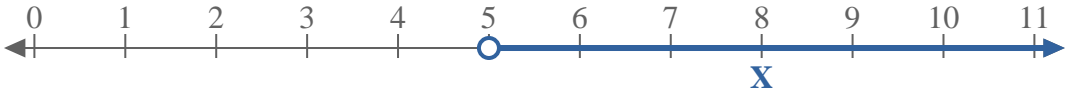


**9)**

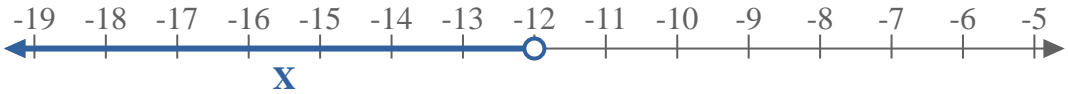


**10)**

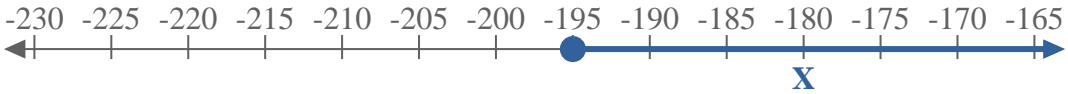


**11)**

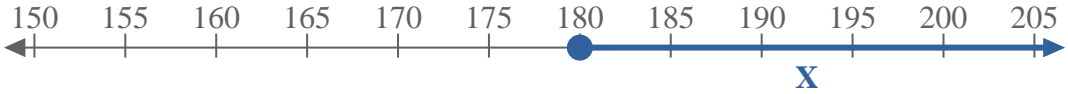


**12)**

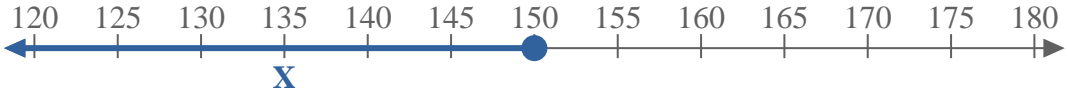


**13)**

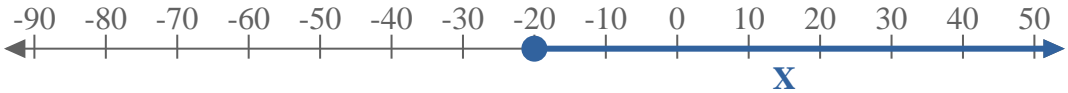


## Answers

| | |
|---|---|
| Ex. | $X \leq 30$ |
| 1. | $X \leq 9$ |
| 2. | $X < -140$ |
| 3. | $X > -1$ |
| 4. | $X > 3$ |
| 5. | $X > 11$ |
| 6. | $X \leq -11$ |
| 7. | $X > -15$ |
| 8. | $X > 5$ |
| 9. | $X < -12$ |
| 10. | $X \geq -195$ |
| 11. | $X \geq 180$ |
| 12. | $X \leq 150$ |
| 13. | $X \geq -20$ |



| | | | | | | | | | | |
|---|---|---|---|---|---|---|---|---|---|---|
| 1-10 | 92 | 85 | 77 | 69 | 62 | 54 | 46 | 38 | 31 | 23 |
| 11-13 | 15 | 8 | 0 | | | | | | | |